Leer la Hora en Relojes Analógicos (A)

Nombre: _____ Fecha: _____

Lea cada hora y escríbala en el espacio debajo del reloj.

1.
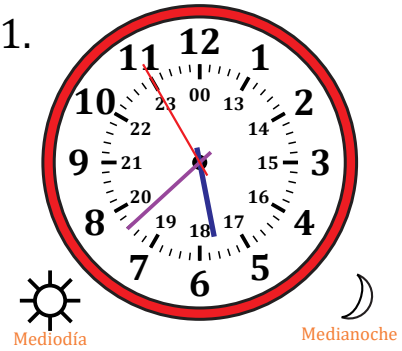

_____

2.
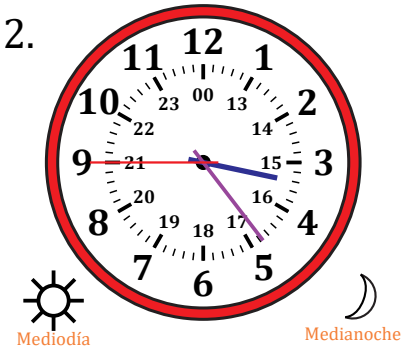

_____

3.
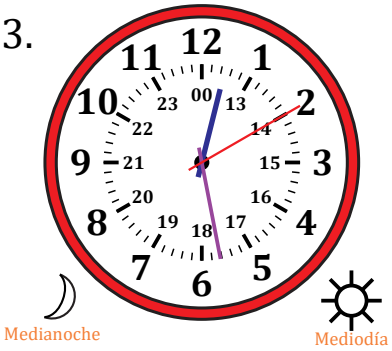

_____

4.
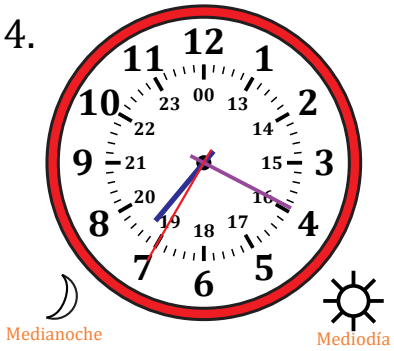

_____

5.
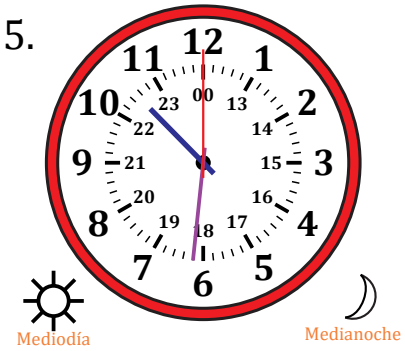

_____

6.
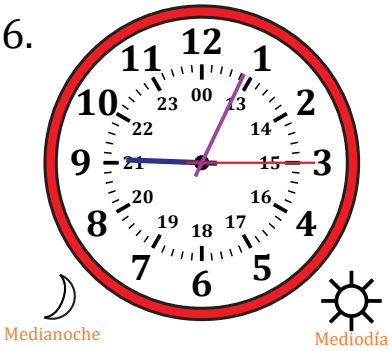

_____

7.
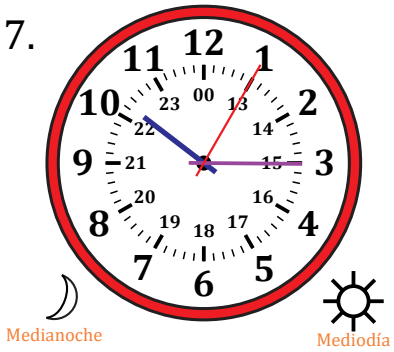

_____

8.
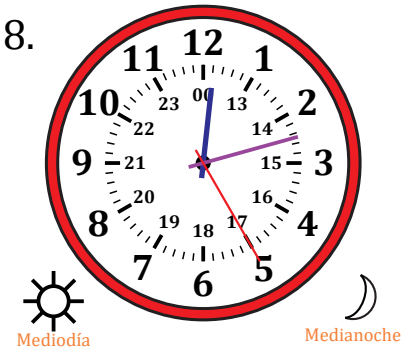

_____

9.
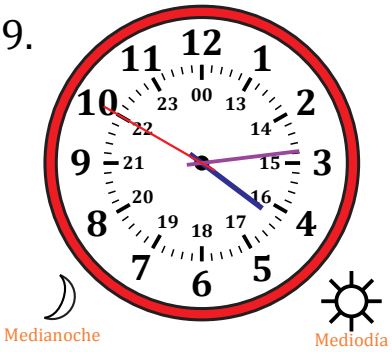

_____

10.
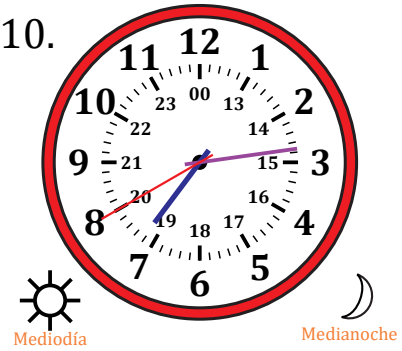

_____

11.
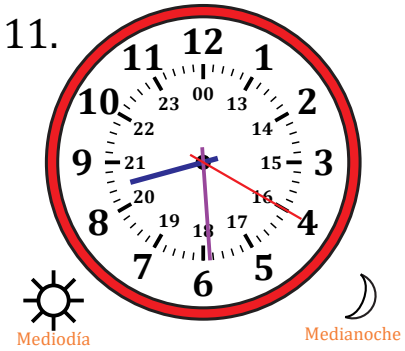

_____

12.
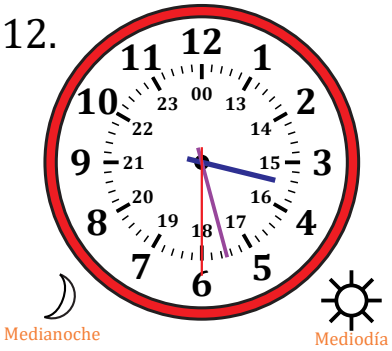

_____

Leer la Hora en Relojes Analógicos (A) Respuestas

Nombre: _____ Fecha: _____

Lea cada hora y escríbala en el espacio debajo del reloj.

1.
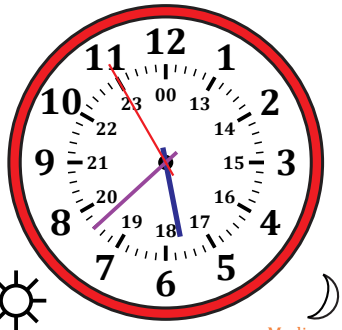

17:37:55

2.
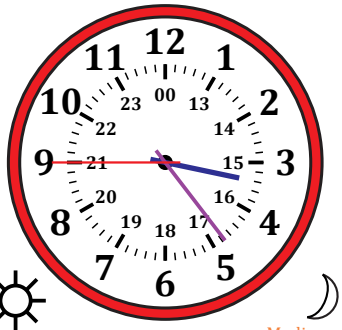

15:23:45

3.
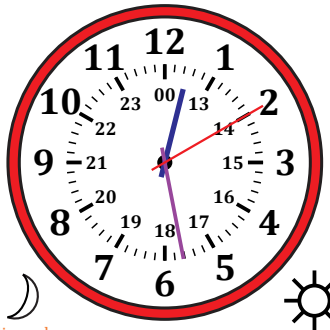

00:28:10

4.
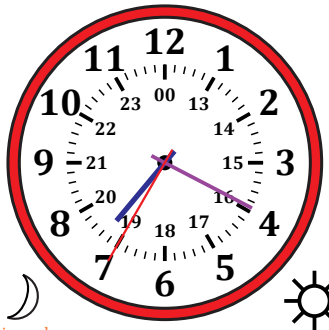

07:19:35

5.
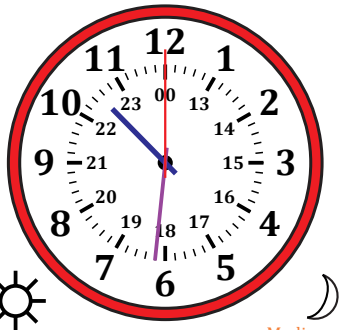

22:31:00

6.
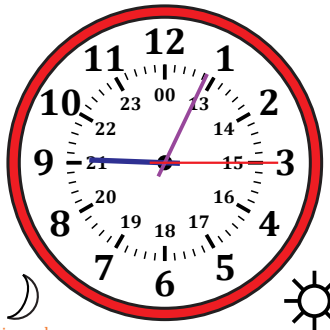

09:04:15

7.
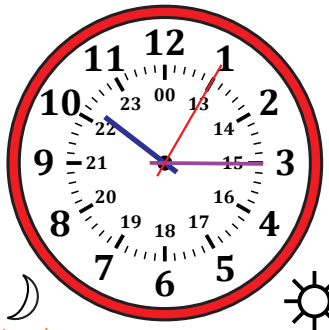

10:15:05

8.
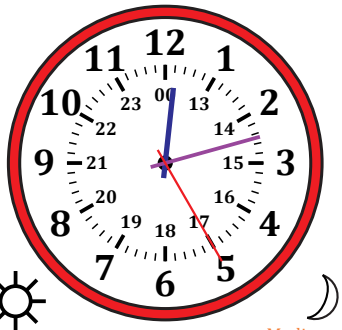

12:12:25

9.
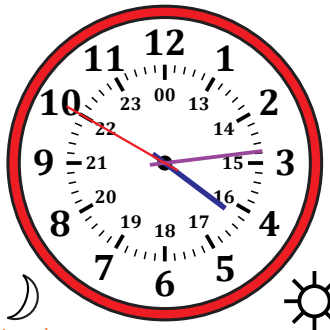

04:13:50

10.
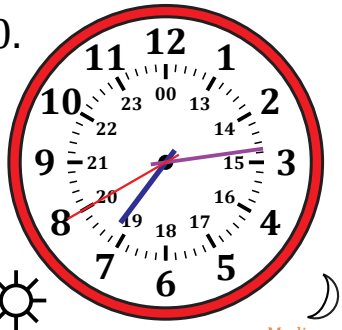

19:13:40

11.
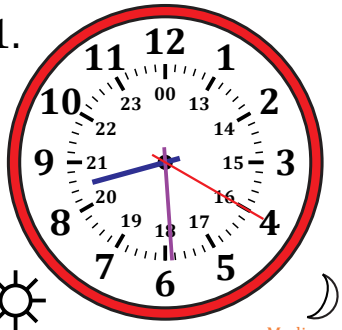

20:29:20

12.
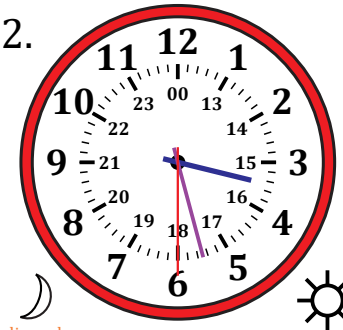

03:27:30

Leer la Hora en Relojes Analógicos (B)

Nombre: _____ Fecha: _____

Lea cada hora y escríbala en el espacio debajo del reloj.

1.
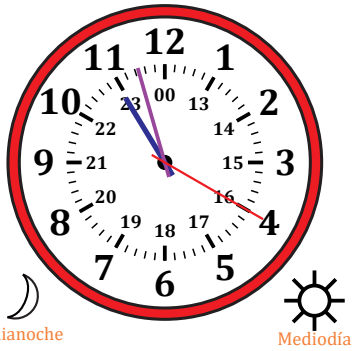

_____

2.
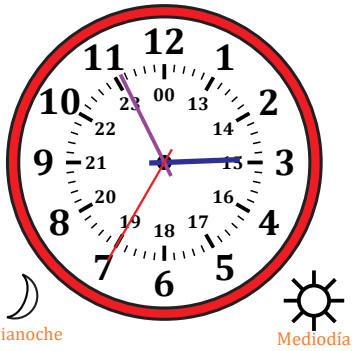

_____

3.
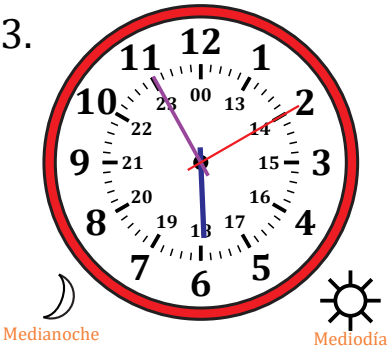

_____

4.
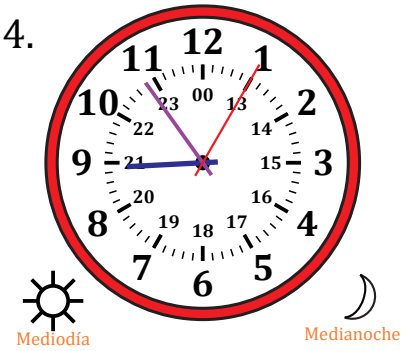

_____

5.
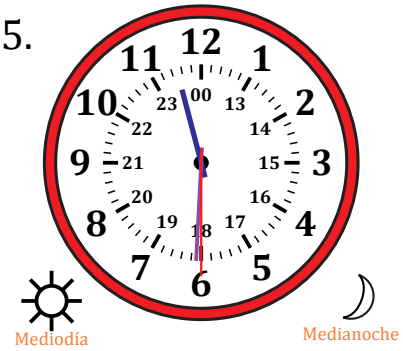

_____

6.
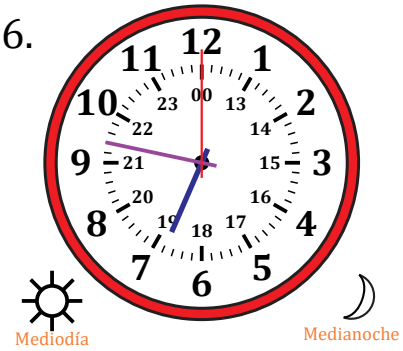

_____

7.
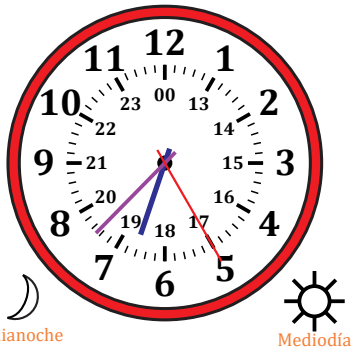

_____

8.
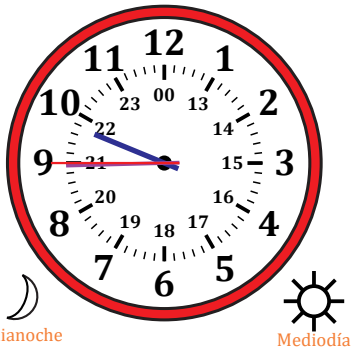

_____

9.
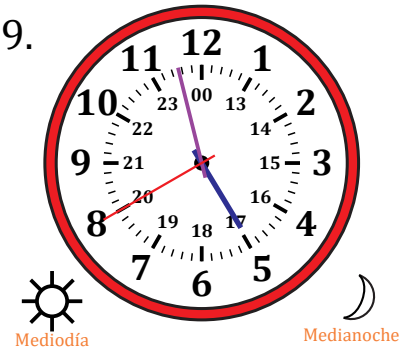

_____

10.
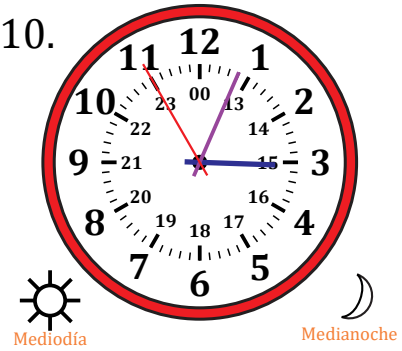

_____

11.
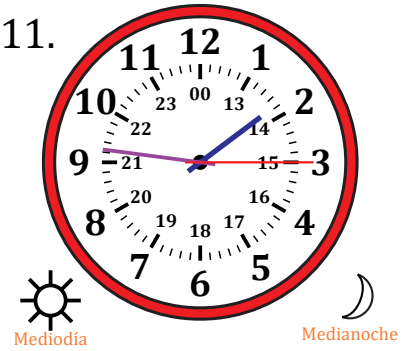

_____

12.
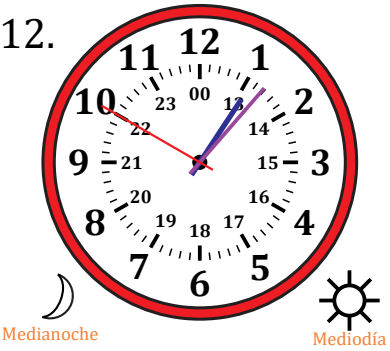

_____

Leer la Hora en Relojes Analógicos (B) Respuestas

Nombre: _____ Fecha: _____

Lea cada hora y escríbala en el espacio debajo del reloj.

1.
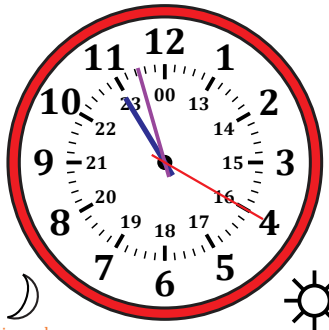

10:57:20

2.
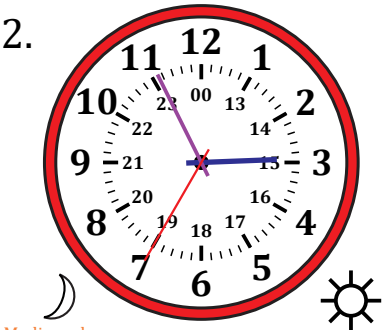

02:55:35

3.
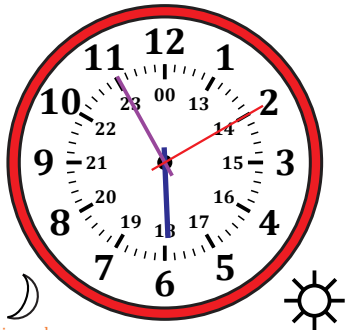

05:55:10

4.
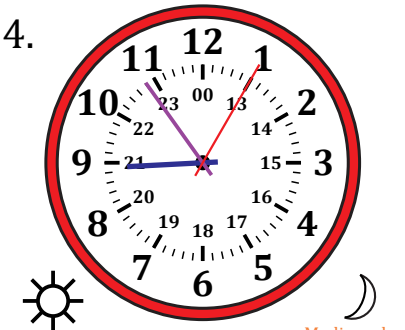

20:54:05

5.
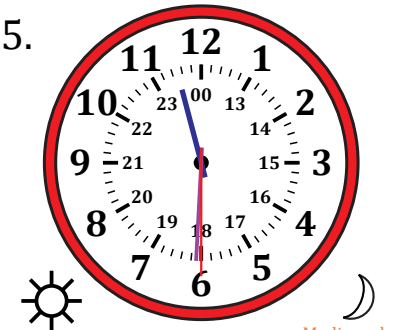

23:30:30

6.
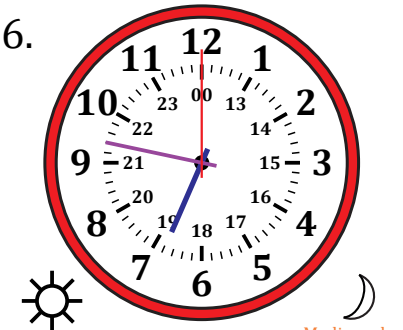

18:47:00

7.
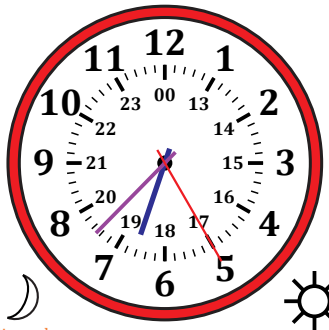

06:37:25

8.
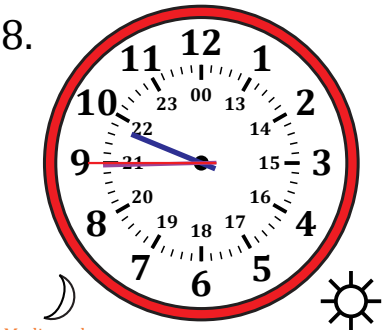

09:44:45

9.
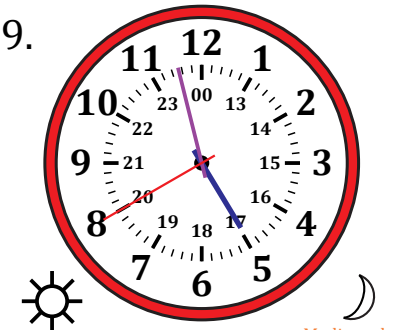

16:57:40

10.
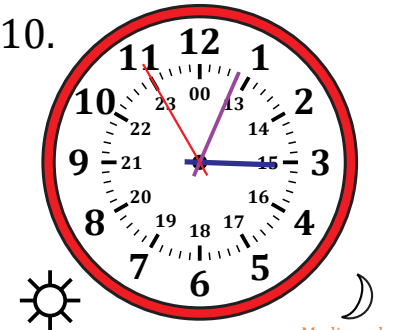

15:03:55

11.
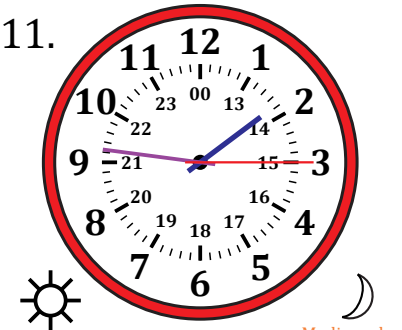

13:46:15

12.
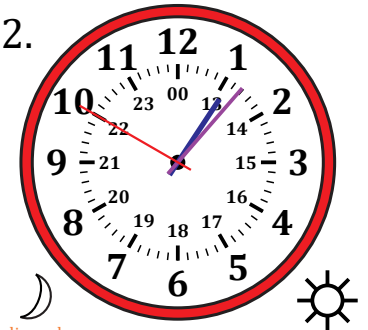

01:06:50

Leer la Hora en Relojes Analógicos (C)

Nombre: _____ Fecha: _____

Lea cada hora y escríbala en el espacio debajo del reloj.

1.
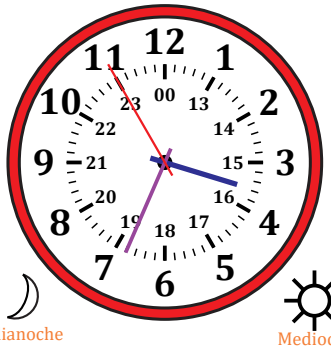

_____

2.
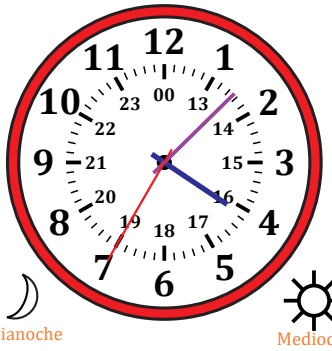

_____

3.
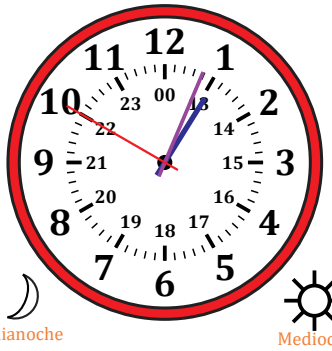

_____

4.
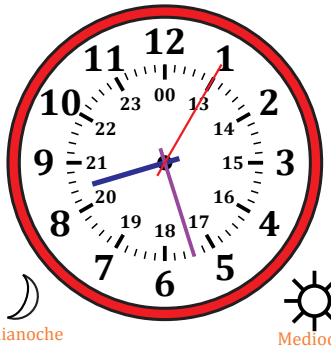

_____

5.
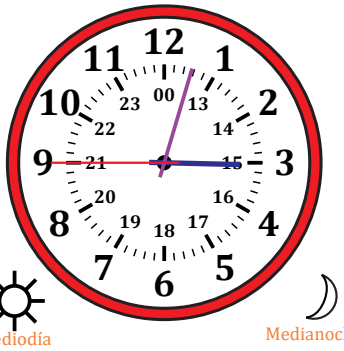

_____

6.
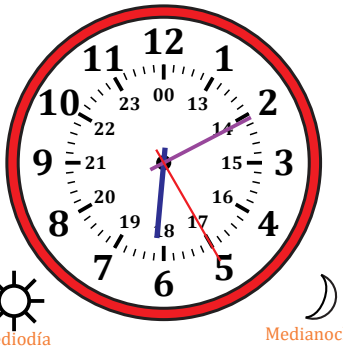

_____

7.
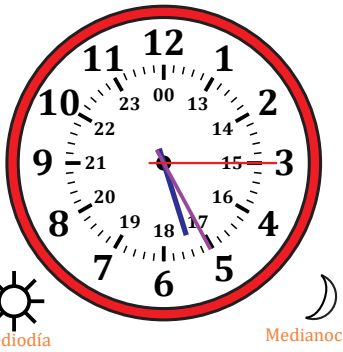

_____

8.
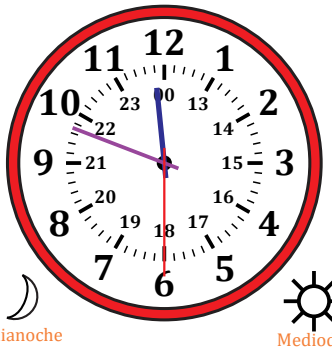

_____

9.
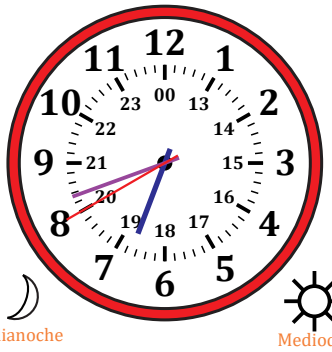

_____

10.
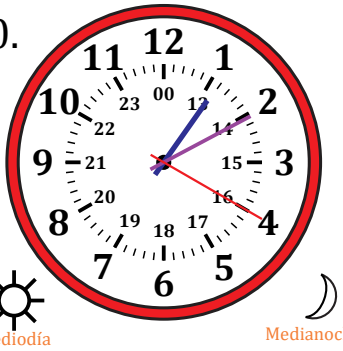

_____

11.
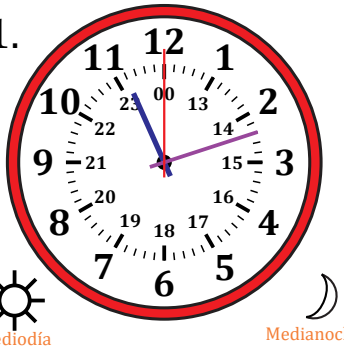

_____

12.
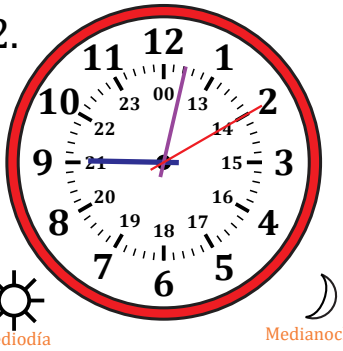

_____

Leer la Hora en Relojes Analógicos (C) Respuestas

Nombre: _____ Fecha: _____

Lea cada hora y escríbala en el espacio debajo del reloj.

1.
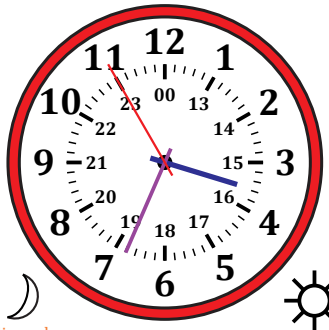

03:33:55

2.
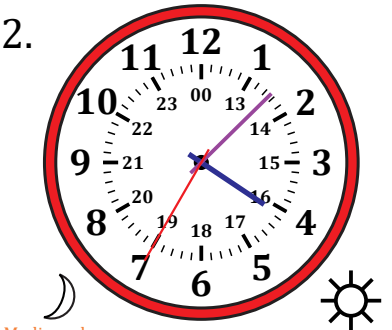

04:07:35

3.
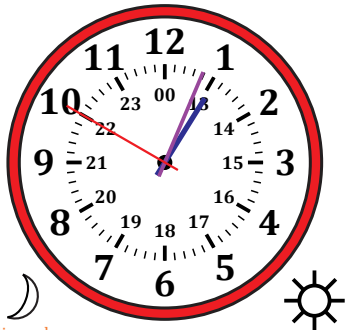

01:03:50

4.
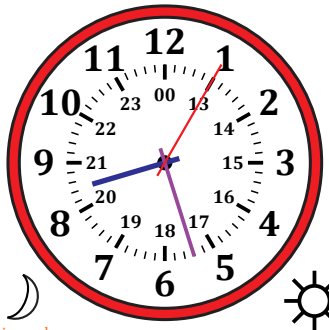

08:27:05

5.
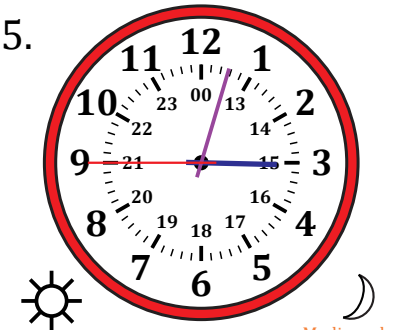

15:02:45

6.
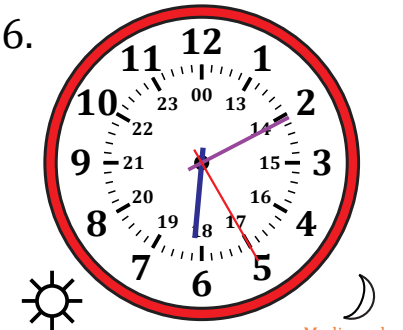

18:10:25

7.
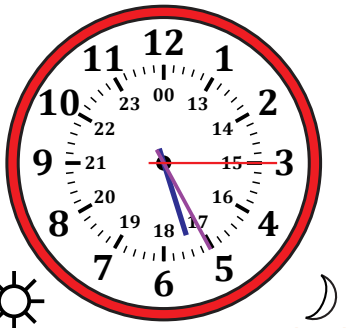

17:25:15

8.
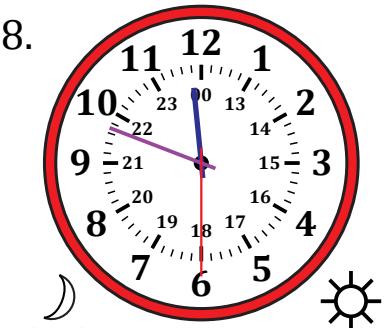

11:48:30

9.
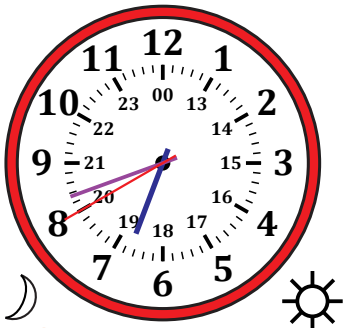

06:41:40

10.
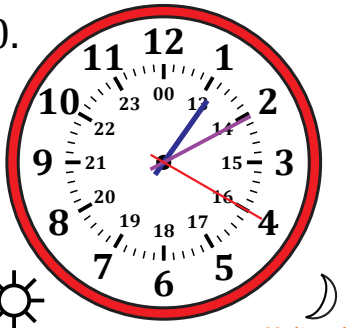

13:10:20

11.
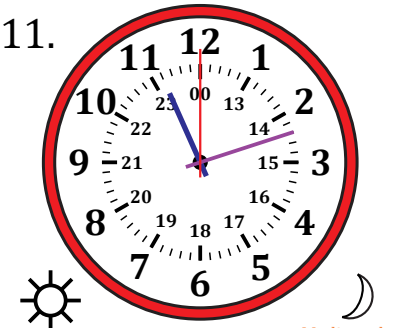

23:12:00

12.
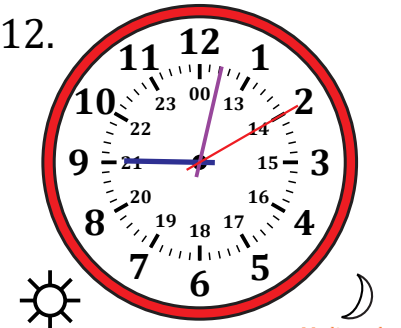

21:02:10

Leer la Hora en Relojes Analógicos (D)

Nombre: _____ Fecha: _____

Lea cada hora y escríbala en el espacio debajo del reloj.

1.
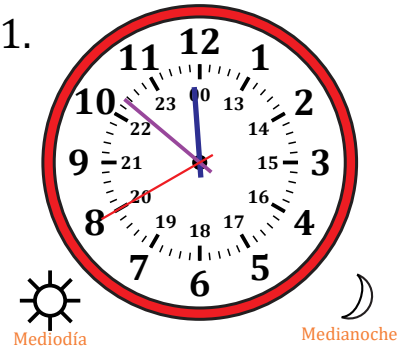

_____

2.
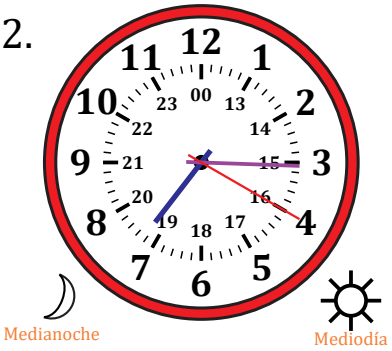

_____

3.
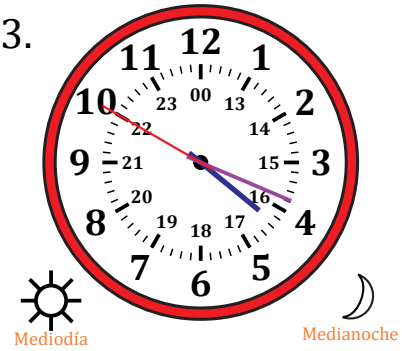

_____

4.
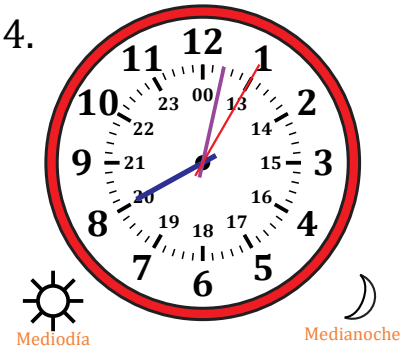

_____

5.
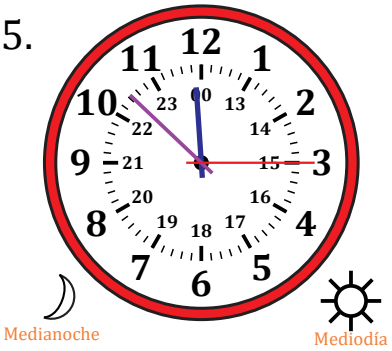

_____

6.
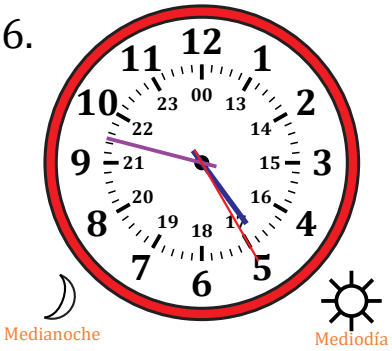

_____

7.
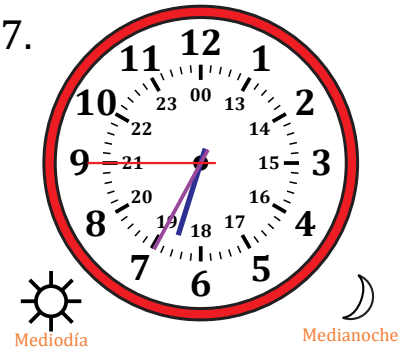

_____

8.
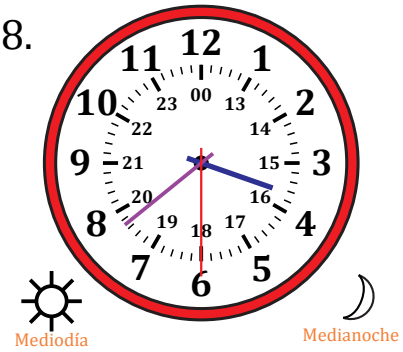

_____

9.
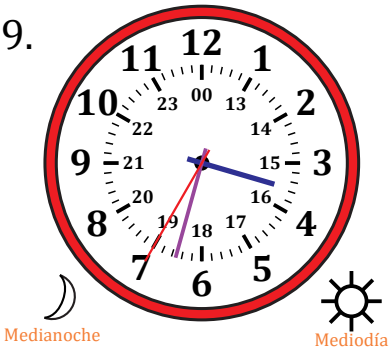

_____

10.
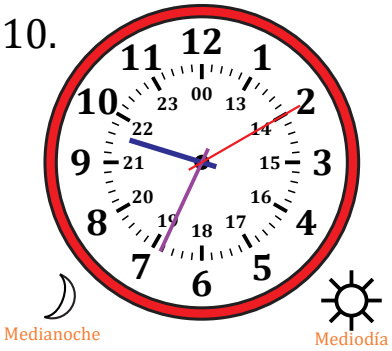

_____

11.
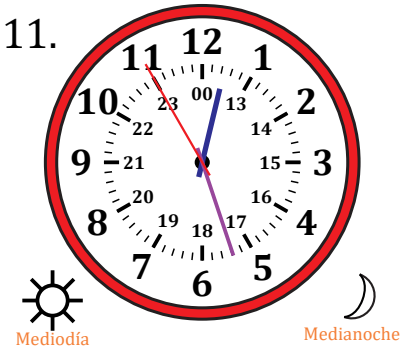

_____

12.
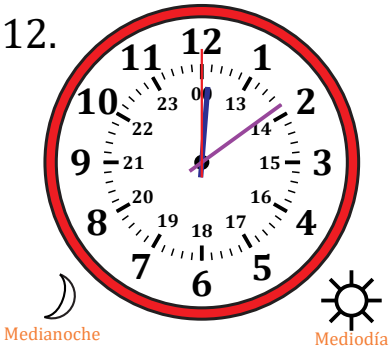

_____

Leer la Hora en Relojes Analógicos (D) Respuestas

Nombre: _____ Fecha: _____

Lea cada hora y escríbala en el espacio debajo del reloj.

1.
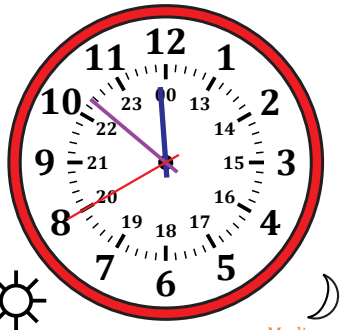

23:51:40

2.
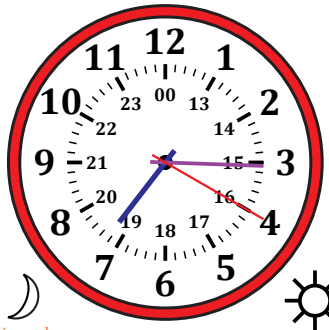

07:15:20

3.
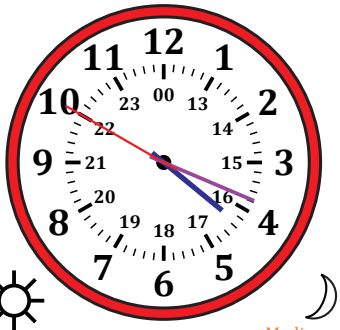

16:18:50

4.
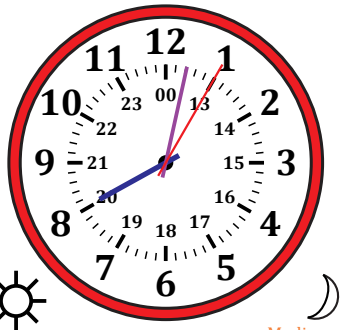

20:02:05

5.
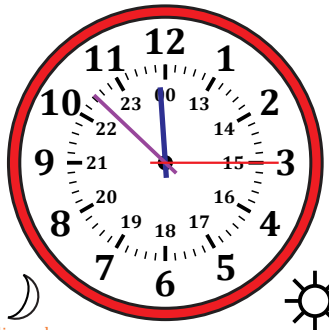

11:52:15

6.
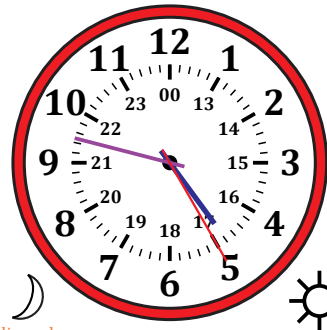

04:47:25

7.
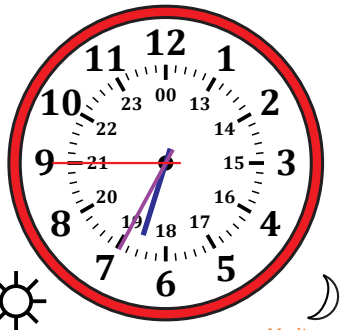

18:34:45

8.
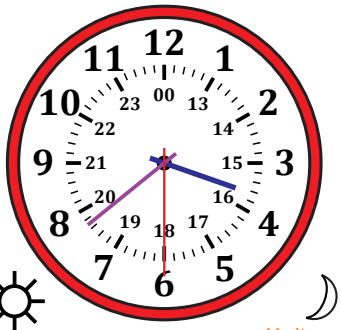

15:38:30

9.
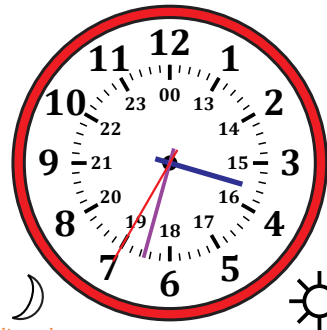

03:32:35

10.
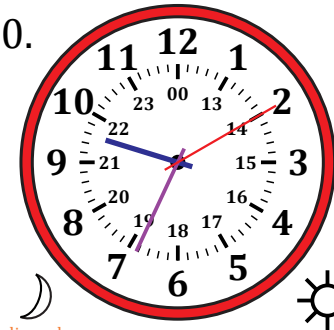

09:34:10

11.
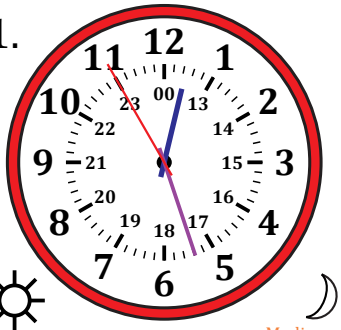

12:26:55

12.
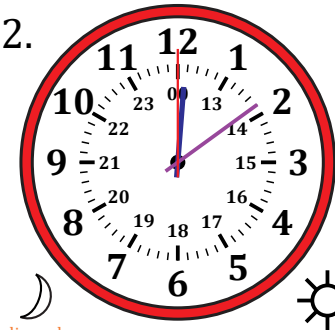

00:09:00

Leer la Hora en Relojes Analógicos (E)

Nombre: _____ Fecha: _____

Lea cada hora y escríbala en el espacio debajo del reloj.

1.
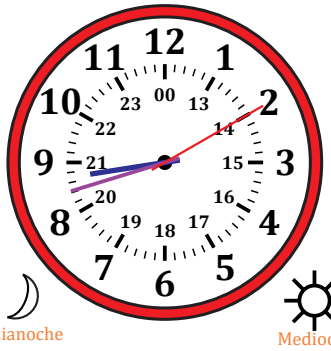

_____

2.
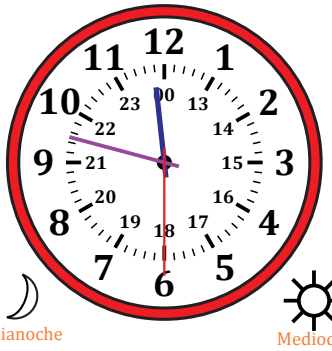

_____

3.
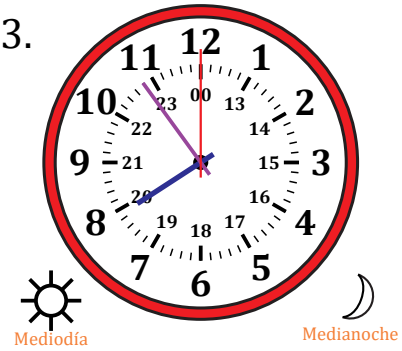

_____

4.
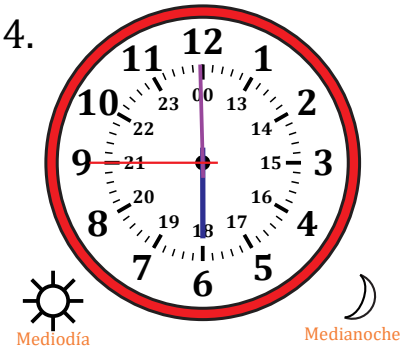

_____

5.
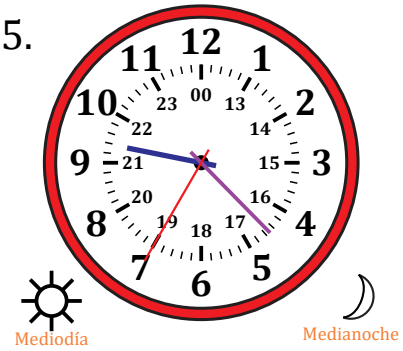

_____

6.
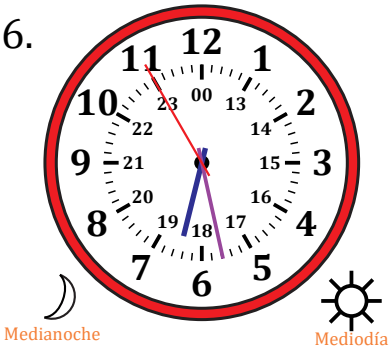

_____

7.
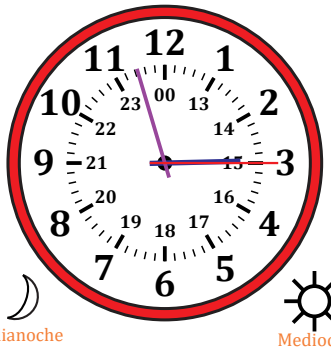

_____

8.
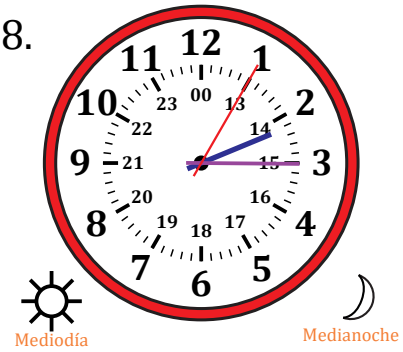

_____

9.
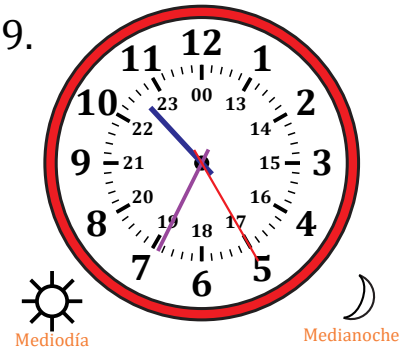

_____

10.
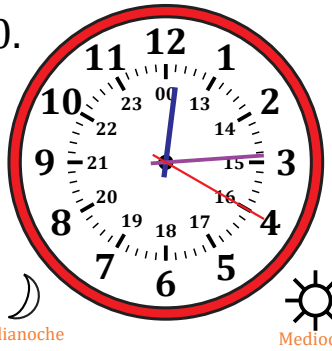

_____

11.
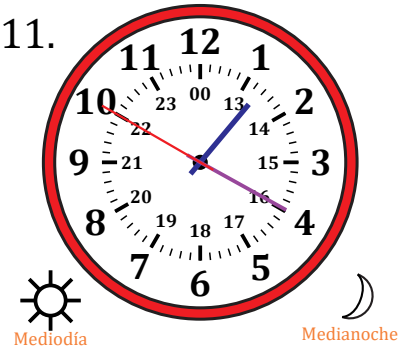

_____

12.
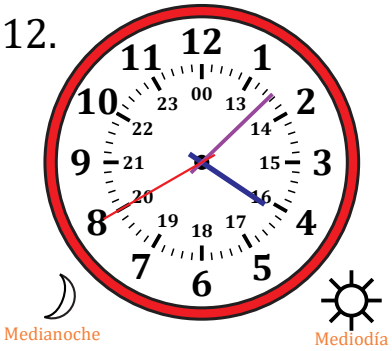

_____

Leer la Hora en Relojes Analógicos (E) Respuestas

Nombre: _____ Fecha: _____

Lea cada hora y escríbala en el espacio debajo del reloj.

1.
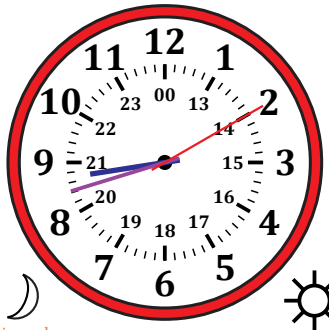

08:42:10

2.
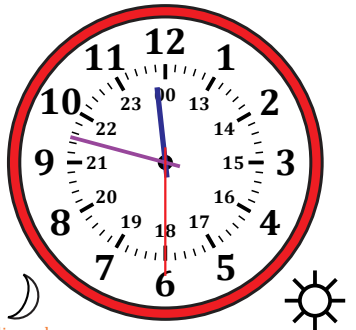

11:47:30

3.
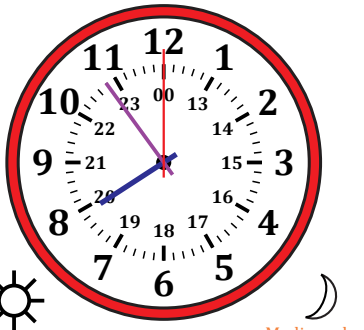

19:54:00

4.
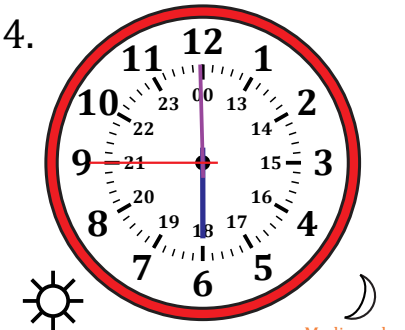

17:59:45

5.
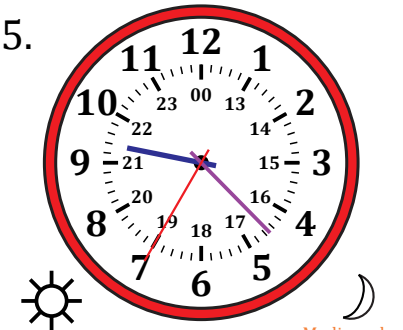

21:22:35

6.
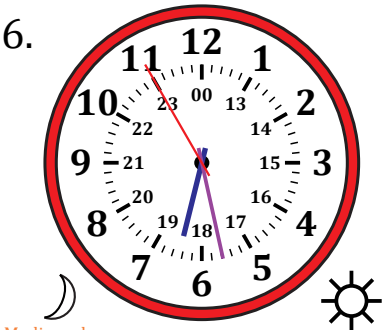

06:27:55

7.
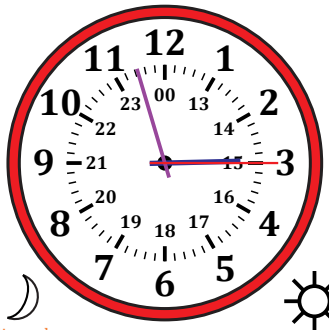

02:57:15

8.
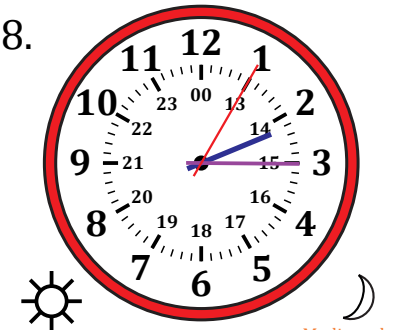

14:15:05

9.
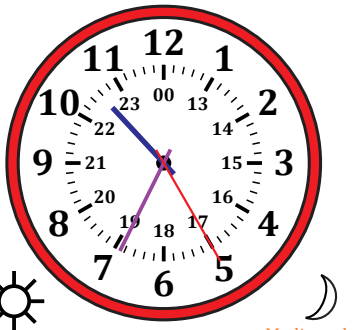

22:34:25

10.
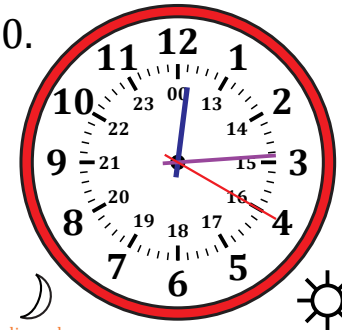

00:14:20

11.
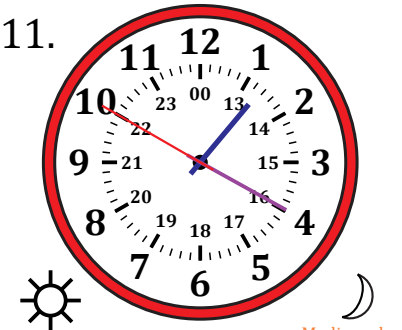

13:19:50

12.
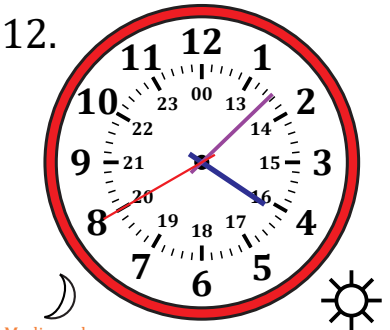

04:07:40

Leer la Hora en Relojes Analógicos (F)

Nombre: _____ Fecha: _____

Lea cada hora y escríbala en el espacio debajo del reloj.

1.
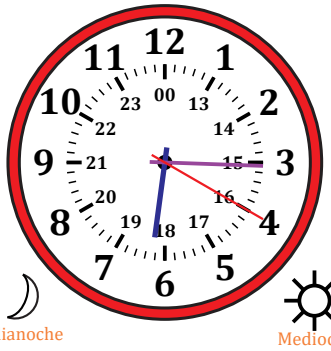

_____

2.
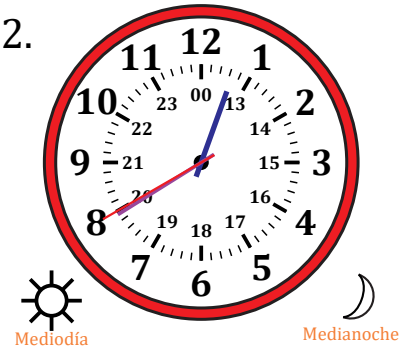

_____

3.
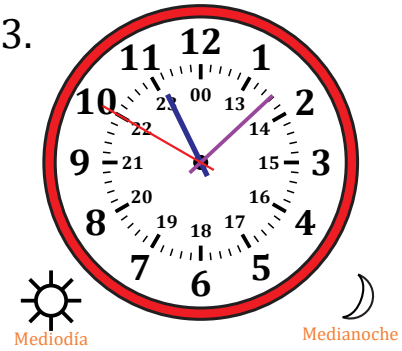

_____

4.
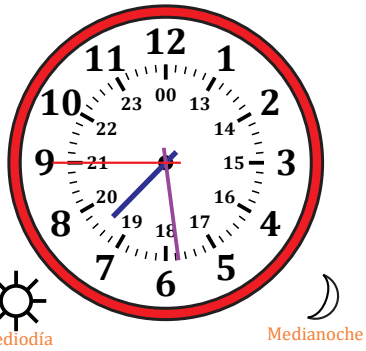

_____

5.
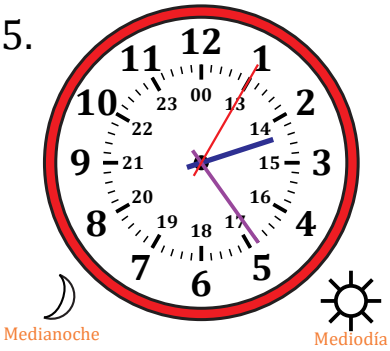

_____

6.
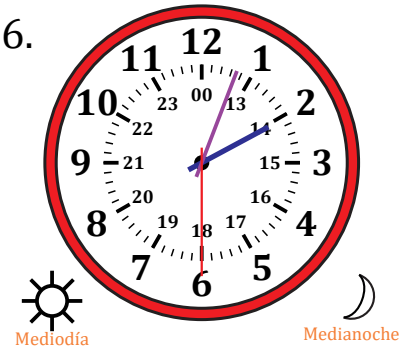

_____

7.
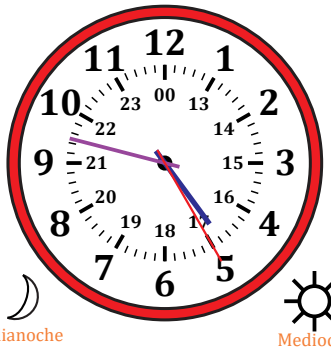

_____

8.
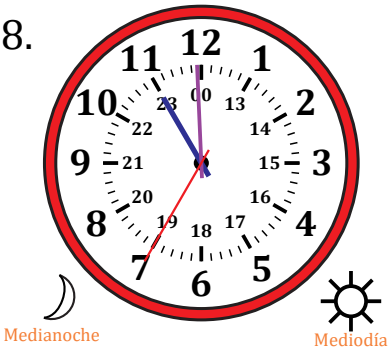

_____

9.
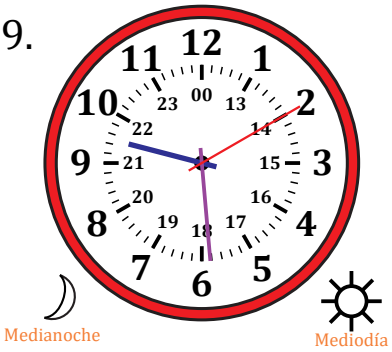

_____

10.
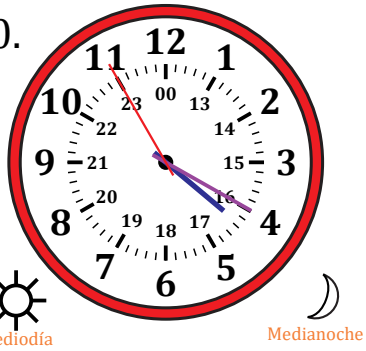

_____

11.
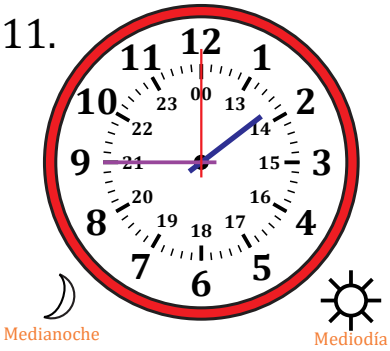

_____

12.
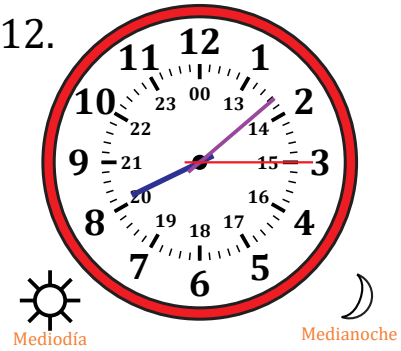

_____

Leer la Hora en Relojes Analógicos (F) Respuestas

Nombre: _____ Fecha: _____

Lea cada hora y escríbala en el espacio debajo del reloj.

1.
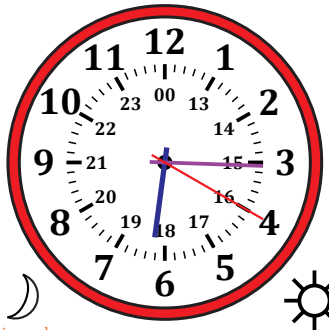

06:15:20

2.
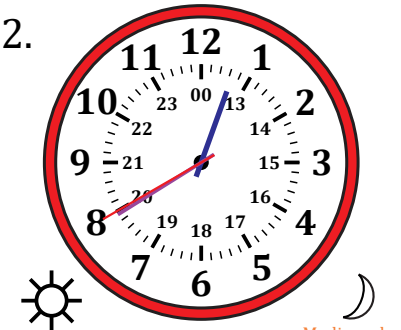

12:39:40

3.
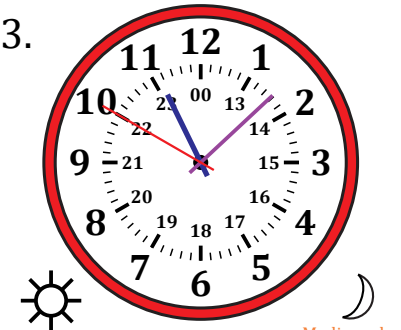

23:07:50

4.
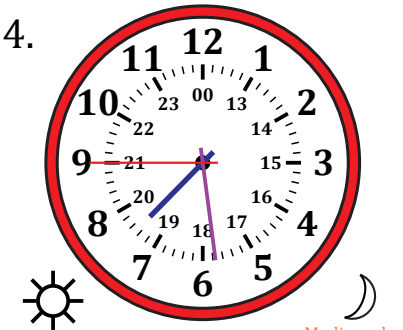

19:28:45

5.
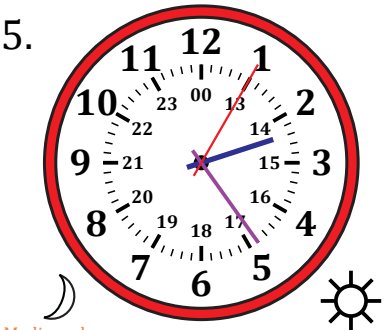

02:24:05

6.
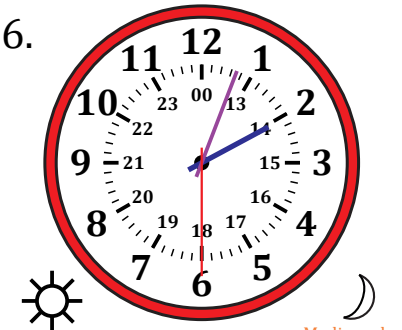

14:03:30

7.
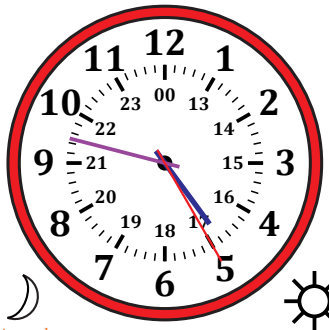

04:47:25

8.
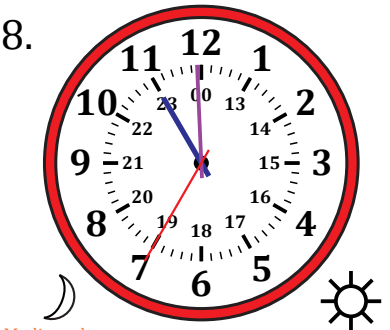

10:59:35

9.
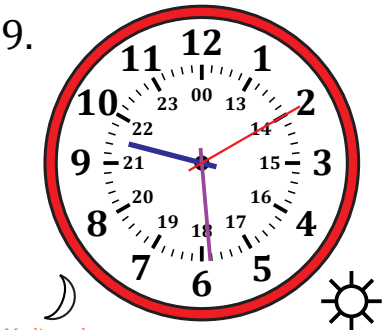

09:29:10

10.
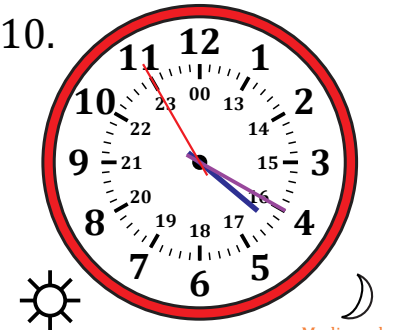

16:19:55

11.
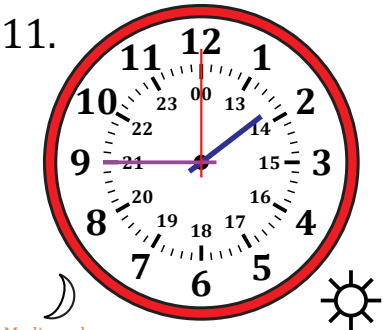

01:45:00

12.
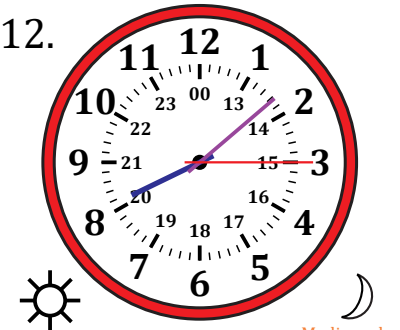

20:08:15

Leer la Hora en Relojes Analógicos (G)

Nombre: _____ Fecha: _____

Lea cada hora y escríbala en el espacio debajo del reloj.

1.
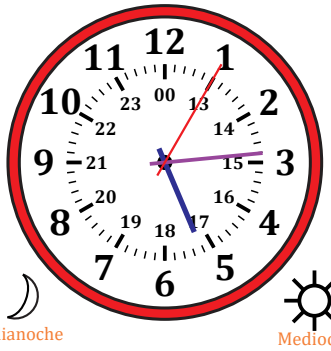

_____

2.
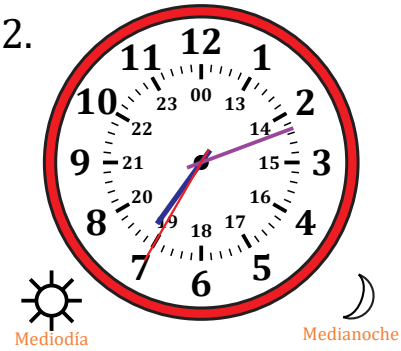

_____

3.
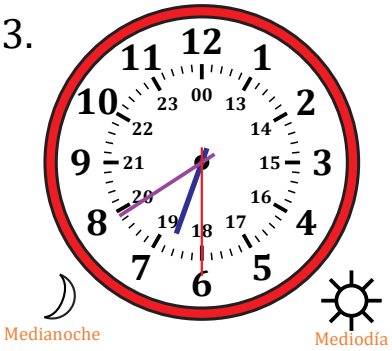

_____

4.
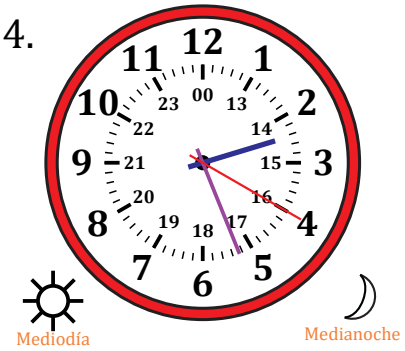

_____

5.
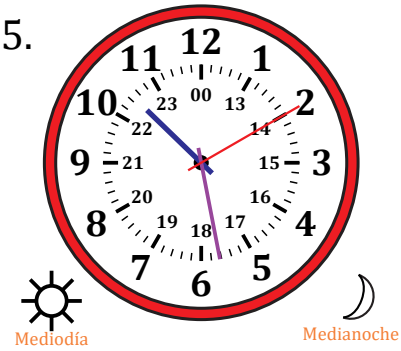

_____

6.
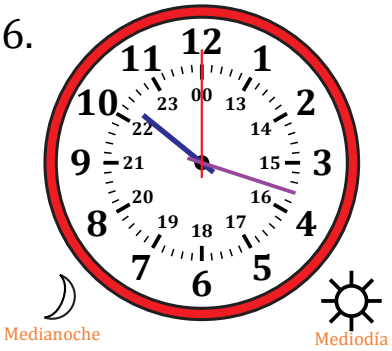

_____

7.
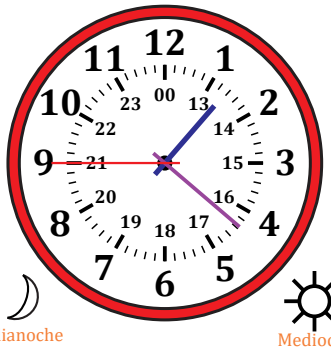

_____

8.
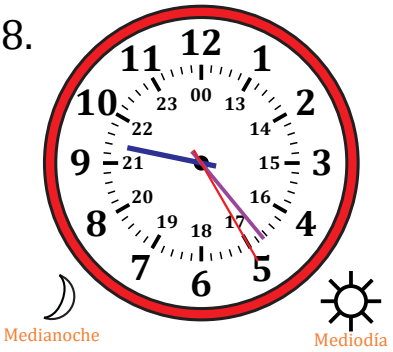

_____

9.
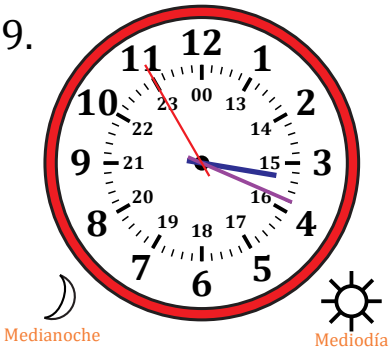

_____

10.
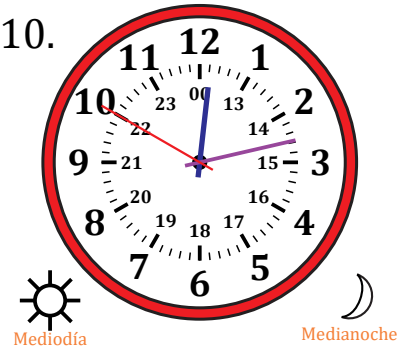

_____

11.
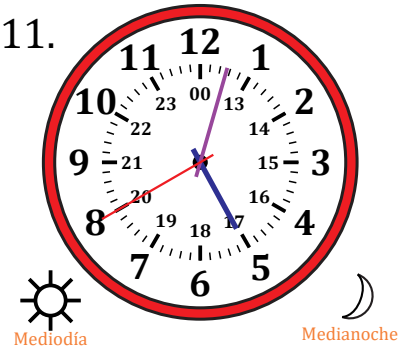

_____

12.
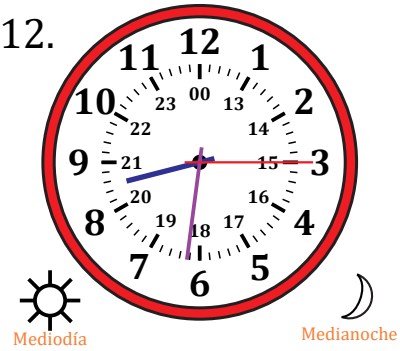

_____

Leer la Hora en Relojes Analógicos (G) Respuestas

Nombre: _____ Fecha: _____

Lea cada hora y escríbala en el espacio debajo del reloj.

1. 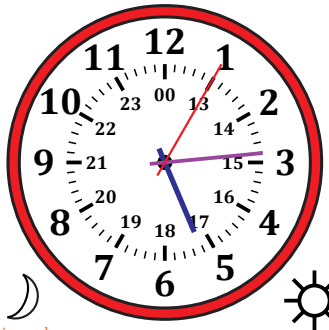

05:14:05

2. 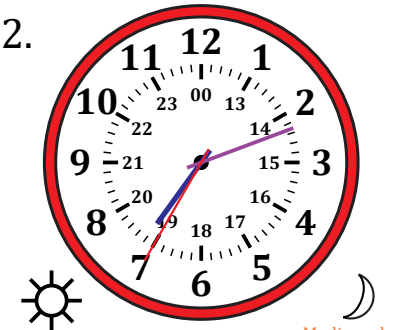

19:11:35

3. 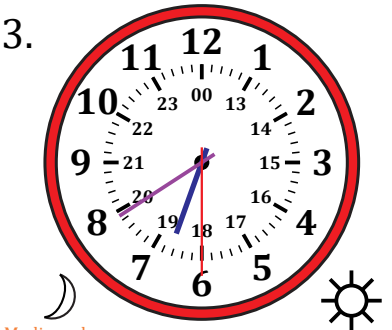

06:39:30

4. 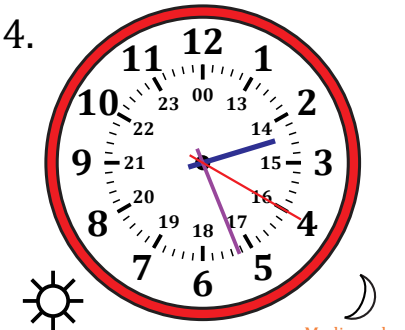

14:26:20

5. 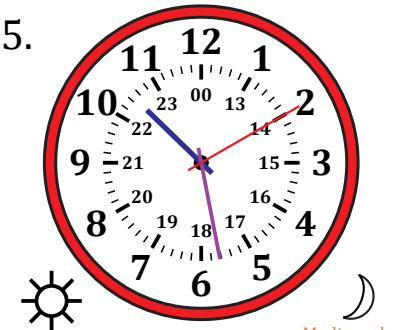

22:28:10

6. 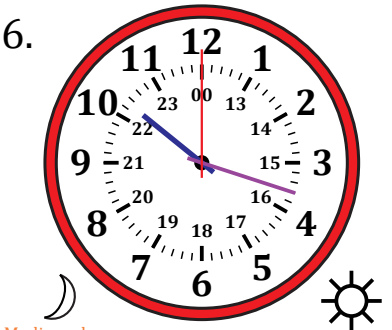

10:18:00

7. 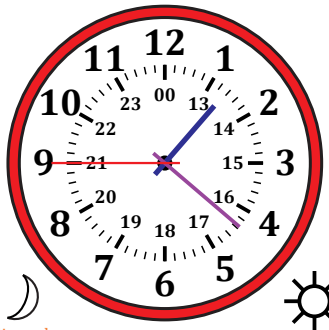

01:21:45

8. 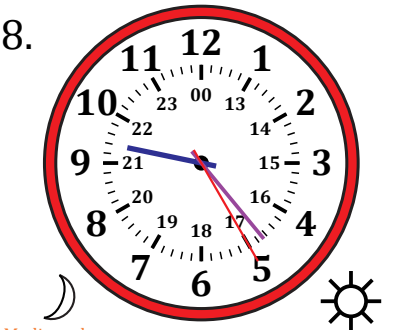

09:23:25

9. 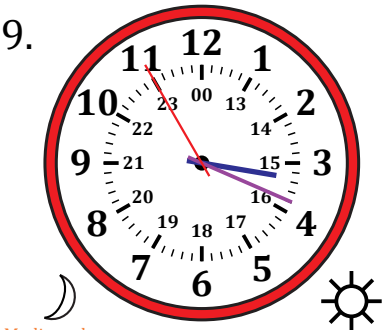

03:18:55

10. 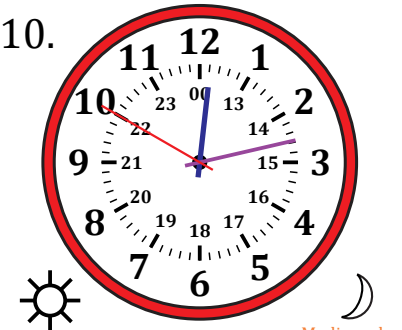

12:12:50

11. 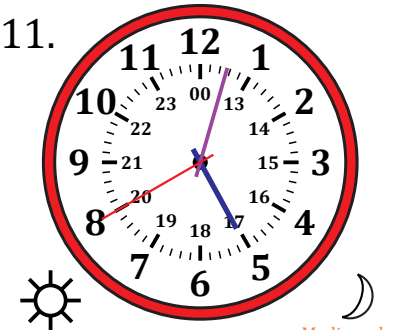

17:02:40

12. 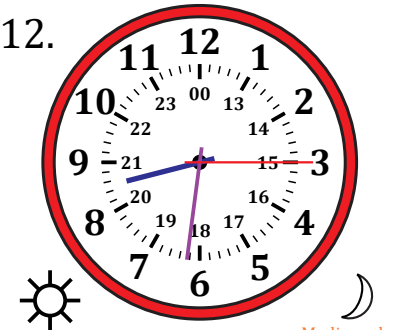

20:31:15

Leer la Hora en Relojes Analógicos (H)

Nombre: _____ Fecha: _____

Lea cada hora y escríbala en el espacio debajo del reloj.

1.
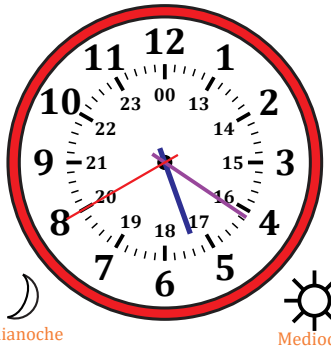

_____

2.
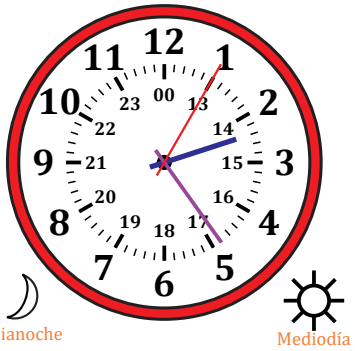

_____

3.
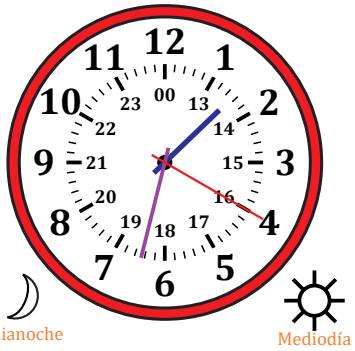

_____

4.
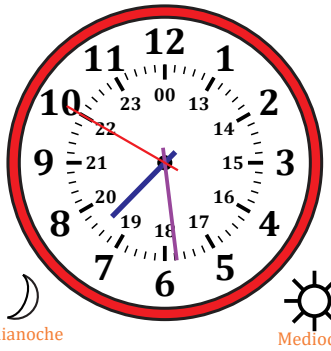

_____

5.
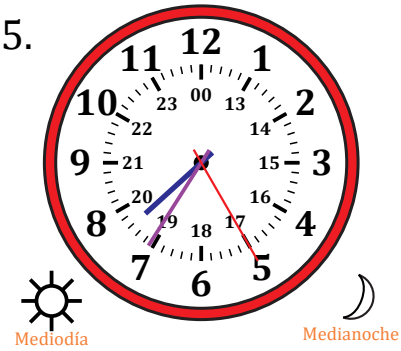

_____

6.
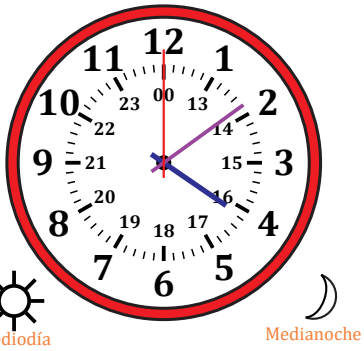

_____

7.
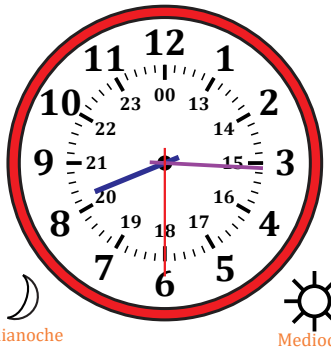

_____

8.
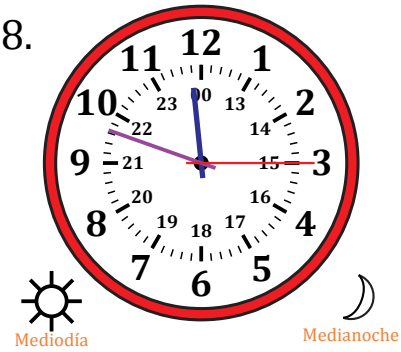

_____

9.
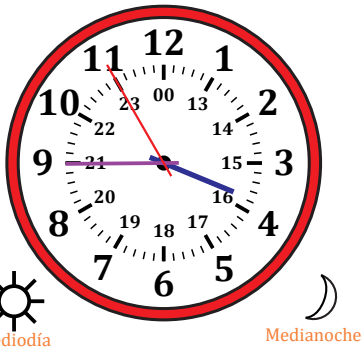

_____

10.
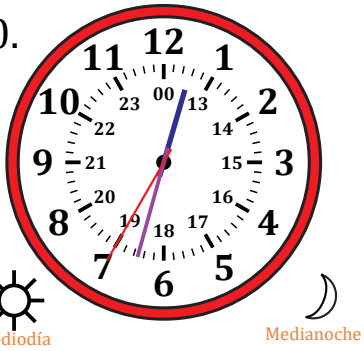

_____

11.
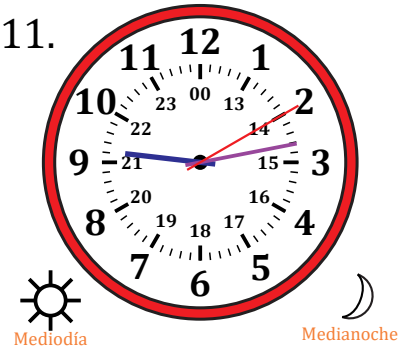

_____

12.
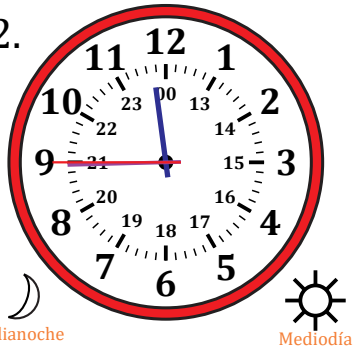

_____

Leer la Hora en Relojes Analógicos (H) Respuestas

Nombre: _____ Fecha: _____

Lea cada hora y escríbala en el espacio debajo del reloj.

1.
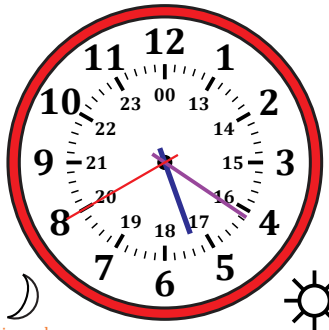

05:20:40

2.
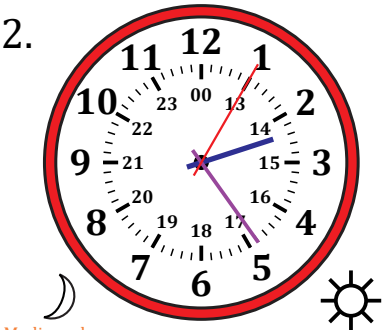

02:24:05

3.
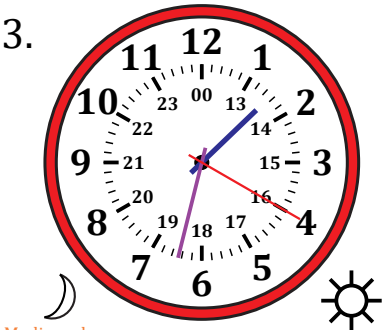

01:32:20

4.
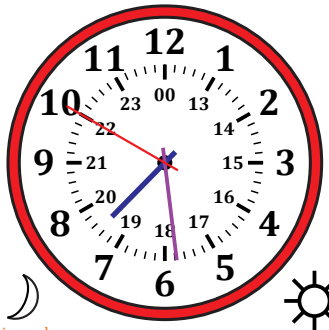

07:28:50

5.
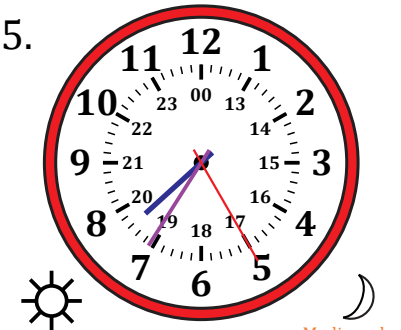

19:35:25

6.
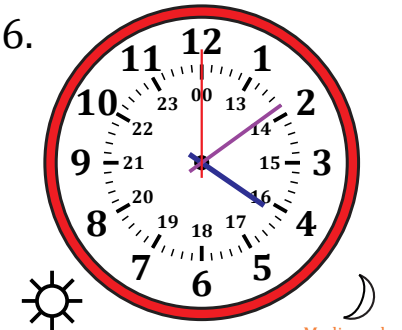

16:09:00

7.
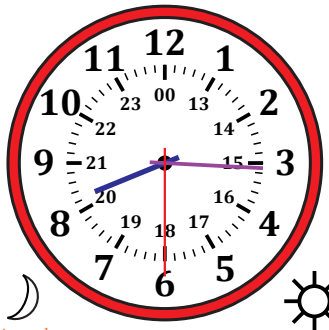

08:15:30

8.
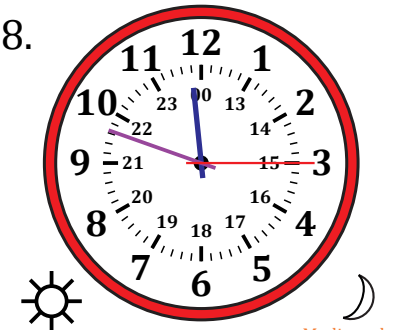

23:48:15

9.
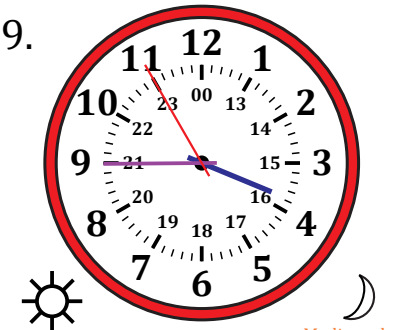

15:44:55

10.
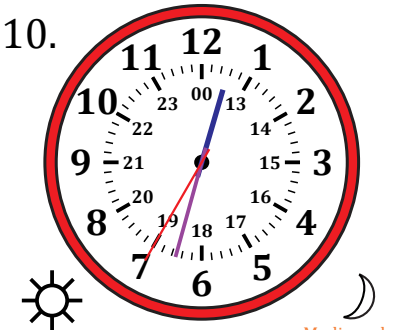

12:32:35

11.
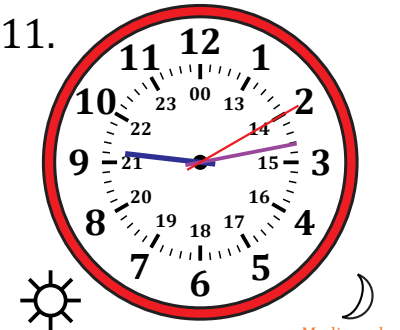

21:13:10

12.
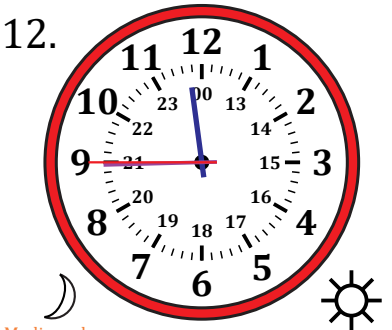

11:44:45

Leer la Hora en Relojes Analógicos (I)

Nombre: _____ Fecha: _____

Lea cada hora y escríbala en el espacio debajo del reloj.

1.
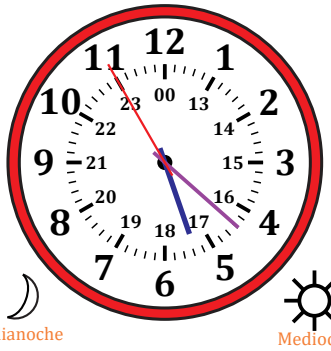

_____

2.
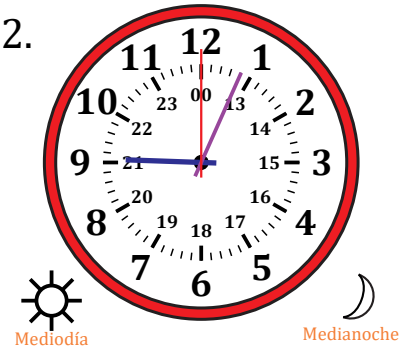

_____

3.
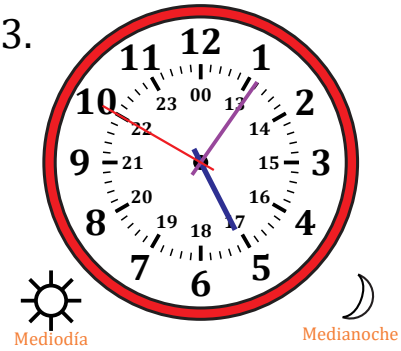

_____

4.
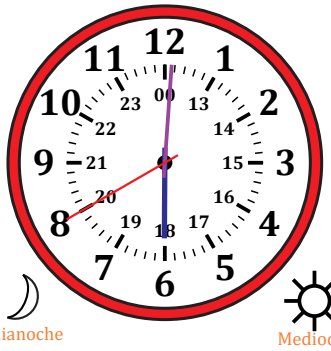

_____

5.
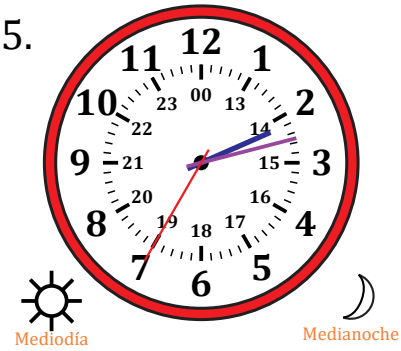

_____

6.
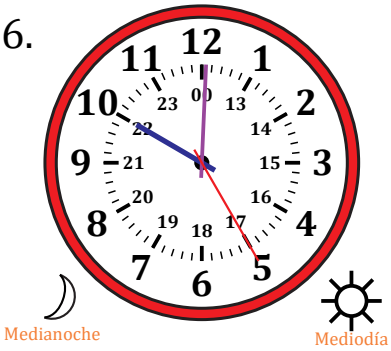

_____

7.
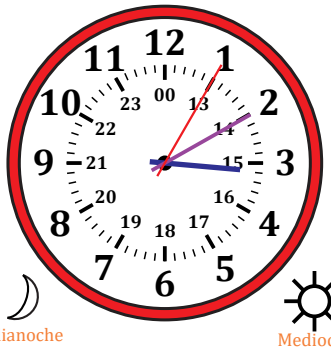

_____

8.
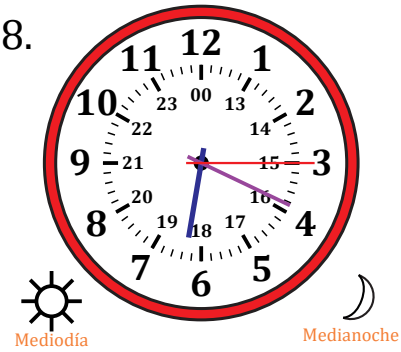

_____

9.
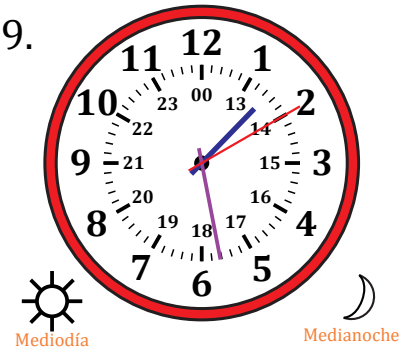

_____

10.
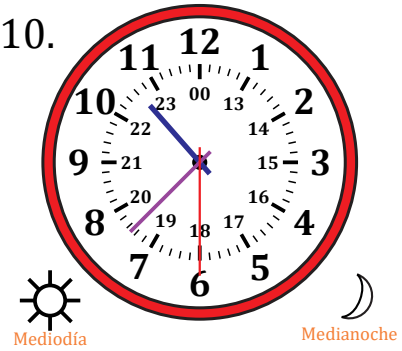

_____

11.
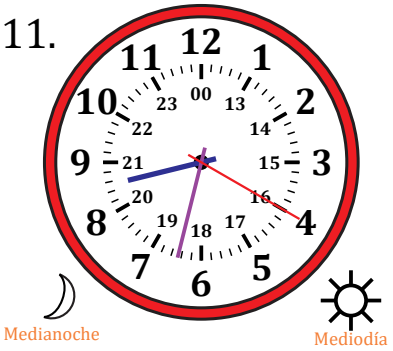

_____

12.
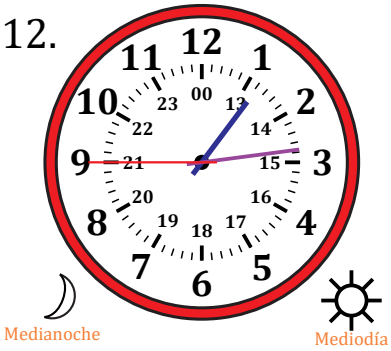

_____

Leer la Hora en Relojes Analógicos (I) Respuestas

Nombre: _____ Fecha: _____

Lea cada hora y escríbala en el espacio debajo del reloj.

1. 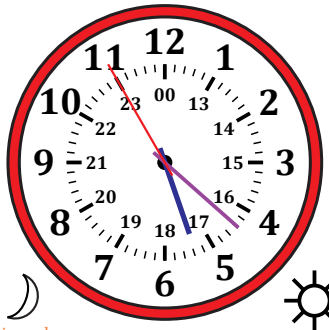

05:21:55

2. 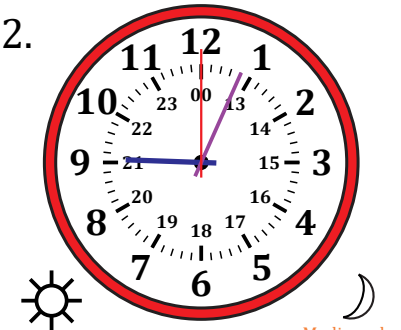

21:04:00

3. 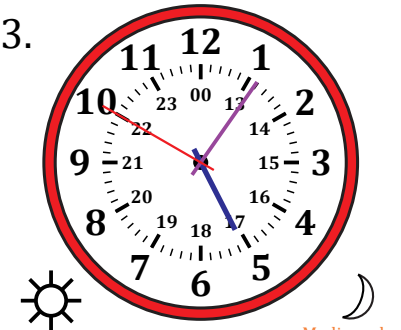

17:05:50

4. 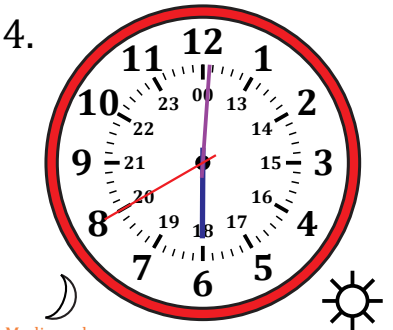

06:00:40

5. 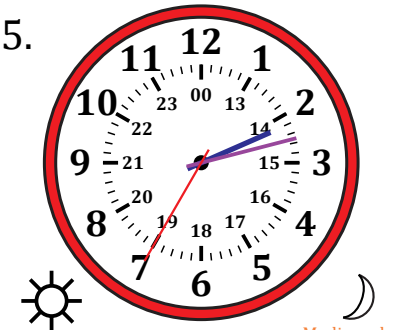

14:12:35

6. 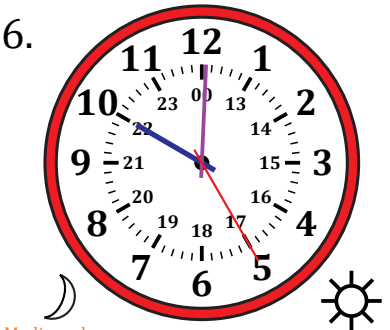

10:00:25

7. 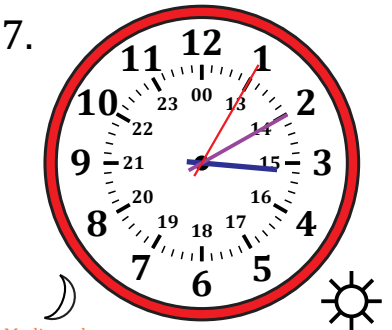

03:10:05

8. 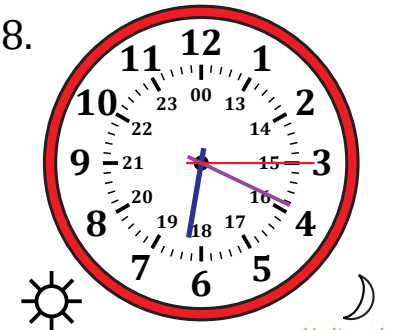

18:19:15

9. 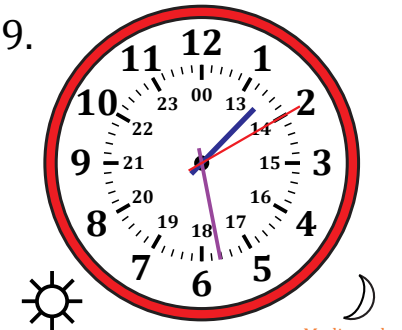

13:28:10

10. 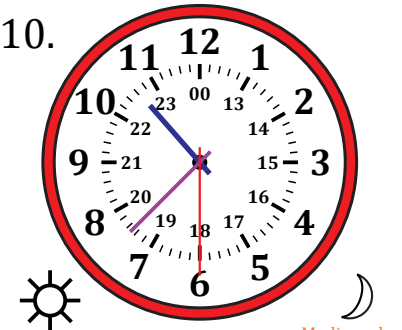

22:37:30

11. 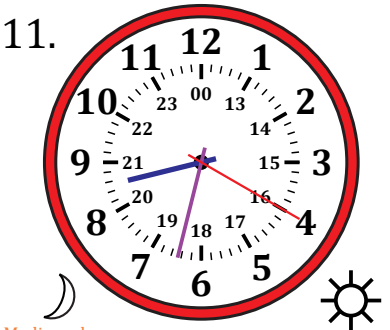

08:32:20

12. 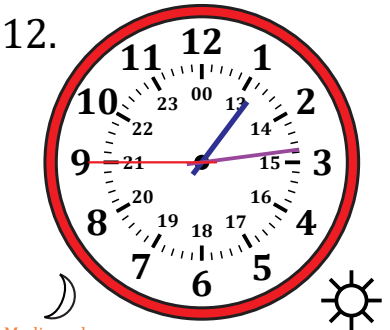

01:13:45

Leer la Hora en Relojes Analógicos (J)

Nombre: _____ Fecha: _____

Lea cada hora y escríbala en el espacio debajo del reloj.

1.

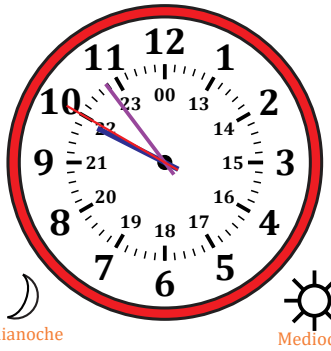

_____

2.

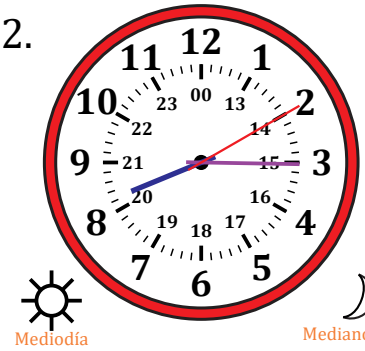

_____

3.

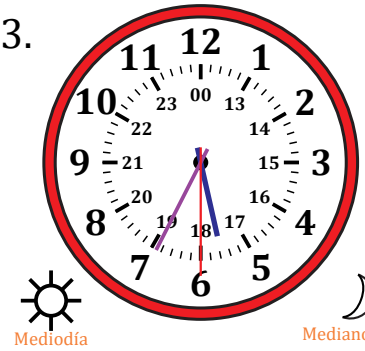

_____

4.

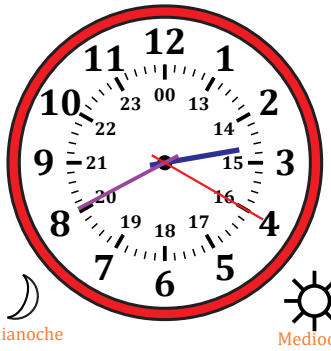

_____

5.

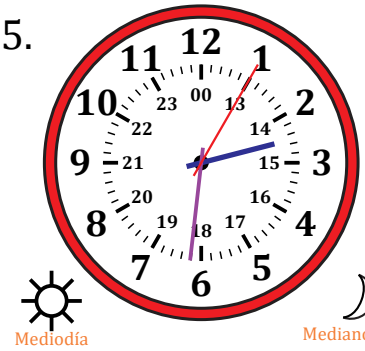

_____

6.

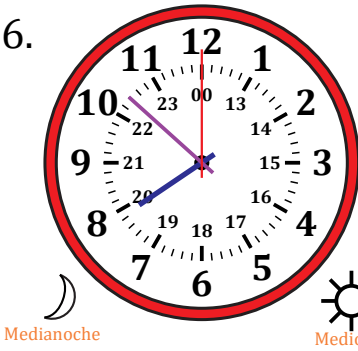

_____

7.

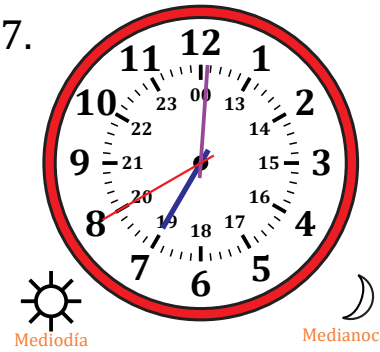

_____

8.

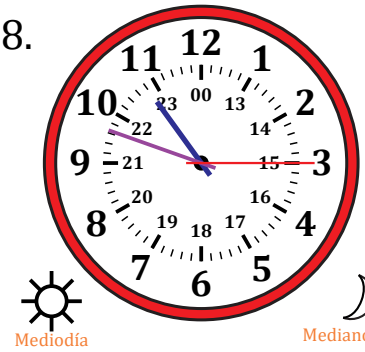

_____

9.

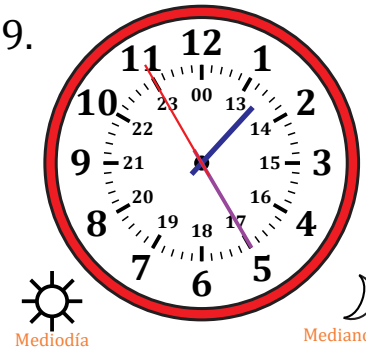

_____

10.

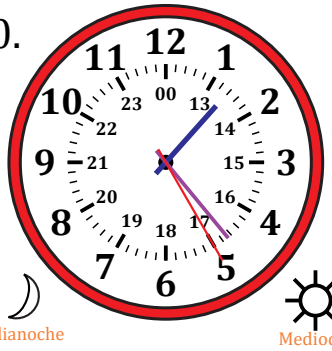

_____

11.

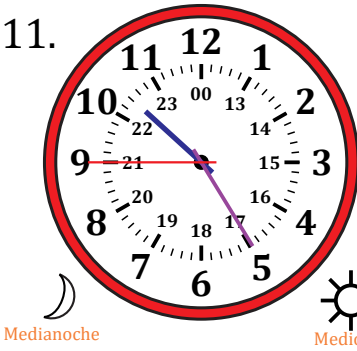

_____

12.

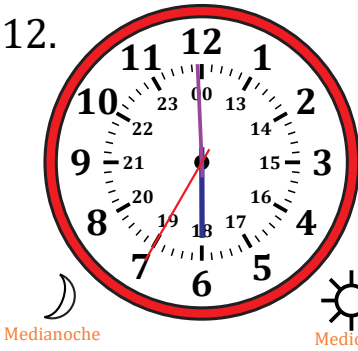

_____

Leer la Hora en Relojes Analógicos (J) Respuestas

Nombre: _____ Fecha: _____

Lea cada hora y escríbala en el espacio debajo del reloj.

1.
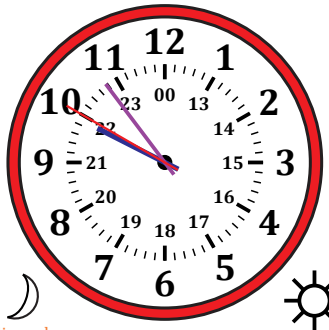

09:53:50

2.
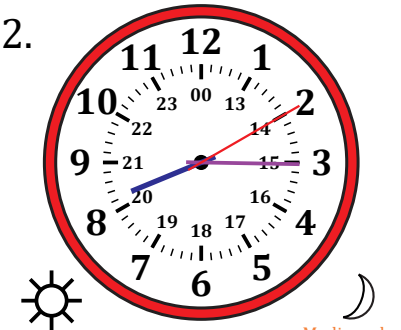

20:15:10

3.
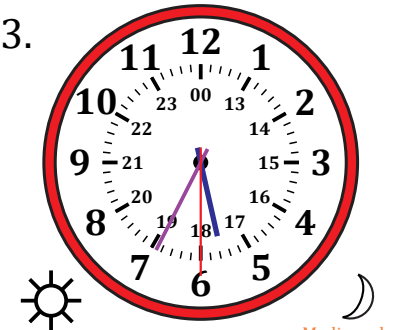

17:34:30

4.
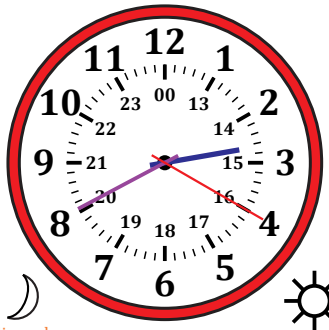

02:40:20

5.
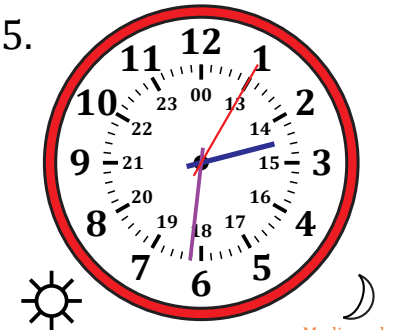

14:31:05

6.
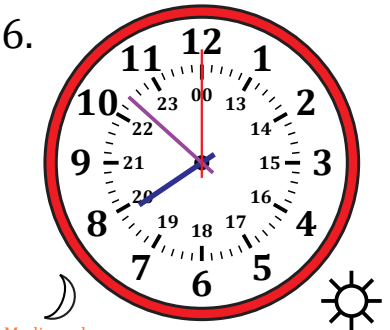

07:52:00

7.
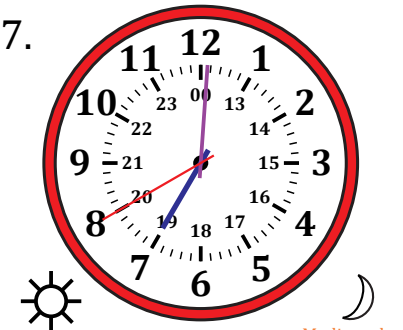

19:00:40

8.
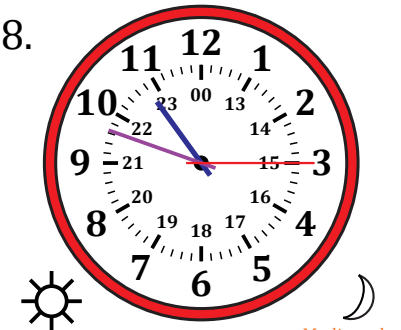

22:48:15

9.
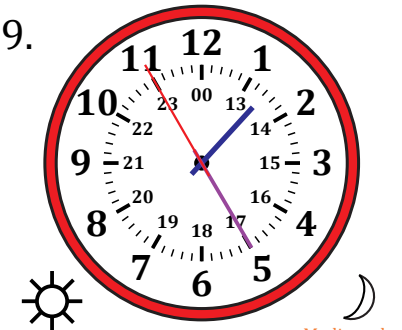

13:24:55

10.
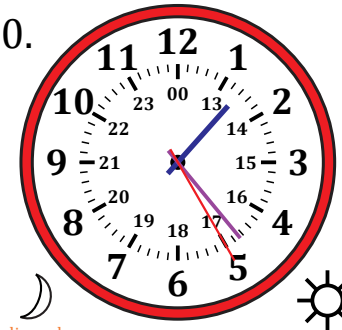

01:23:25

11.
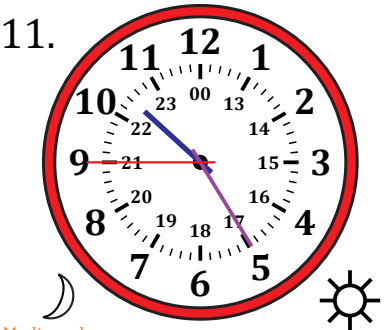

10:24:45

12.
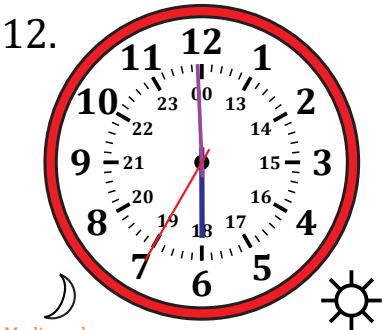

05:59:35