












# Leer la Hora en Relojes Analógicos (A)

Nombre: \_\_\_\_\_

Fecha: \_\_\_\_\_

Lea cada hora y escríbala en el espacio debajo del reloj.

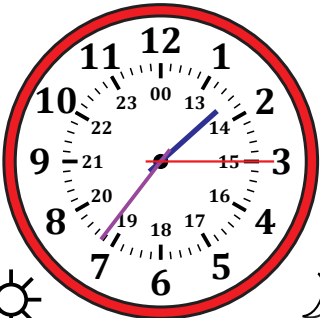



# Leer la Hora en Relojes Analógicos (A) Respuestas

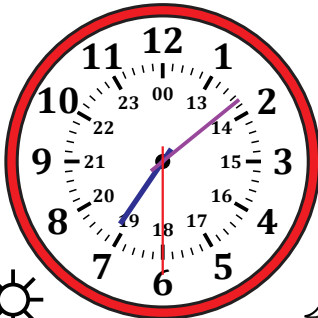
Nombre: \_\_\_\_\_


Fecha: \_\_\_\_\_


Lea cada hora y escríbala en el espacio debajo del reloj.


1.    
 Mediodía 13:36:15 Medianoche


2.    
 Medianoche 04:44:15 Mediodía


3.    
 Mediodía 19:08:30 Medianoche


4.    
 Medianoche 11:09:45 Mediodía


5.    
 Medianoche 03:36:30 Mediodía

6.    
 Medianoche 00:49:45 Mediodía

7.    
 Mediodía 21:51:00 Medianoche

8.    
 Medianoche 08:37:00 Mediodía

9.    
 Mediodía 16:12:15 Medianoche

10.    
 Medianoche 06:27:00 Mediodía

11.    
 Mediodía 23:05:30 Medianoche

12.    
 Mediodía 15:05:45 Medianoche