Leer la Hora en Relojes Analógicos (A)

Nombre: _____ Fecha: _____

Lea cada hora y escríbala en el espacio debajo del reloj.

1.
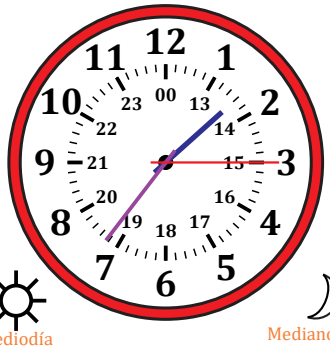

_____

2.
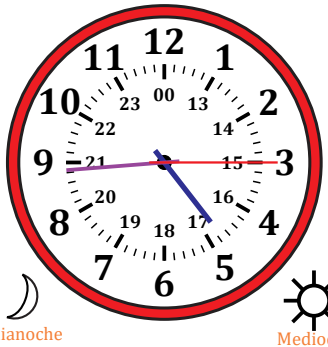

_____

3.
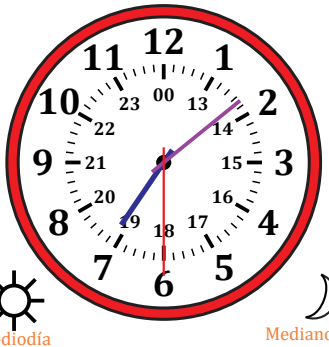

_____

4.
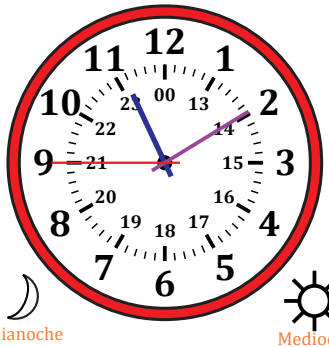

_____

5.
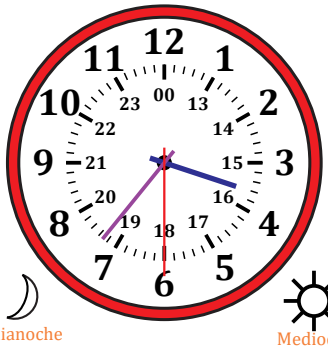

_____

6.
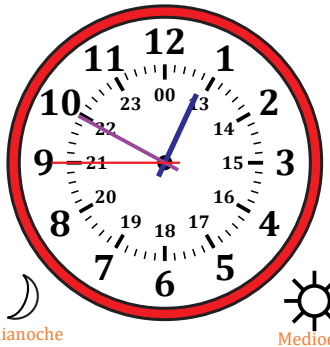

_____

7.
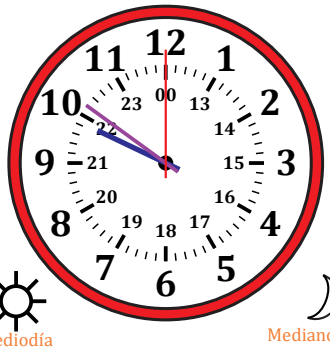

_____

8.
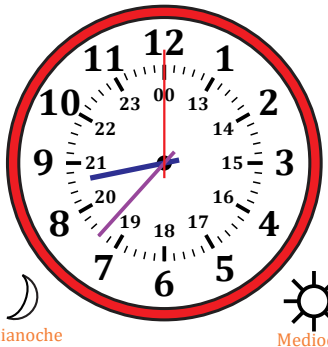

_____

9.
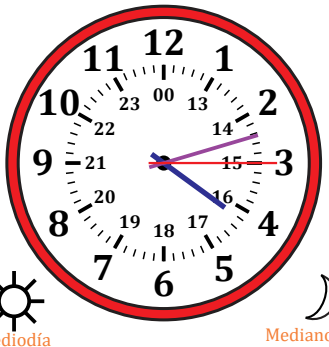

_____

10.
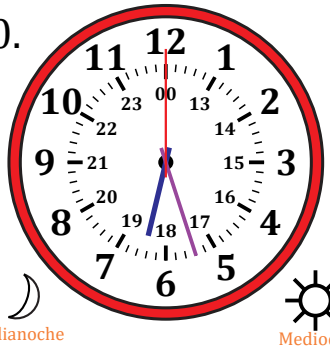

_____

11.
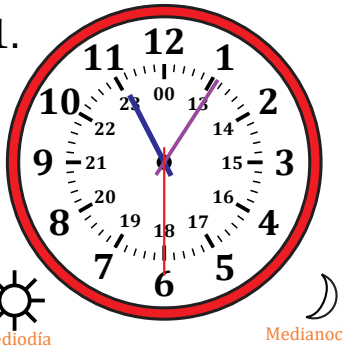

_____

12.
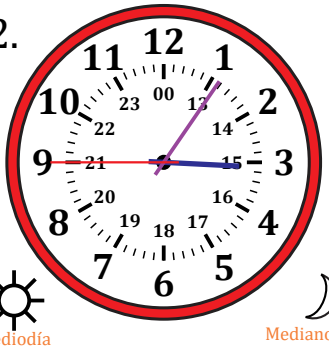

_____

Leer la Hora en Relojes Analógicos (A) Respuestas

Nombre: _____ Fecha: _____

Lea cada hora y escríbala en el espacio debajo del reloj.

1.
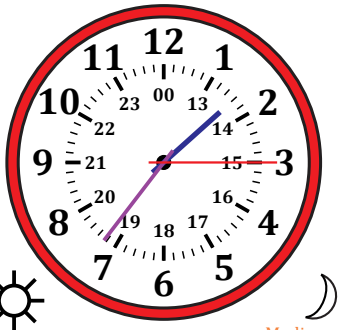

13:36:15

2.
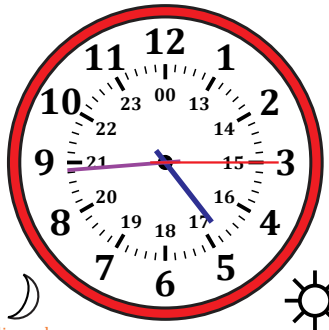

04:44:15

3.
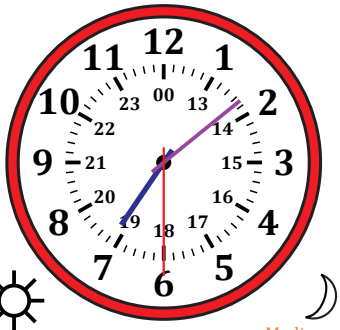

19:08:30

4.
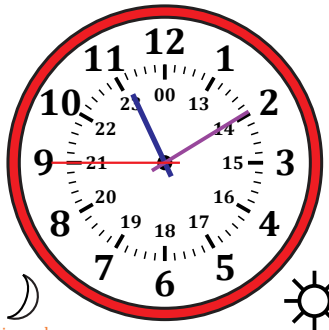

11:09:45

5.
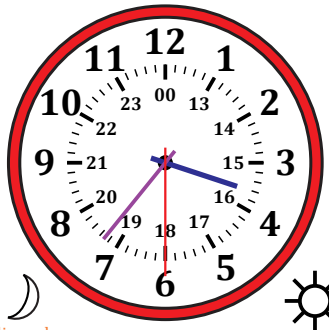

03:36:30

6.
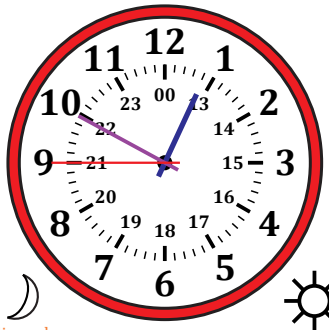

00:49:45

7.
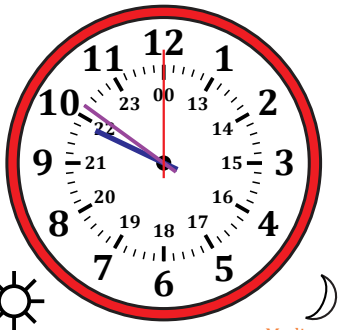

21:51:00

8.
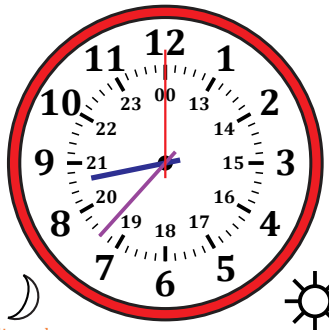

08:37:00

9.
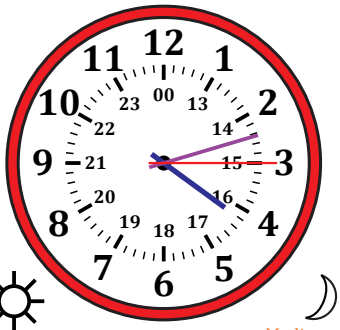

16:12:15

10.
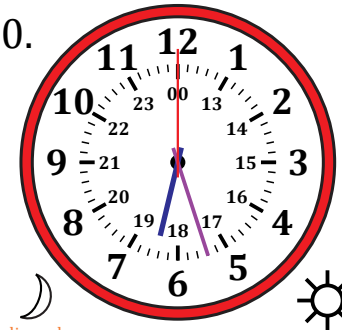

06:27:00

11.
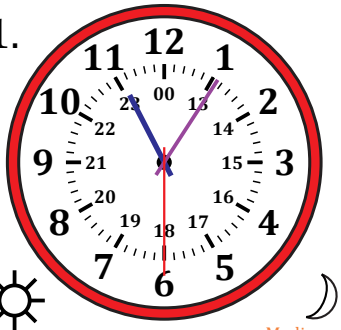

23:05:30

12.
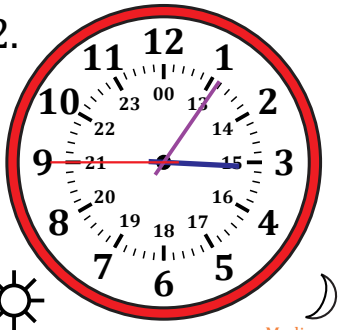

15:05:45

Leer la Hora en Relojes Analógicos (B)

Nombre: _____ Fecha: _____

Lea cada hora y escríbala en el espacio debajo del reloj.

1.
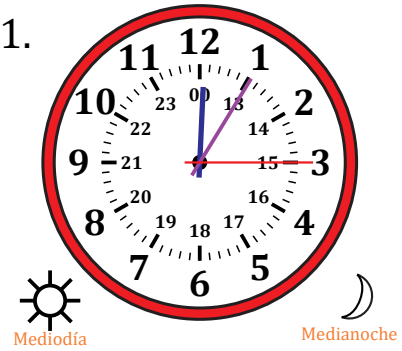

_____

2.
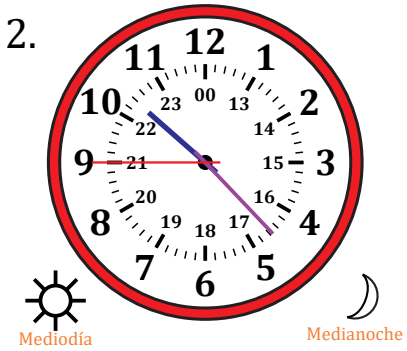

_____

3.
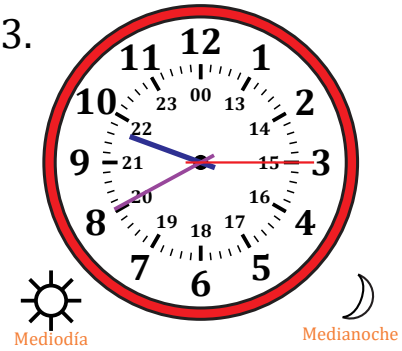

_____

4.
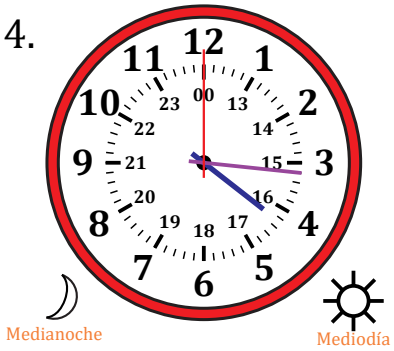

_____

5.
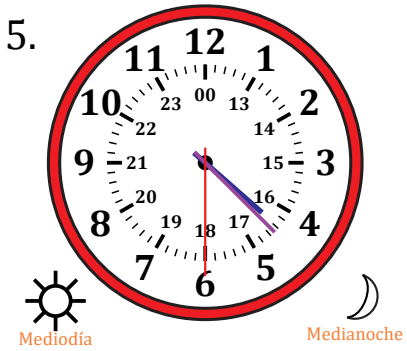

_____

6.
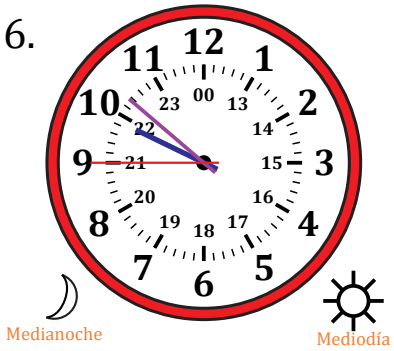

_____

7.
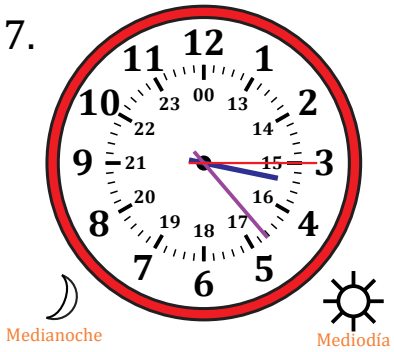

_____

8.
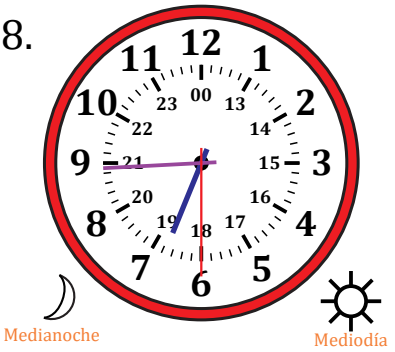

_____

9.
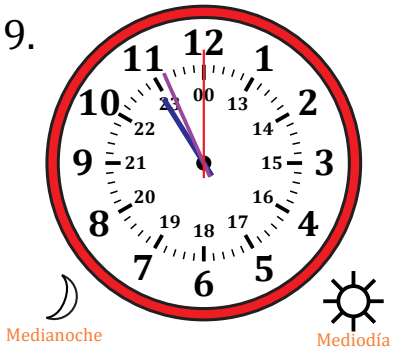

_____

10.
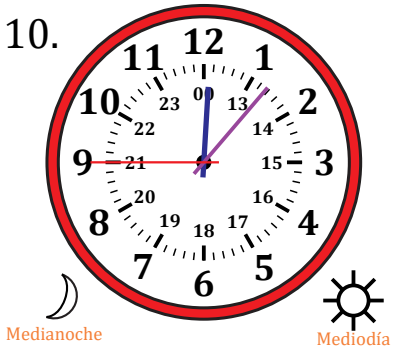

_____

11.
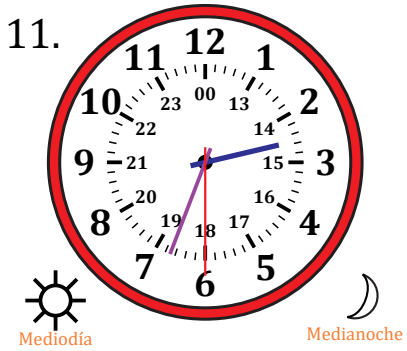

_____

12.
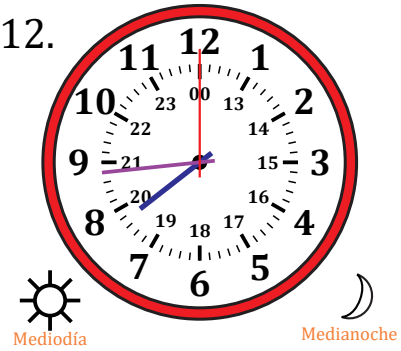

_____

Leer la Hora en Relojes Analógicos (B) Respuestas

Nombre: _____ Fecha: _____

Lea cada hora y escríbala en el espacio debajo del reloj.

1.
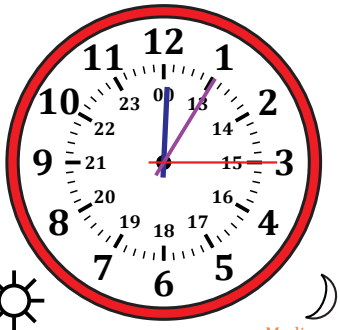

12:05:15

2.
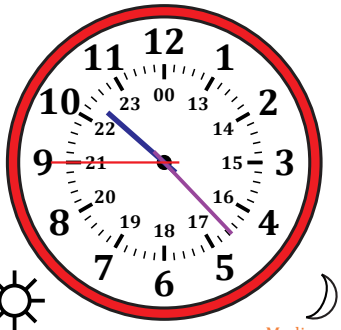

22:22:45

3.
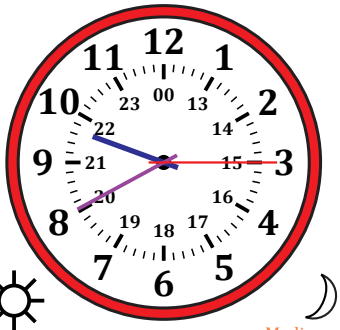

21:40:15

4.
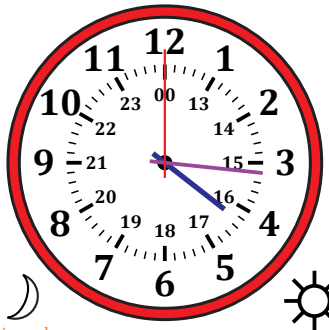

04:16:00

5.
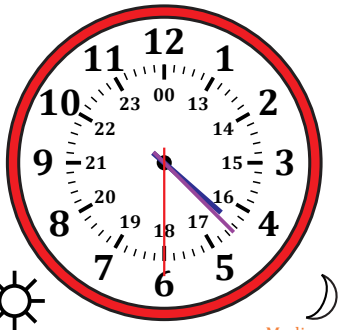

16:22:30

6.
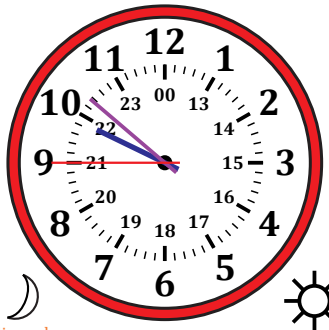

09:51:45

7.
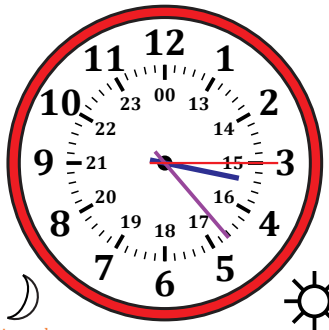

03:23:15

8.
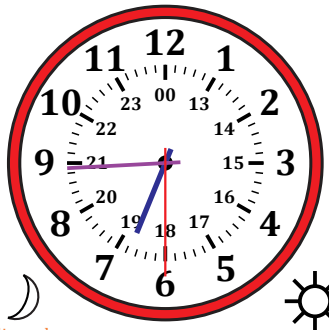

06:44:30

9.
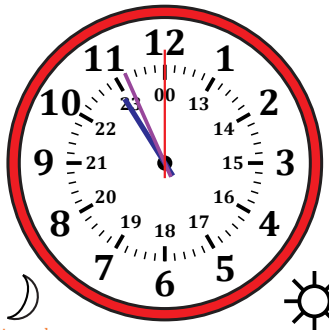

10:56:00

10.
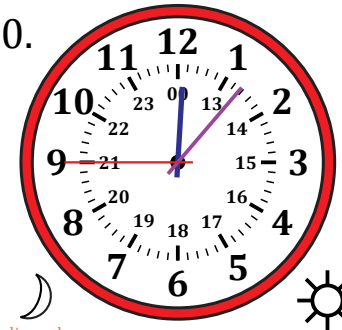

00:06:45

11.
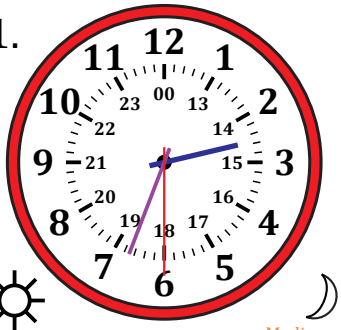

14:33:30

12.
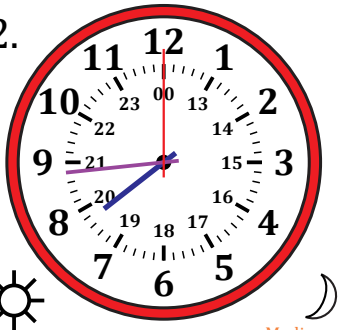

19:44:00

Leer la Hora en Relojes Analógicos (C)

Nombre: _____ Fecha: _____

Lea cada hora y escríbala en el espacio debajo del reloj.

1.
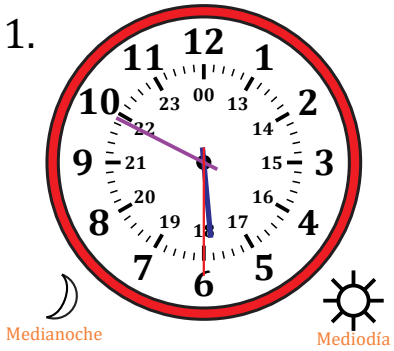

_____

2.
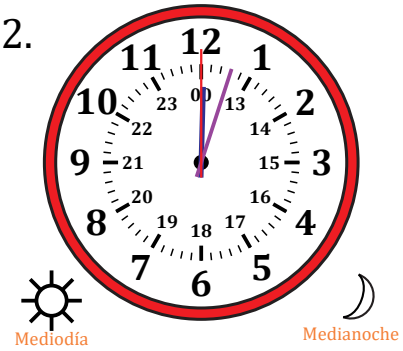

_____

3.
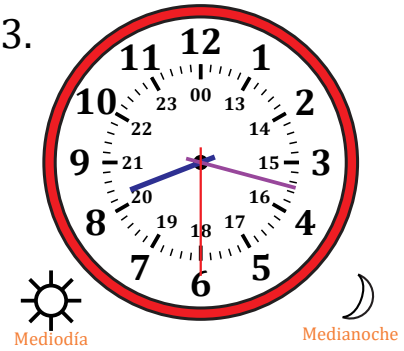

_____

4.
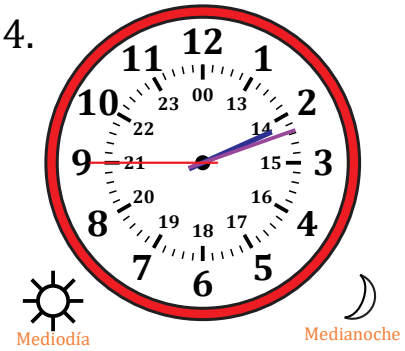

_____

5.
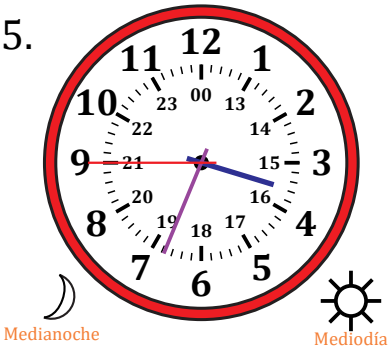

_____

6.
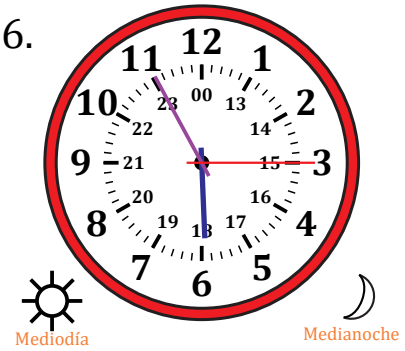

_____

7.
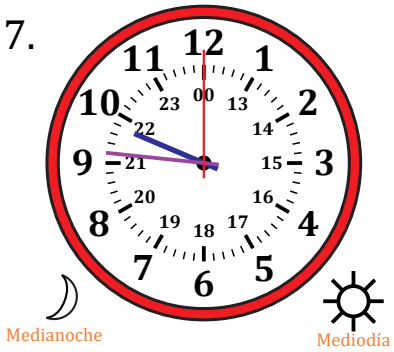

_____

8.
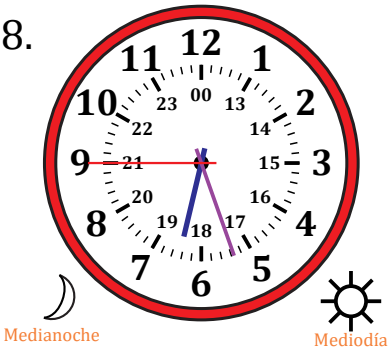

_____

9.
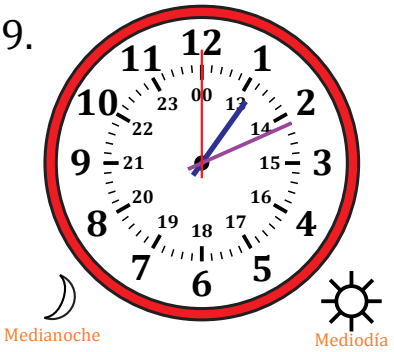

_____

10.
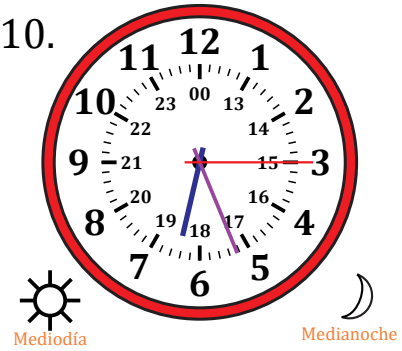

_____

11.
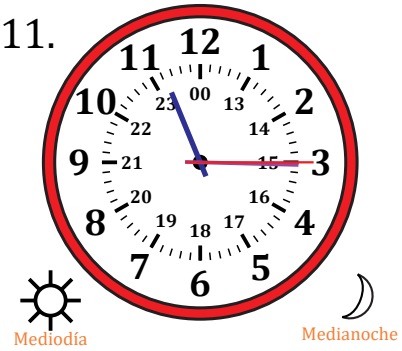

_____

12.
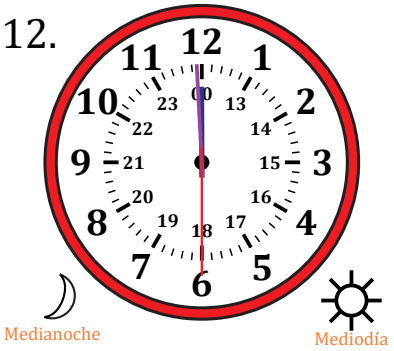

_____

Leer la Hora en Relojes Analógicos (C) Respuestas

Nombre: _____ Fecha: _____

Lea cada hora y escríbala en el espacio debajo del reloj.

1.
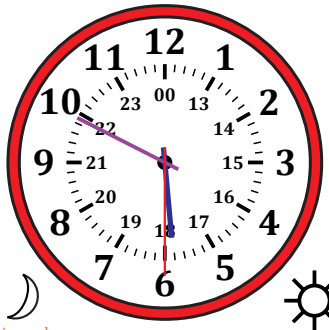

05:49:30

2.
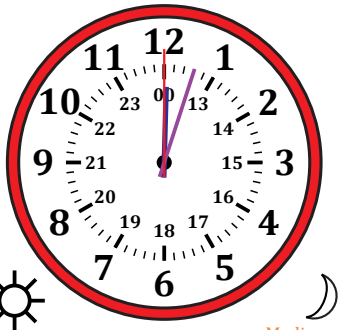

12:03:00

3.
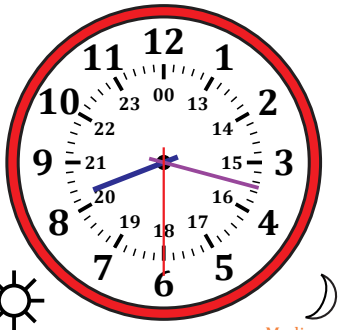

20:17:30

4.
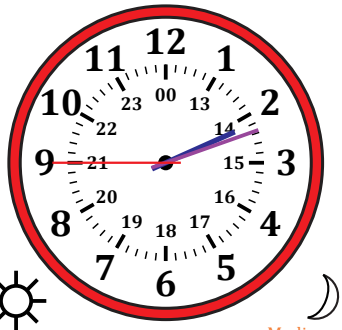

14:11:45

5.
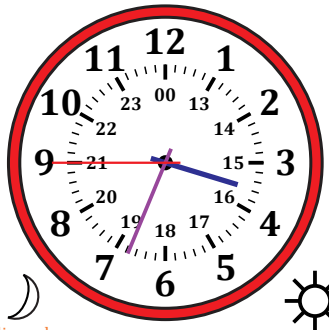

03:33:45

6.
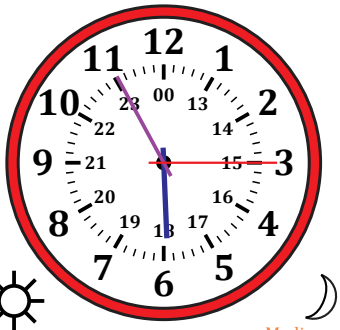

17:55:15

7.
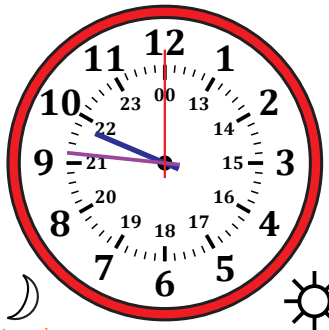

09:46:00

8.
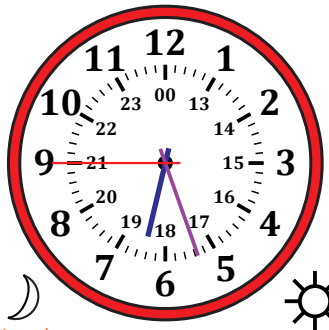

06:26:45

9.
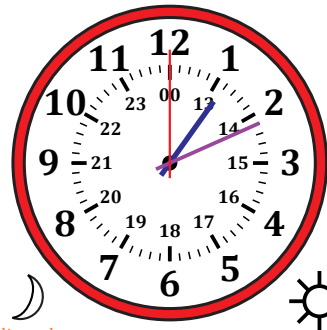

01:11:00

10.
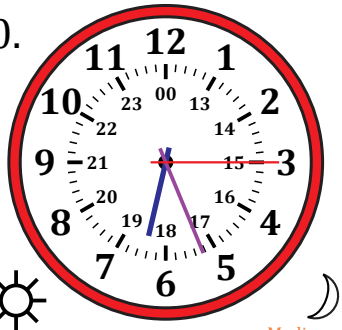

18:26:15

11.
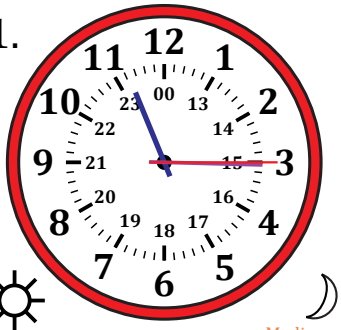

23:15:15

12.
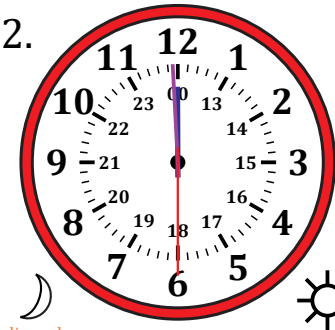

11:59:30

Leer la Hora en Relojes Analógicos (D)

Nombre: _____ Fecha: _____

Lea cada hora y escríbala en el espacio debajo del reloj.

1.
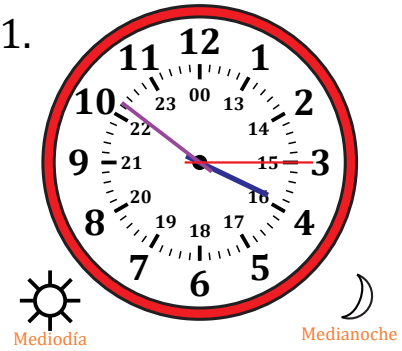

_____

2.
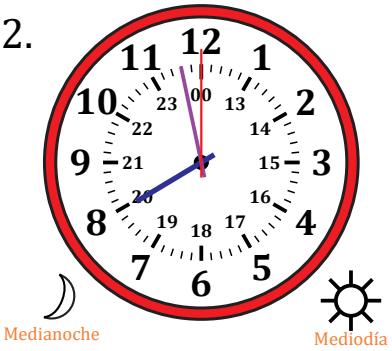

_____

3.
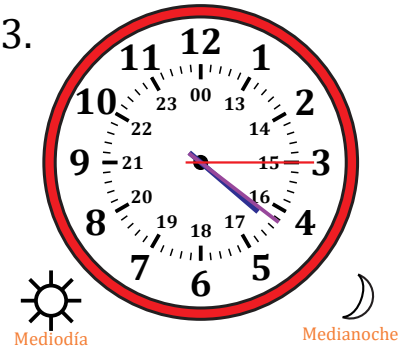

_____

4.
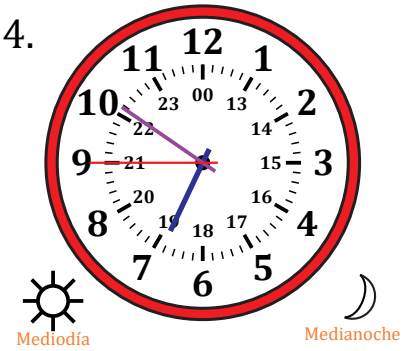

_____

5.
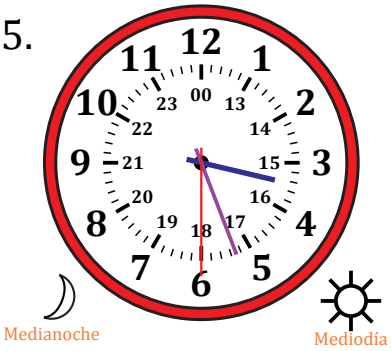

_____

6.
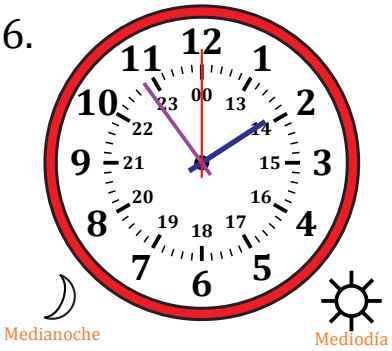

_____

7.
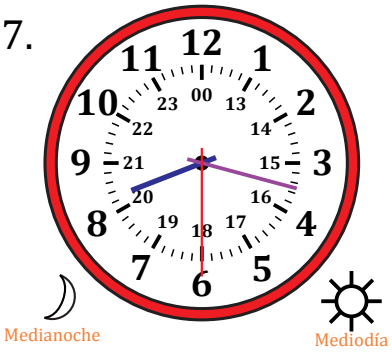

_____

8.
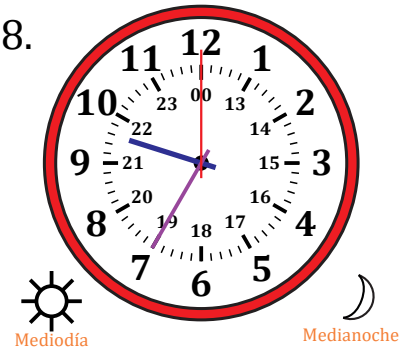

_____

9.
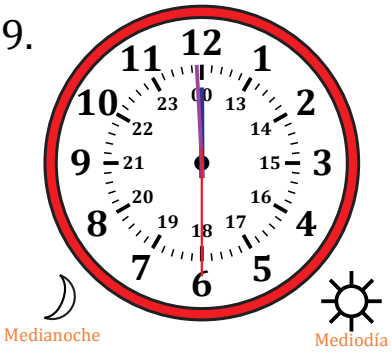

_____

10.
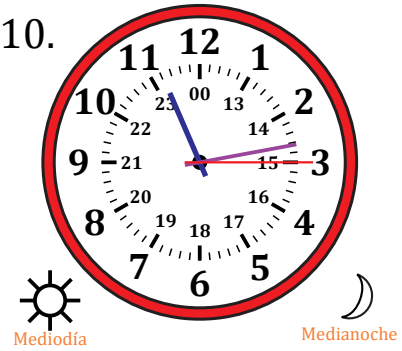

_____

11.
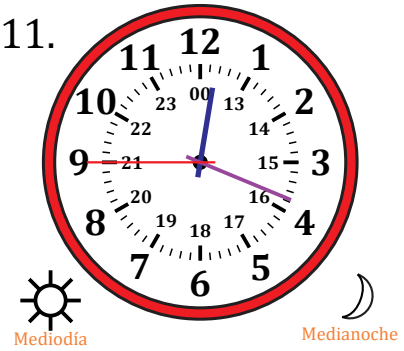

_____

12.
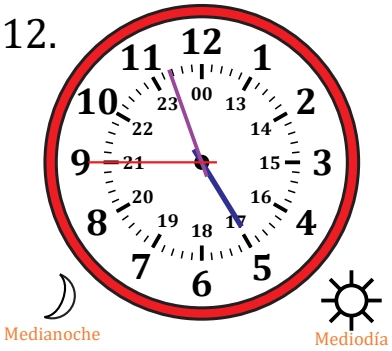

_____

Leer la Hora en Relojes Analógicos (D) Respuestas

Nombre: _____ Fecha: _____

Lea cada hora y escríbala en el espacio debajo del reloj.

1.
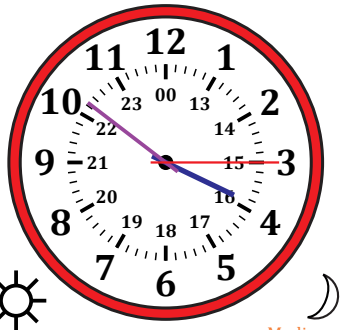

15:51:15

2.
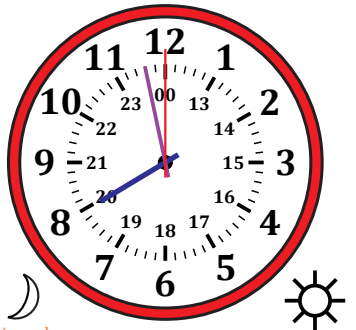

07:58:00

3.
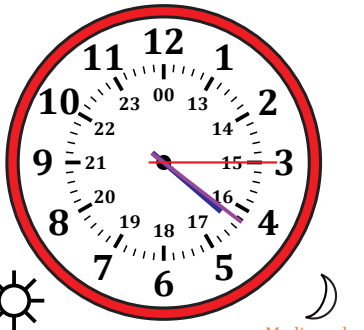

16:21:15

4.
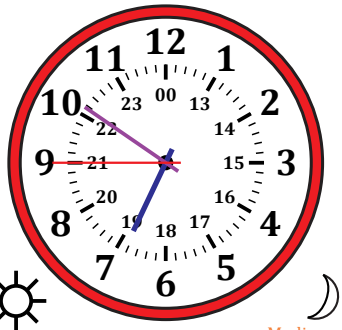

18:50:45

5.
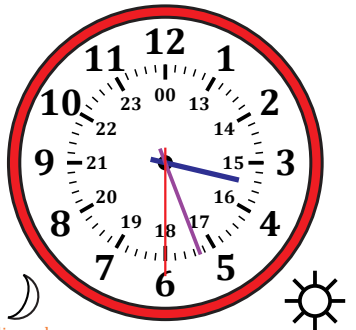

03:26:30

6.
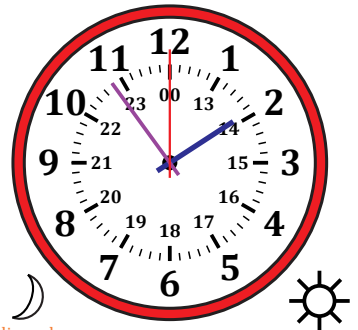

01:54:00

7.
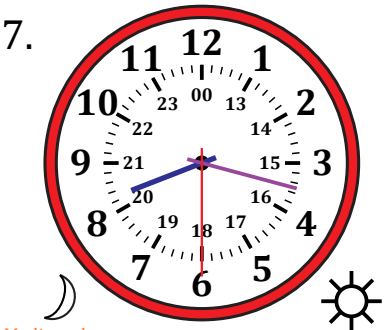

08:17:30

8.
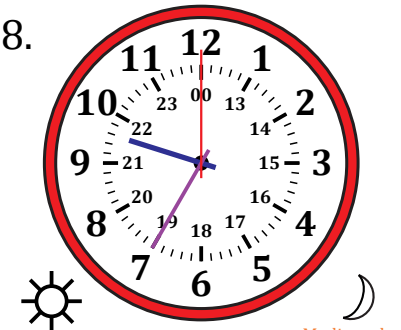

21:35:00

9.
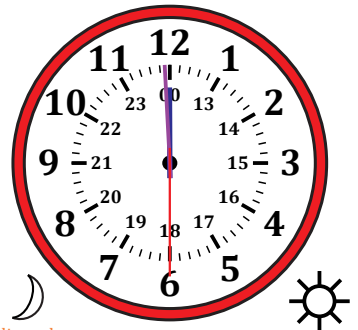

11:59:30

10.
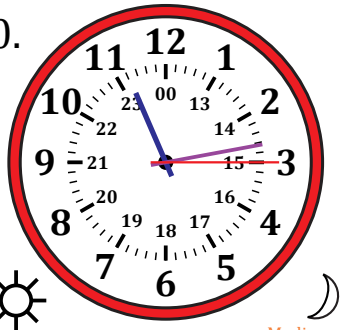

23:13:15

11.
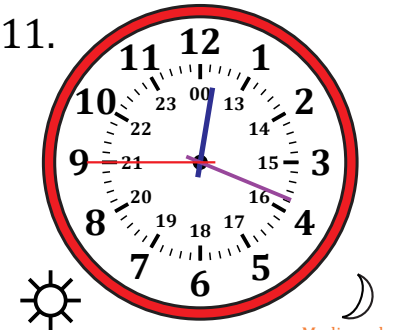

12:18:45

12.
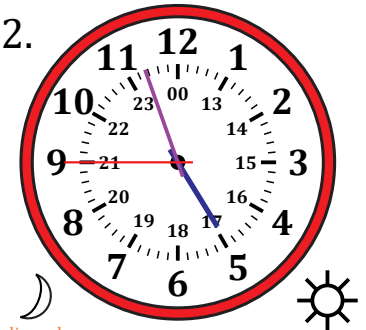

04:56:45

Leer la Hora en Relojes Analógicos (E)

Nombre: _____ Fecha: _____

Lea cada hora y escríbala en el espacio debajo del reloj.

1.
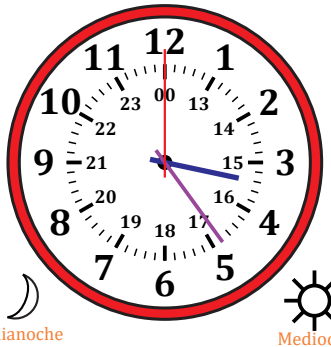

_____

2.
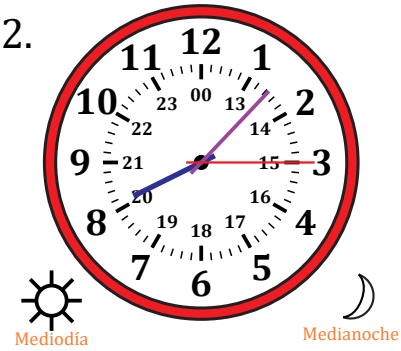

_____

3.
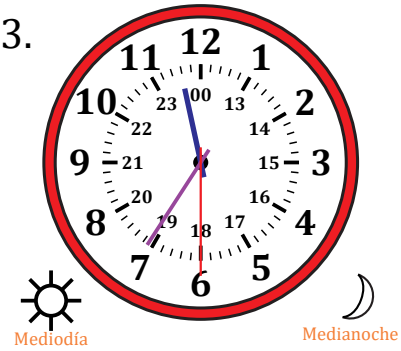

_____

4.
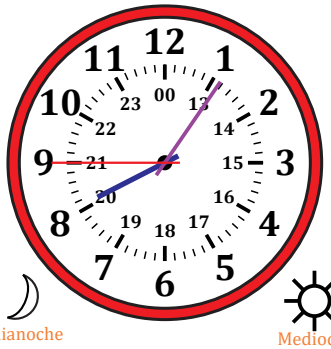

_____

5.
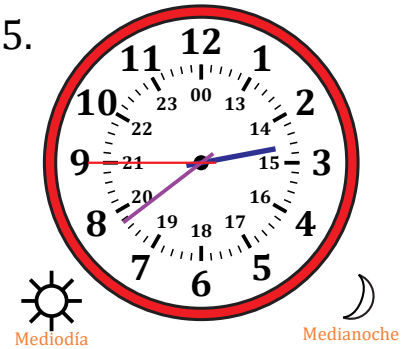

_____

6.
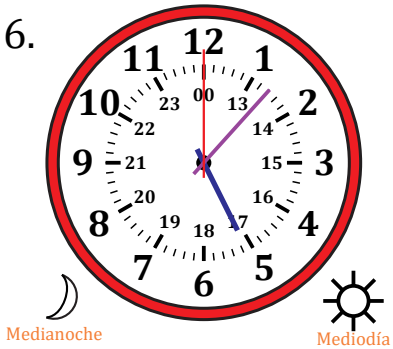

_____

7.
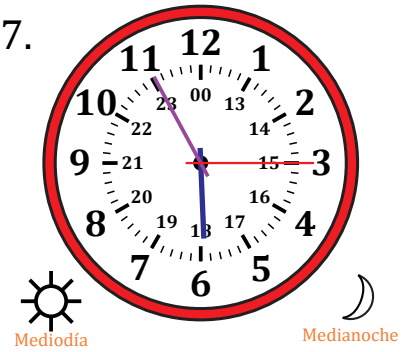

_____

8.
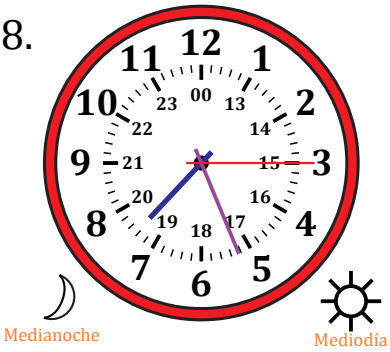

_____

9.
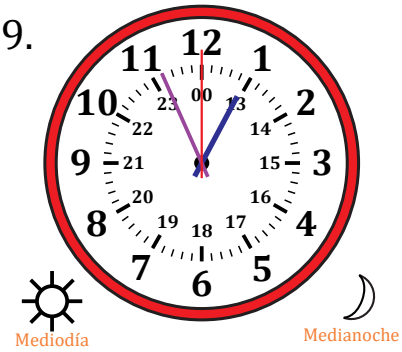

_____

10.
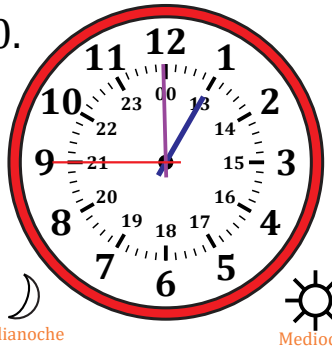

_____

11.
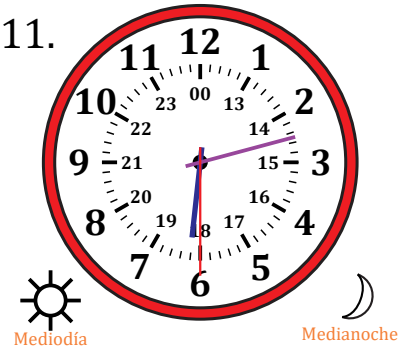

_____

12.
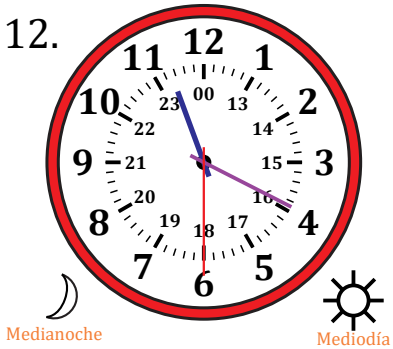

_____

Leer la Hora en Relojes Analógicos (E) Respuestas

Nombre: _____ Fecha: _____

Lea cada hora y escríbala en el espacio debajo del reloj.

1.
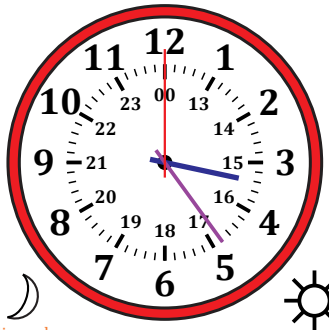

03:24:00

2.
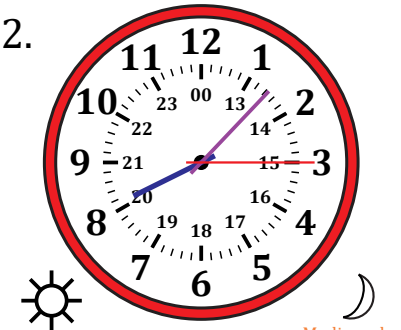

20:07:15

3.
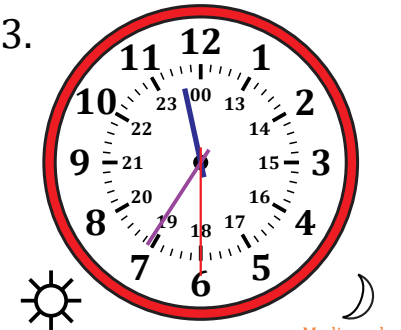

23:35:30

4.
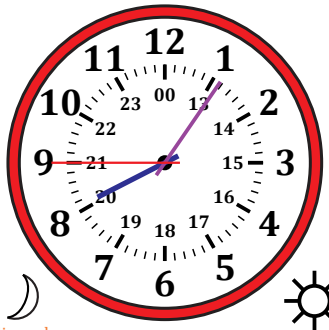

08:05:45

5.
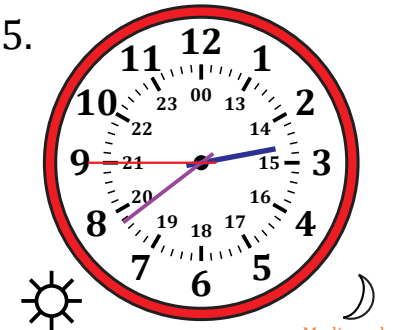

14:38:45

6.
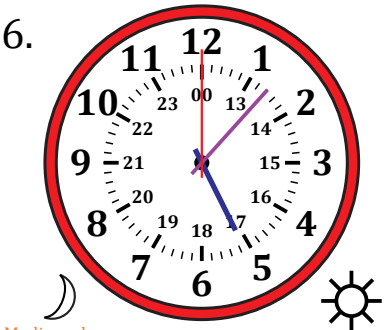

05:07:00

7.
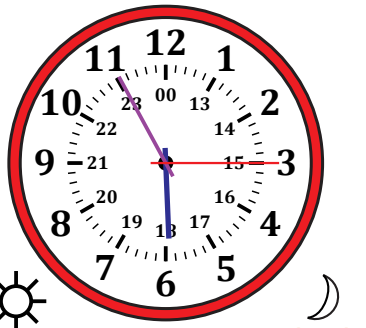

17:55:15

8.
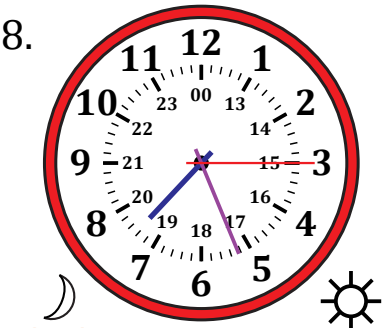

07:26:15

9.
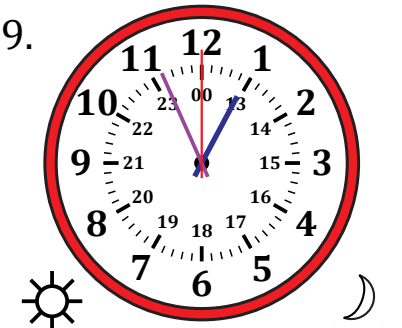

12:56:00

10.
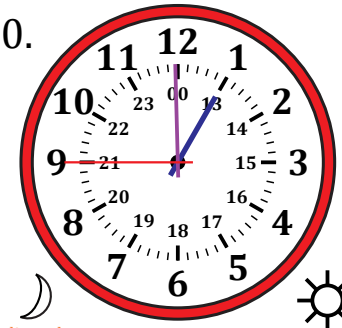

00:59:45

11.
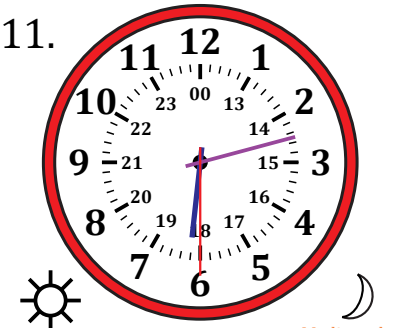

18:12:30

12.
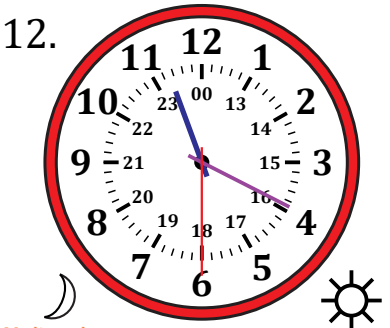

11:19:30

Leer la Hora en Relojes Analógicos (F)

Nombre: _____ Fecha: _____

Lea cada hora y escríbala en el espacio debajo del reloj.

1.
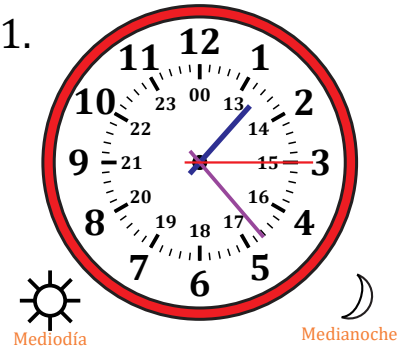

_____

2.
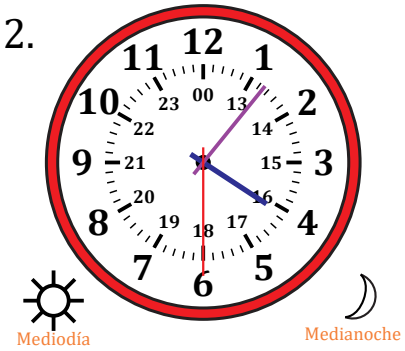

_____

3.
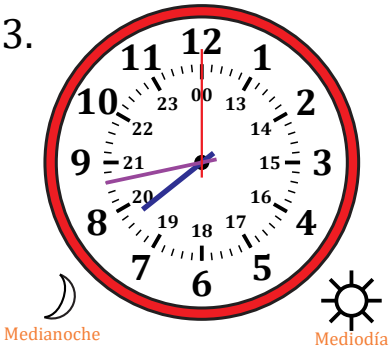

_____

4.
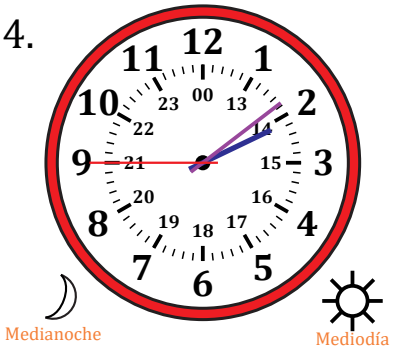

_____

5.
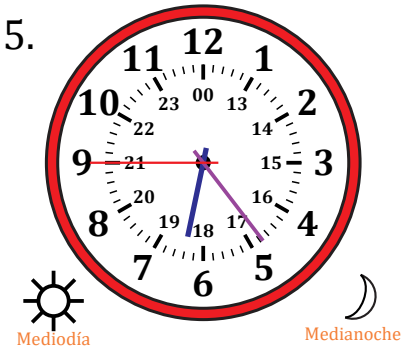

_____

6.
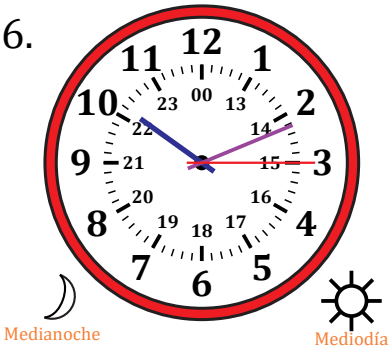

_____

7.
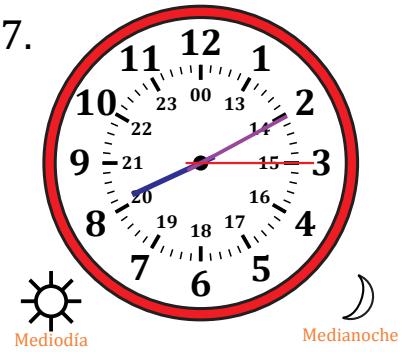

_____

8.
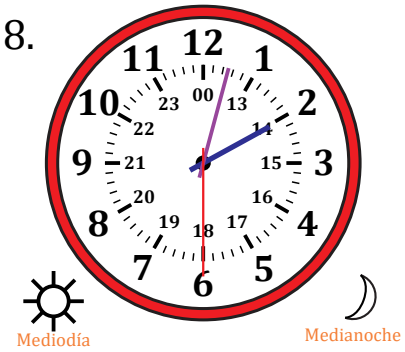

_____

9.
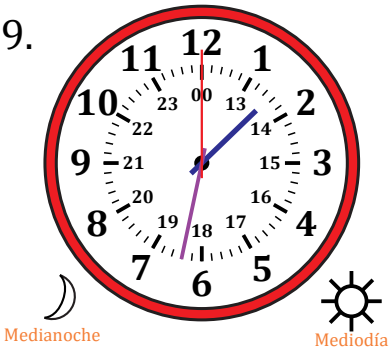

_____

10.
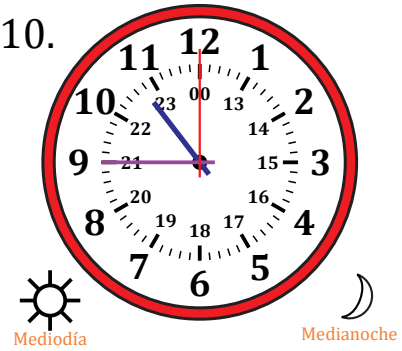

_____

11.
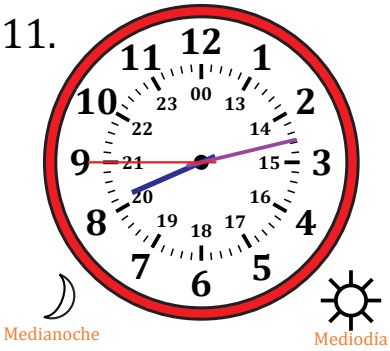

_____

12.
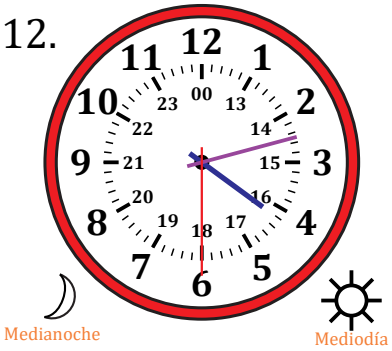

_____

Leer la Hora en Relojes Analógicos (F) Respuestas

Nombre: _____ Fecha: _____

Lea cada hora y escríbala en el espacio debajo del reloj.

1.
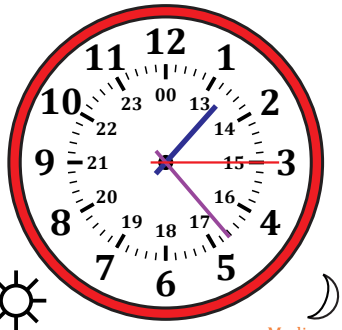

13:23:15

2.
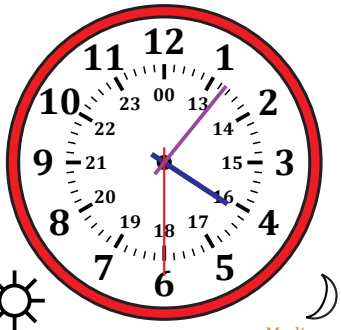

16:06:30

3.
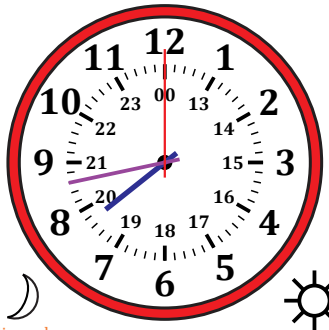

07:43:00

4.
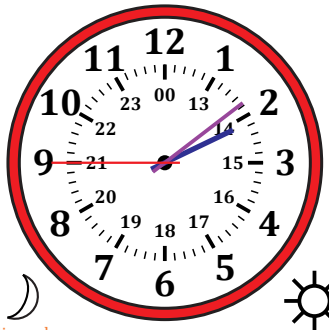

02:08:45

5.
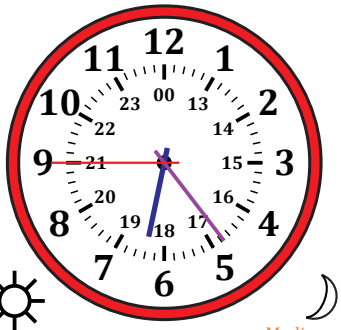

18:23:45

6.
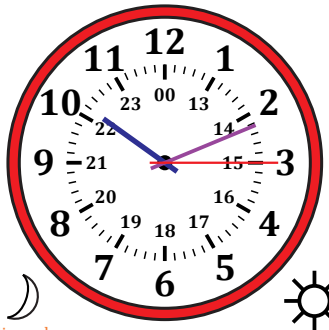

10:11:15

7.
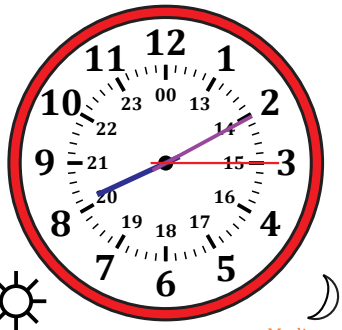

20:10:15

8.
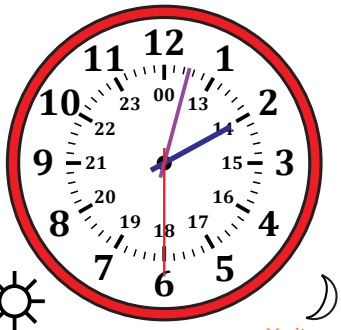

14:02:30

9.
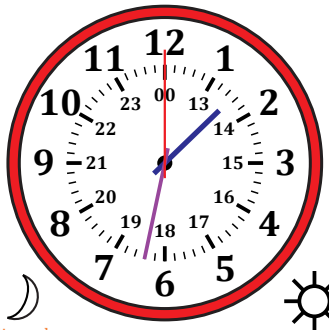

01:32:00

10.
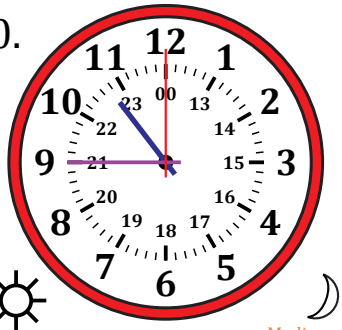

22:45:00

11.
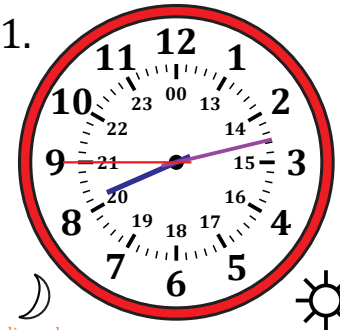

08:12:45

12.
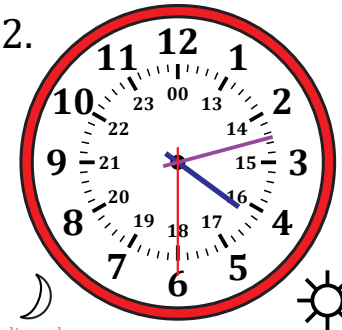

04:12:30

Leer la Hora en Relojes Analógicos (G)

Nombre: _____ Fecha: _____

Lea cada hora y escríbala en el espacio debajo del reloj.

1.
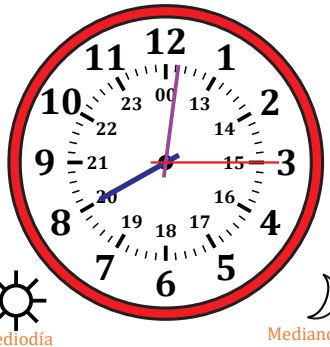

_____

2.
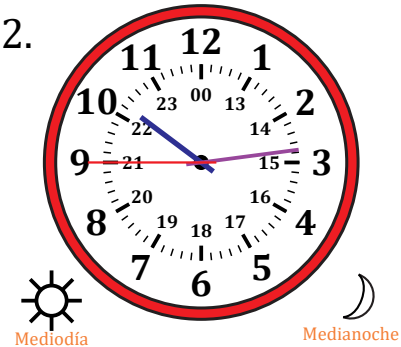

_____

3.
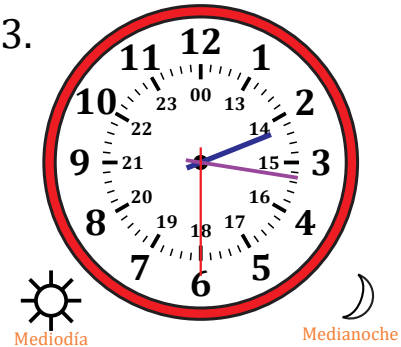

_____

4.
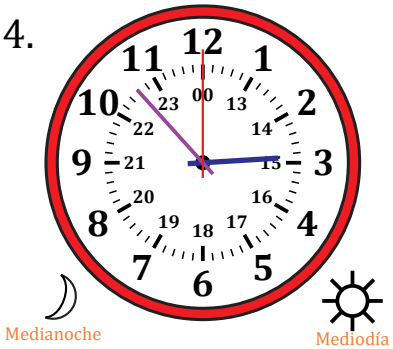

_____

5.
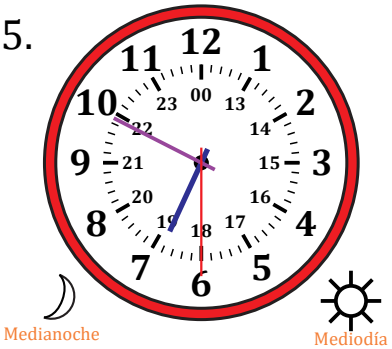

_____

6.
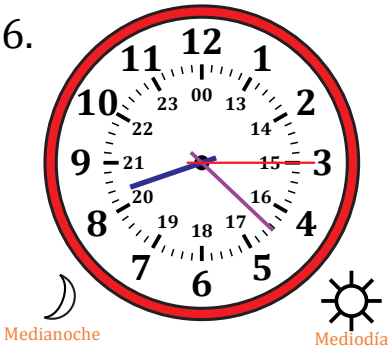

_____

7.
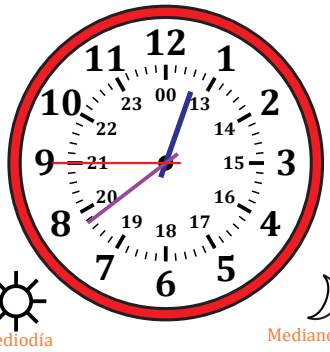

_____

8.
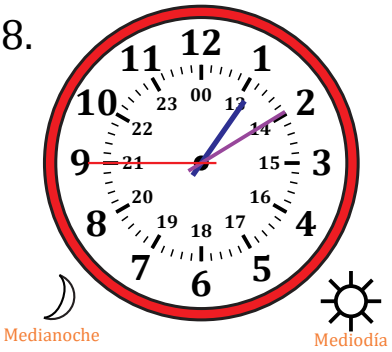

_____

9.
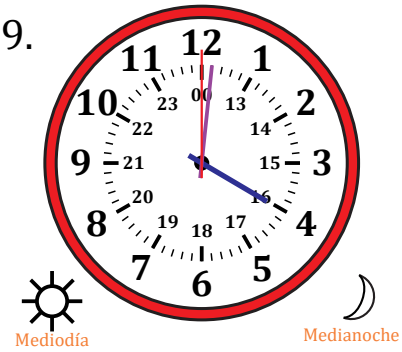

_____

10.
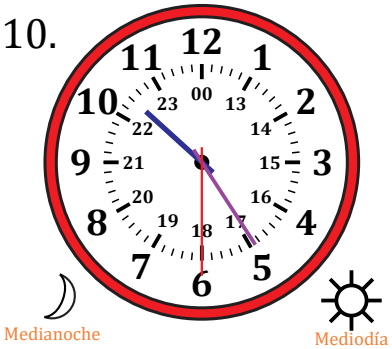

_____

11.
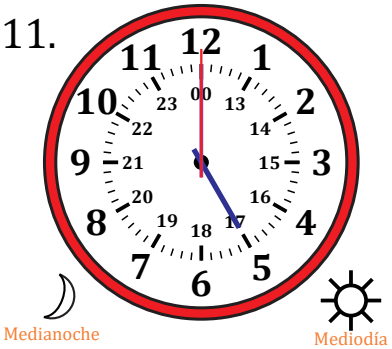

_____

12.
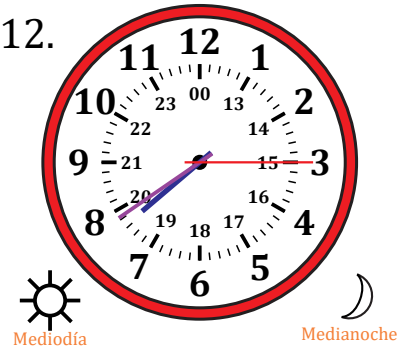

_____

Leer la Hora en Relojes Analógicos (G) Respuestas

Nombre: _____ Fecha: _____

Lea cada hora y escríbala en el espacio debajo del reloj.

1.
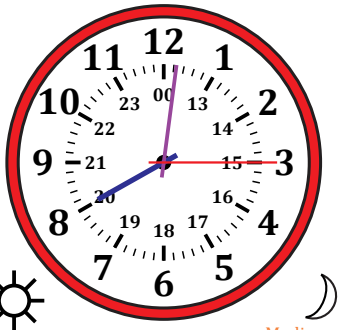

20:01:15

2.
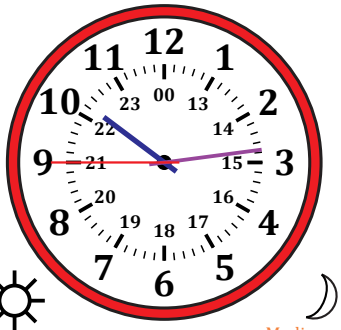

22:13:45

3.
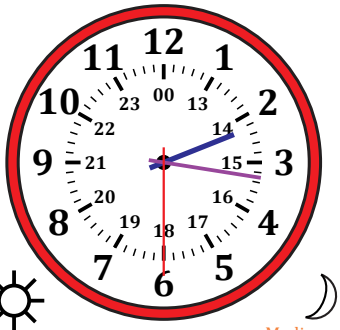

14:16:30

4.
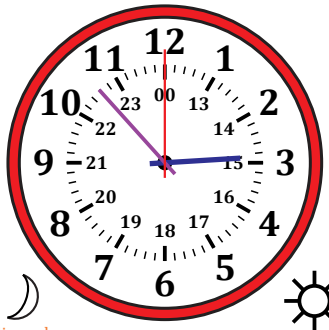

02:53:00

5.
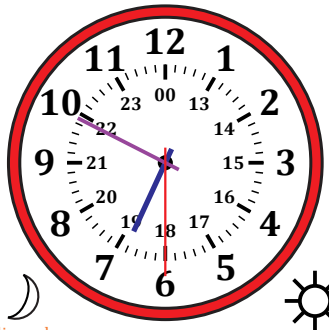

06:49:30

6.
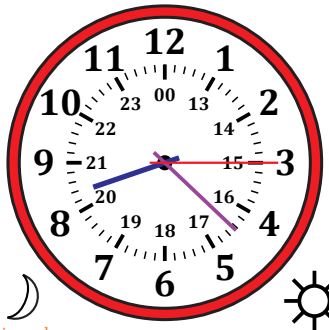

08:22:15

7.
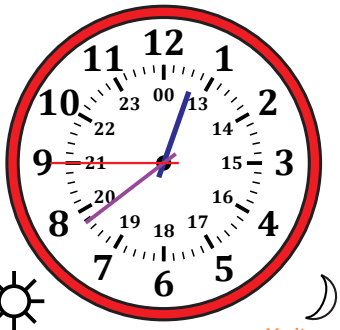

12:38:45

8.
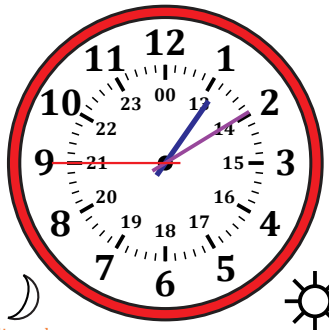

01:09:45

9.
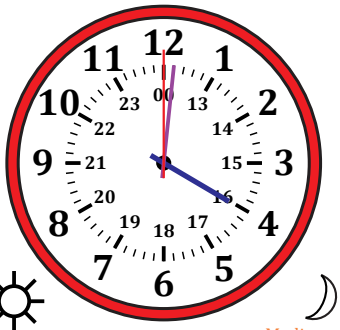

16:01:00

10.
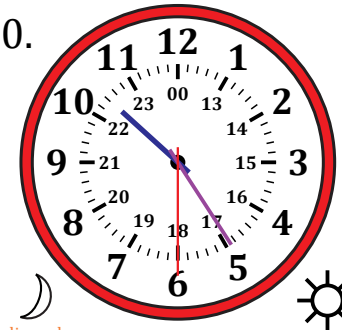

10:24:30

11.
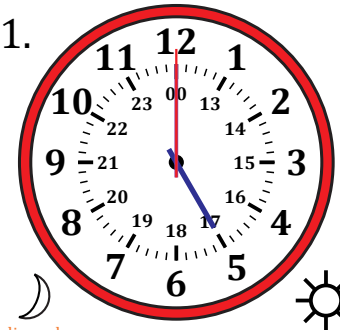

05:00:00

12.
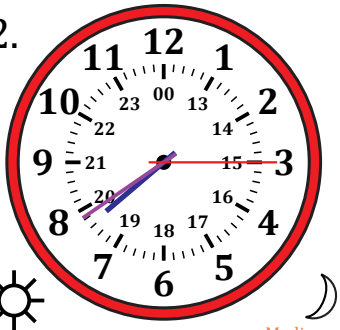

19:39:15

Leer la Hora en Relojes Analógicos (H)

Nombre: _____ Fecha: _____

Lea cada hora y escríbala en el espacio debajo del reloj.

1.
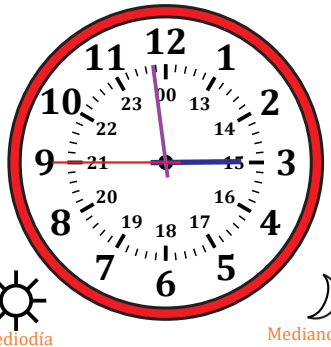

_____

2.
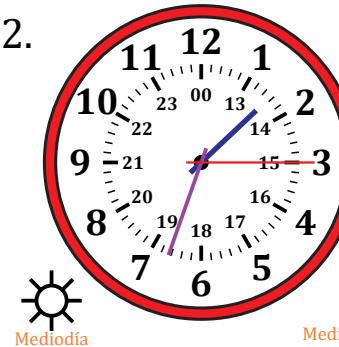

_____

3.
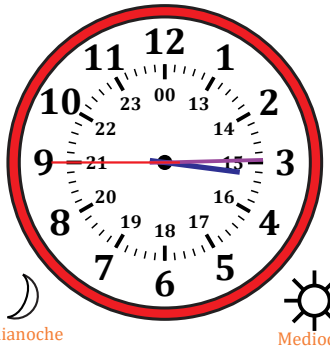

_____

4.
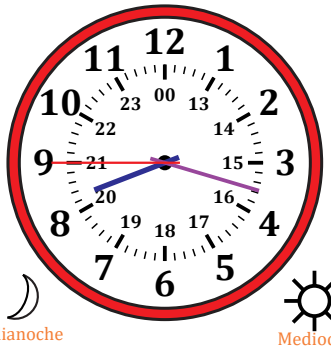

_____

5.
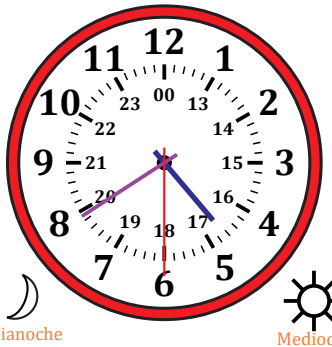

_____

6.
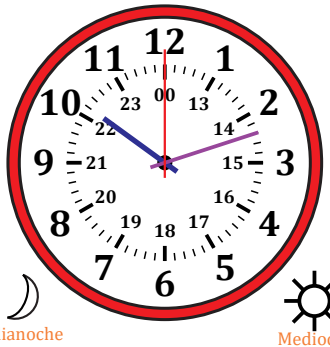

_____

7.
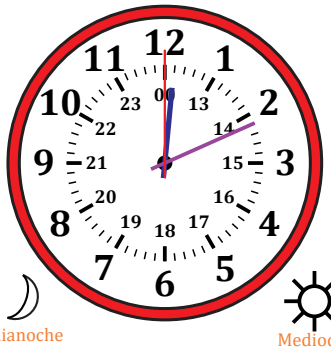

_____

8.
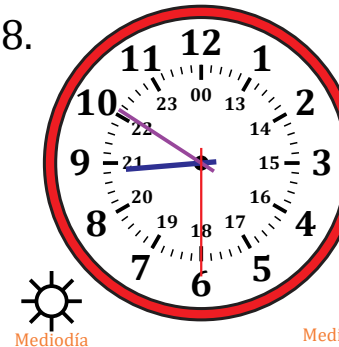

_____

9.
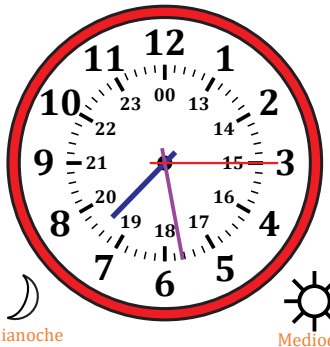

_____

10.
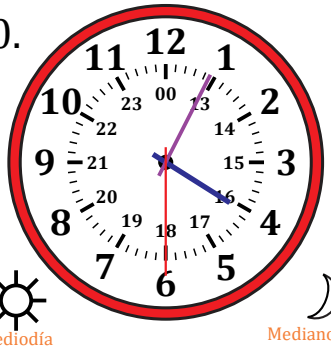

_____

11.
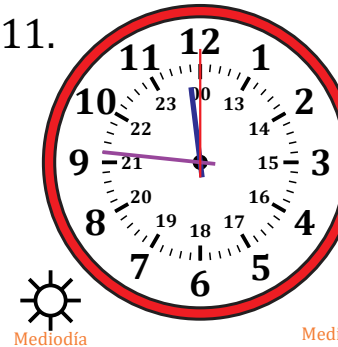

_____

12.
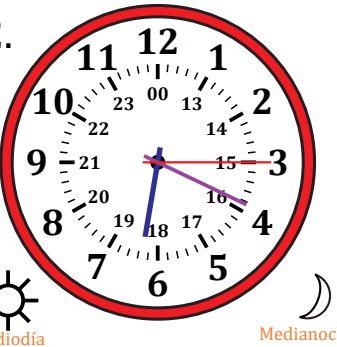

_____

Leer la Hora en Relojes Analógicos (H) Respuestas

Nombre: _____ Fecha: _____

Lea cada hora y escríbala en el espacio debajo del reloj.

1.
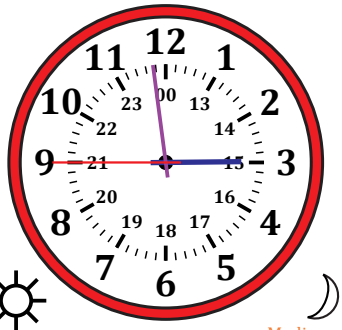

14:58:45

2.
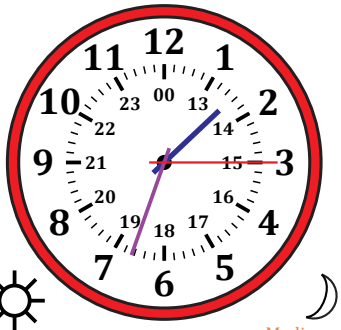

13:33:15

3.
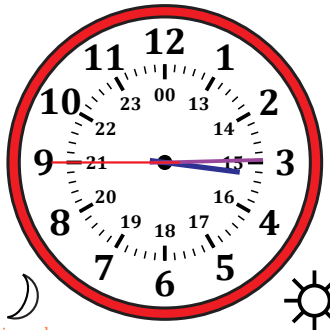

03:14:45

4.
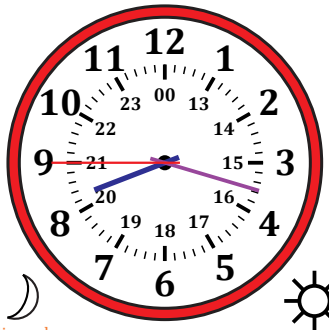

08:17:45

5.
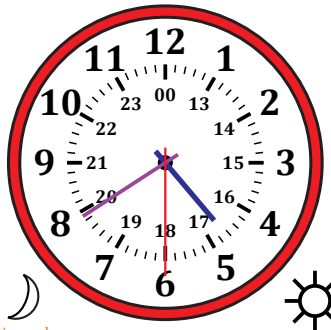

04:39:30

6.
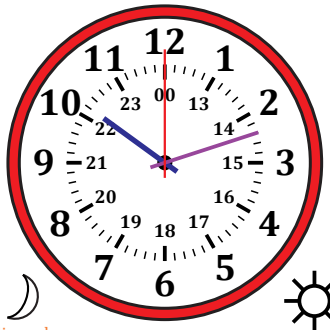

10:12:00

7.
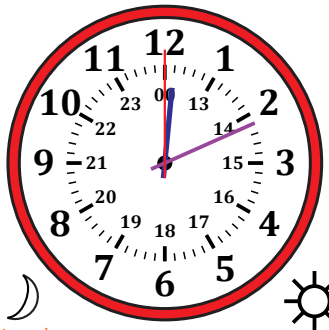

00:11:00

8.
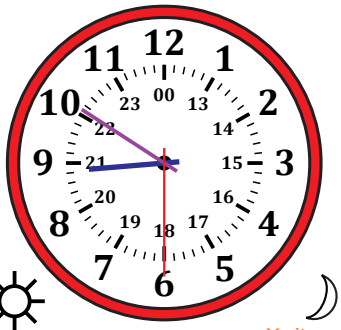

20:50:30

9.
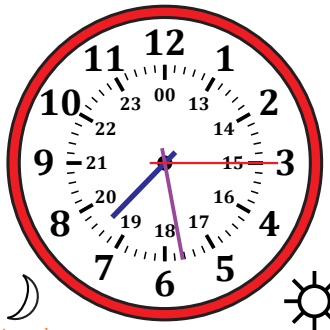

07:28:15

10.
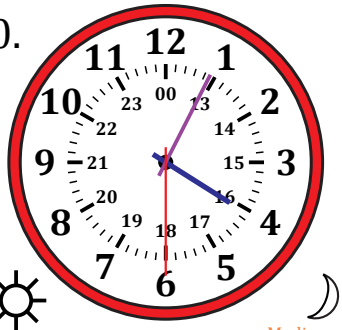

16:04:30

11.
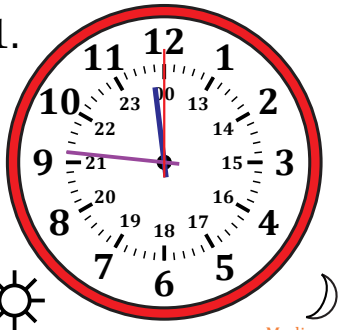

23:46:00

12.
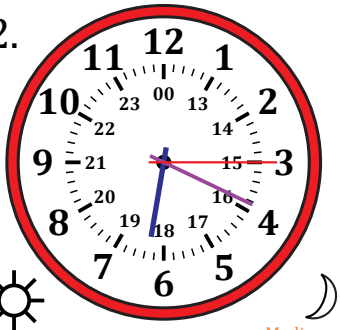

18:19:15

Leer la Hora en Relojes Analógicos (I)

Nombre: _____ Fecha: _____

Lea cada hora y escríbala en el espacio debajo del reloj.

1.
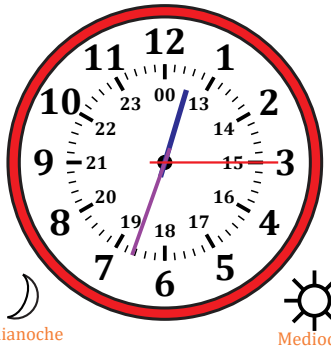

_____

2.
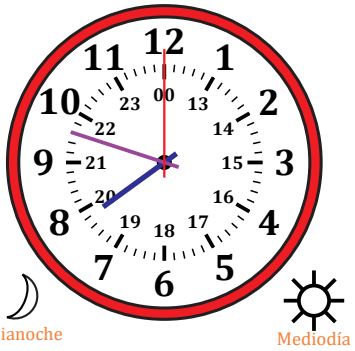

_____

3.
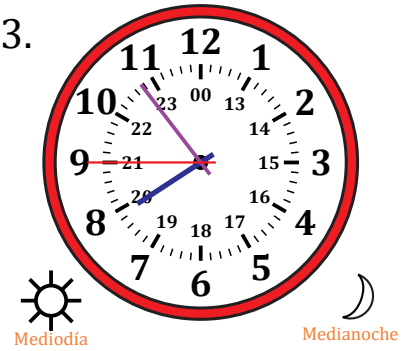

_____

4.
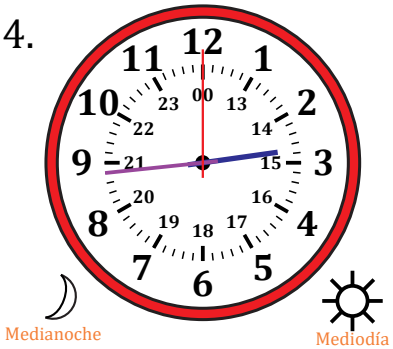

_____

5.
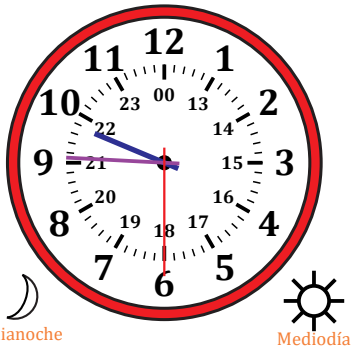

_____

6.
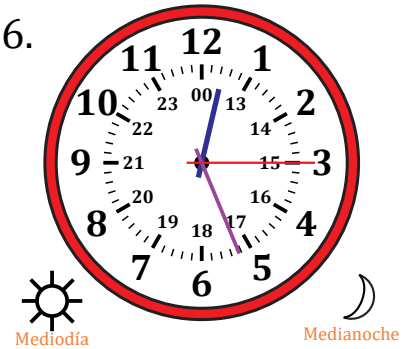

_____

7.
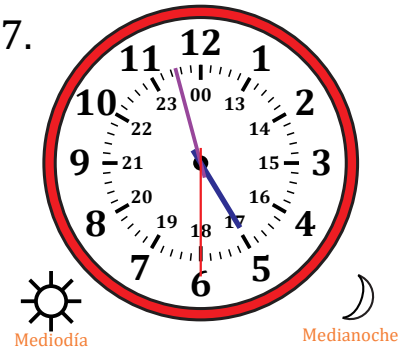

_____

8.
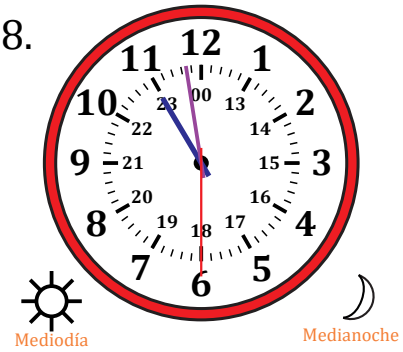

_____

9.
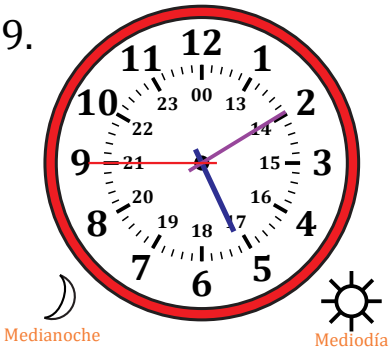

_____

10.
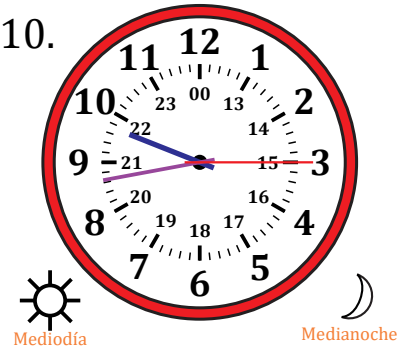

_____

11.
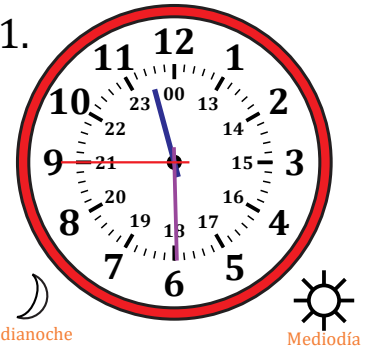

_____

12.
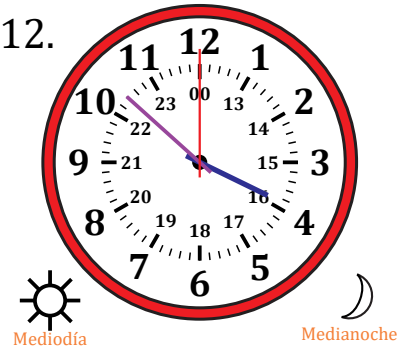

_____

Leer la Hora en Relojes Analógicos (I) Respuestas

Nombre: _____ Fecha: _____

Lea cada hora y escríbala en el espacio debajo del reloj.

1.
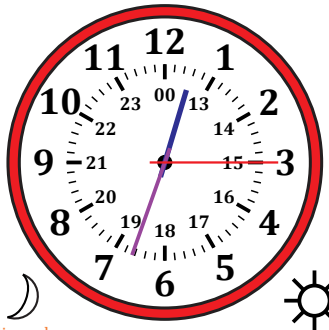

00:33:15

2.
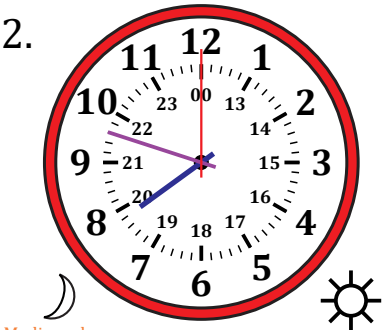

07:48:00

3.
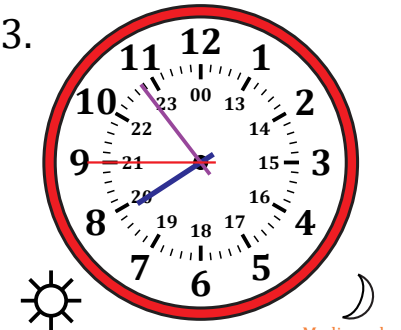

19:53:45

4.
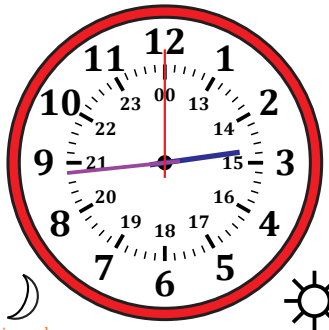

02:44:00

5.
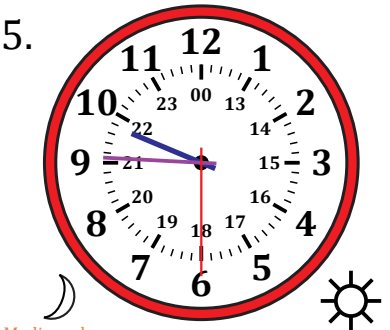

09:45:30

6.
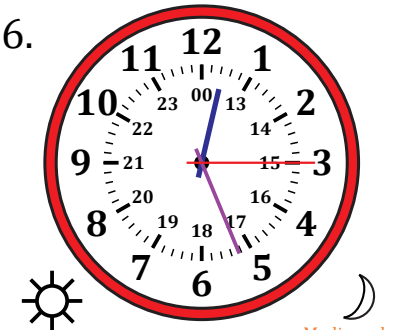

12:26:15

7.
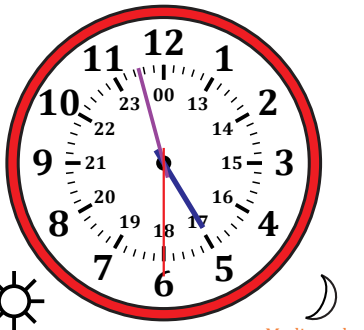

16:57:30

8.
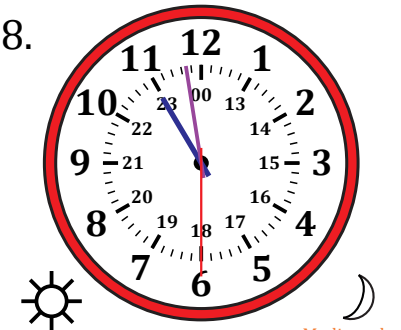

22:58:30

9.
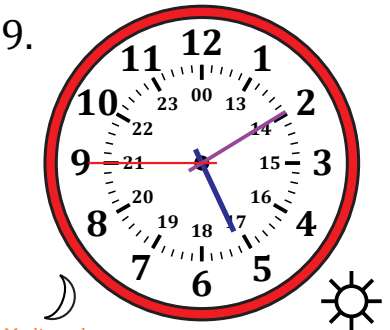

05:09:45

10.
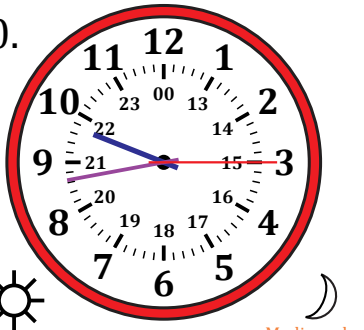

21:43:15

11.
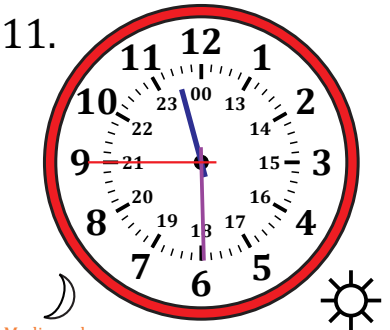

11:29:45

12.
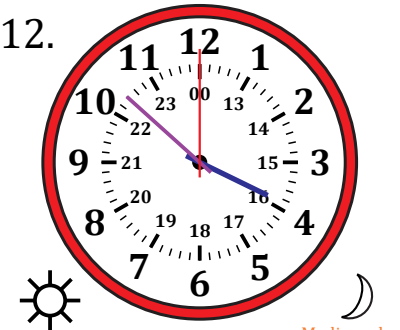

15:52:00

Leer la Hora en Relojes Analógicos (J)

Nombre: _____ Fecha: _____

Lea cada hora y escríbala en el espacio debajo del reloj.

1.
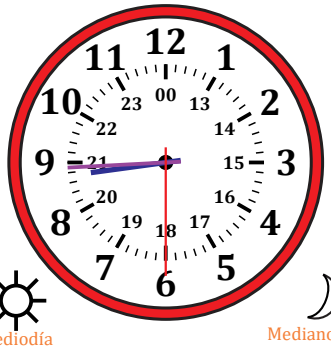

_____

2.
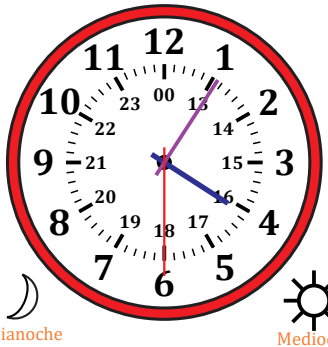

_____

3.
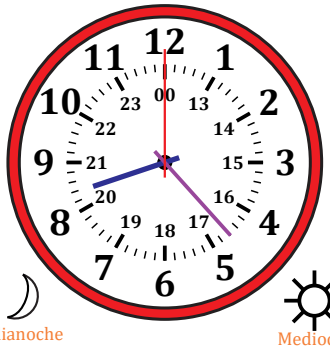

_____

4.
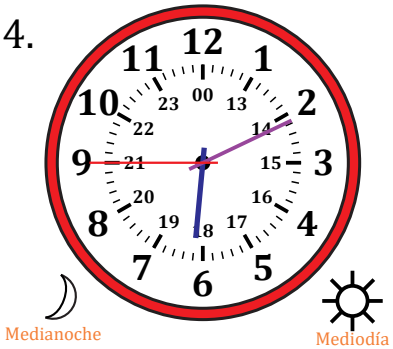

_____

5.
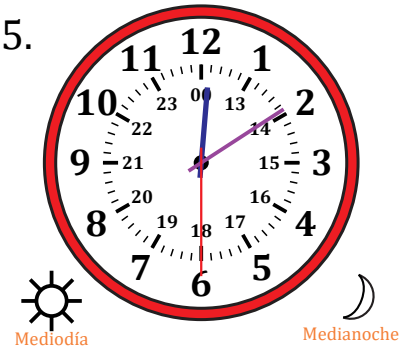

_____

6.
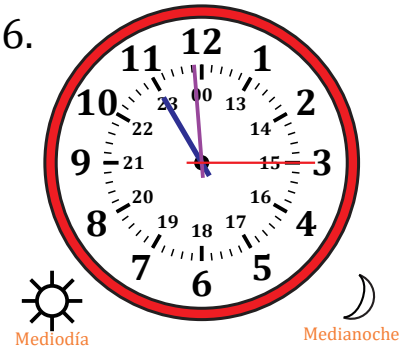

_____

7.
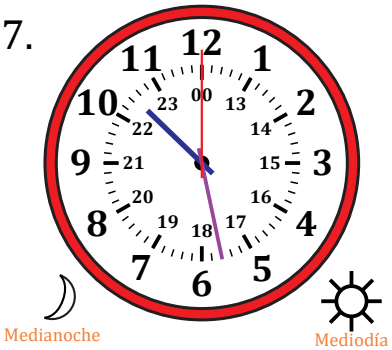

_____

8.
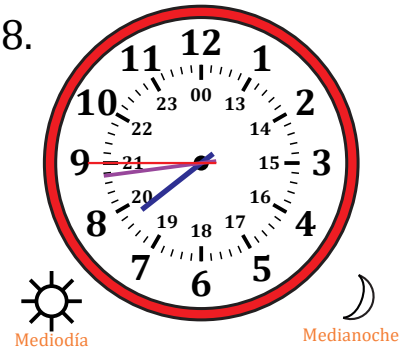

_____

9.
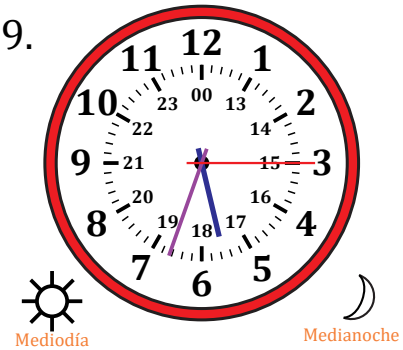

_____

10.
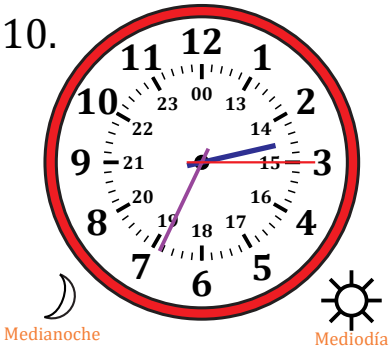

_____

11.
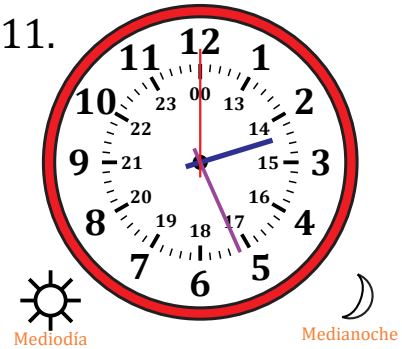

_____

12.
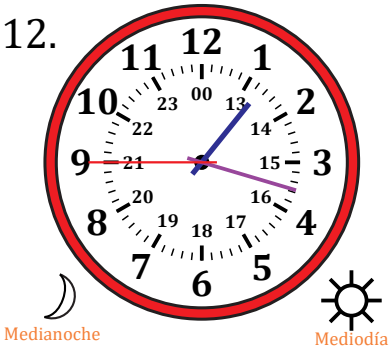

_____

Leer la Hora en Relojes Analógicos (J) Respuestas

Nombre: _____ Fecha: _____

Lea cada hora y escríbala en el espacio debajo del reloj.

1.
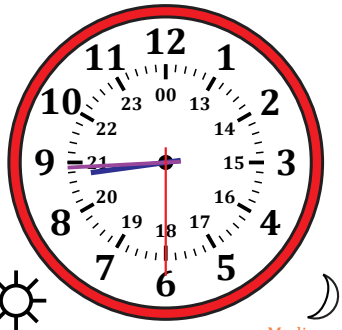

20:44:30

2.
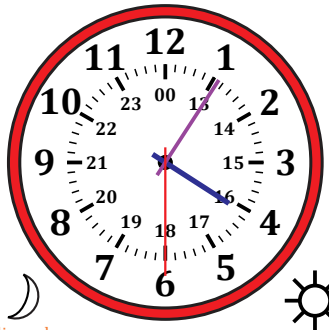

04:05:30

3.
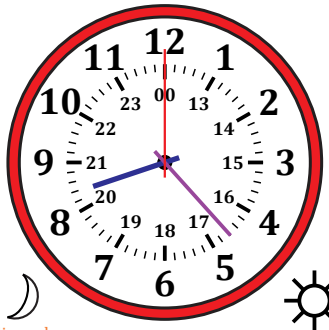

08:23:00

4.
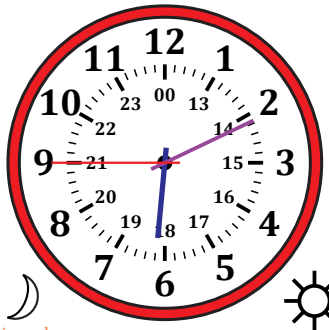

06:10:45

5.
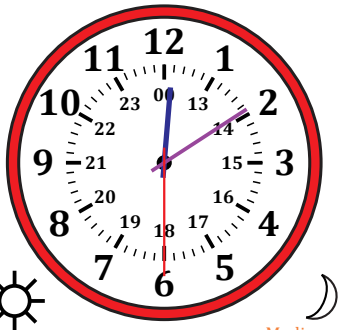

12:09:30

6.
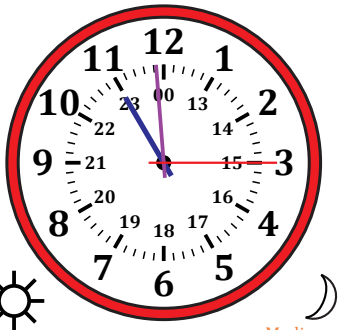

22:59:15

7.
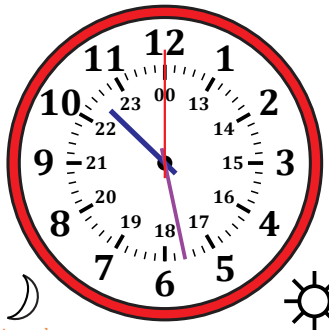

10:28:00

8.
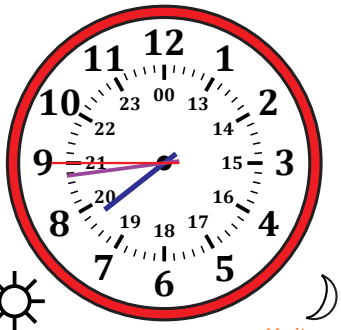

19:43:45

9.
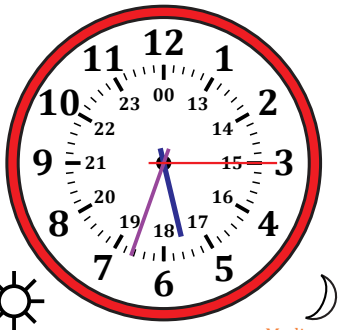

17:33:15

10.
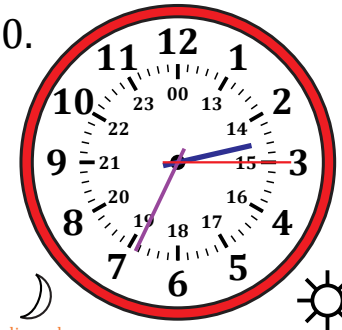

02:34:15

11.
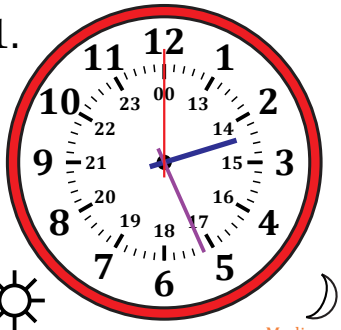

14:26:00

12.
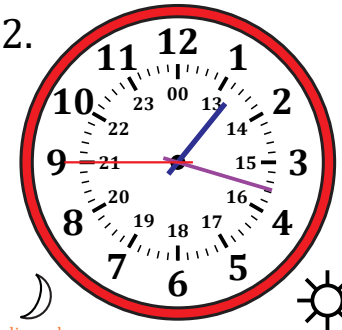

01:17:45