



Leer la Hora en Relojes Analógicos (D)


Nombre: _____

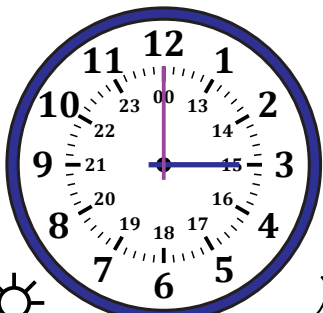
Fecha: _____


Lea cada hora y escríbala en el espacio debajo del reloj.


1. 
Mediodía Medianoche


2. 
Medianoche Mediodía

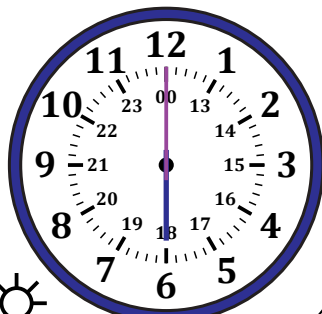
3. 
Mediodía Medianoche


4. 
Mediodía Medianoche


5. 
Mediodía Medianoche

6. 
Mediodía Medianoche

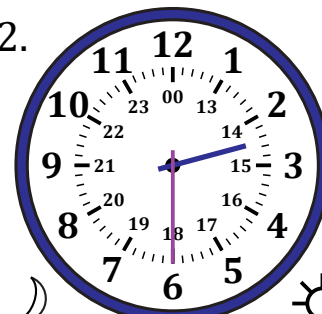
7. 
Medianoche Mediodía

8. 
Mediodía Medianoche

9. 
Medianoche Mediodía

10. 
Medianoche Mediodía

11. 
Medianoche Mediodía

12. 
Medianoche Mediodía

Leer la Hora en Relojes Analógicos (D) Respuestas

Nombre: _____

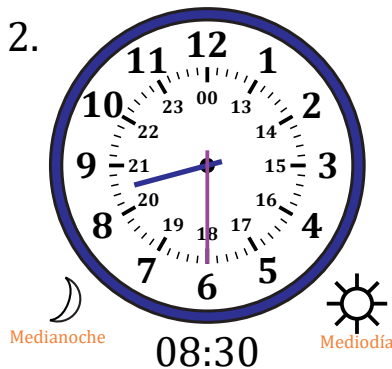
Fecha: _____

Lea cada hora y escríbala en el espacio debajo del reloj.

1.



2.



3.



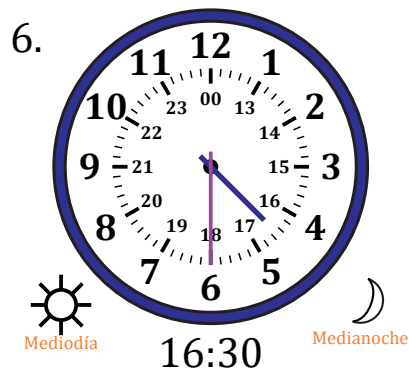
4.



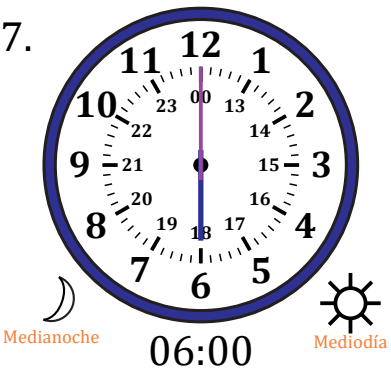
5.



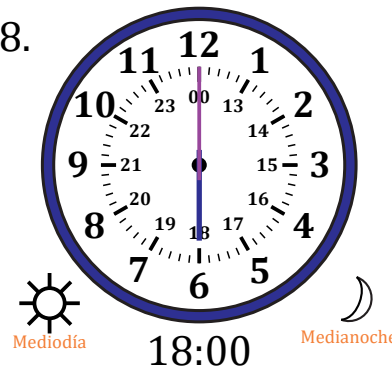
6.



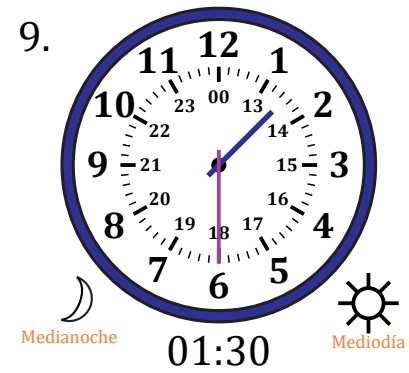
7.



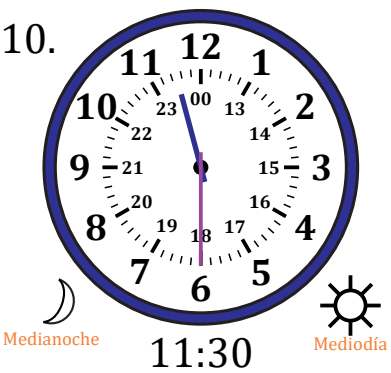
8.



9.



10.



11.



12.

